MATH JOURNAL
LESSON 2

ARROW ADDITION

WATCH ME FIRST!

1:

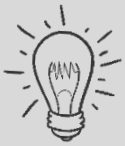

Decompose an addend

252 + 268 = ?

100	100	50	10	8

2: Step up the problem

252	+100 →		+100 →		+50 →		+10 →		+8 →		SUM

3: Add each decomposed part to find the sum

252	+100 →	352	+100 →		+50 →		+10 →		+8 →		SUM

LET'S WORK TOGETHER!

1)

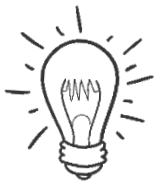

Find the sum using arrow addition.

377 + 225 = _____

377 →		→		→		→		→	

YOUR TURN!

1)

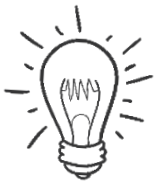

Find the sum using arrow addition.

244 + 241 = _____

244 →		→		→		→		→	

ARROW ADDITION

YOUR TURN!

2)

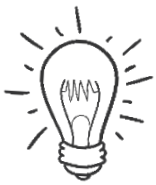

Find the sum using arrow addition.

435 + 226 = _____

Step up the problem and solve.

3)

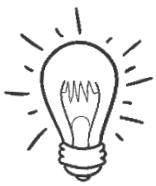

Find the sum using arrow addition.

299 + 148 = _____

Step up the problem and solve.

4)

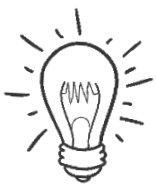

Find the sum using arrow addition.

414 + 406 = _____

Step up the problem and solve.

ARROW ADDITION

YOUR TURN! (continued)

5) Max believes the sum is 515. Do you agree or disagree? Use arrow addition to solve.

356 + 249 = _____

Step up the problem and solve.

6) Alicia says the sum is 810. Do you agree or disagree? Use arrow addition to solve.

672 + 138 = _____

Step up the problem and solve.