MATH JOURNAL LESSON 4 ADDITION WORD PROBLEMS

WATCH ME FIRST!

Parklane primary school is made up of two grade levels. There are 396 kindergarten students and 427 first grade students. How many students are in Parklane primary?

	Addend #1 = 396		Addend #2 = 427		
Hundred(s) =	300	+	400	=	700
					+
Ten(s) =	90	+	20	=	110
					+
One(s) =	6	+	7	=	13
				Sum =	

There are _____ students at Parklane primary school.

LET'S WORK TOGETHER!

1)

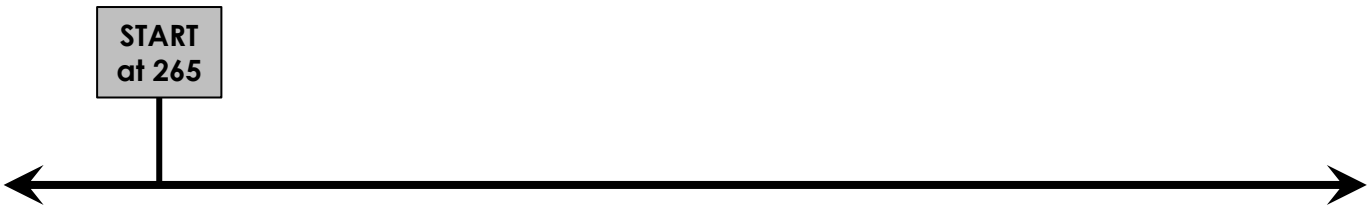

On Saturday, Kim collected 185 shells at the beach. The next day, she collected 265. How many shells does she have now?

Total Sum = _____

2)

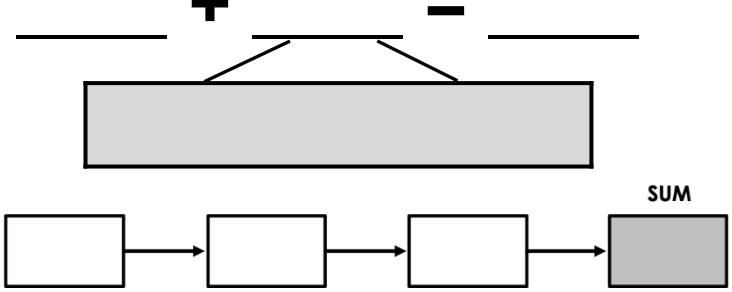

How many baseballs did David hit during practice on Monday and Thursday?

Number of Baseballs David Hit at Practice			
Monday	**Tuesday**	**Wednesday**	**Thursday**
219	197	183	94

_____ + _____ = _____

Answer in a complete sentence

_____

_____

_____

_____

MATH JOURNAL LESSON 4 ADDITION WORD PROBLEMS

YOUR TURN!

1) A movie theater sold 148 tickets on Saturday and 78 tickets on Sunday. How many tickets were sold during both days?

Addend #1 = _____ Addend #2 = _____

Hundred(s) =		+		=	
				+	
Ten(s) =		+		=	
				+	
One(s) =		+		=	
				Sum =	

Answer in a complete sentence

_____

_____

_____

_____

_____

2) How many cakes and pies did Sweet Tooth Bakery bake?

Desserts Made This Week			
Cakes	**Brownies**	**Pies**	**Cookies**
245	309	68	442

Addend #1 = _____ Addend #2 = _____

Hundred(s) =		+		=	
				+	
Ten(s) =		+		=	
				+	
One(s) =		+		=	
				Sum =	

Answer in a complete sentence

_____

_____

_____

_____

_____

3) Bryce's favorite book has 362 pages. His sister, Chloe's favorite book is 178 pages longer. How many pages are there in Chloe's favorite book? Use the open number line to solve.

Answer in a complete sentence

_____

_____

ADDITION WORD PROBLEMS

YOUR TURN! (continued)

4) How many roses and tulips are growing in Tina's garden? Use the open number line to solve.

Flowers in Tina's Garden				
Tulips	Sunflowers	Daises	Roses	Lilies
278	139	348	152	260

Answer in a complete sentence

_____

_____

5)

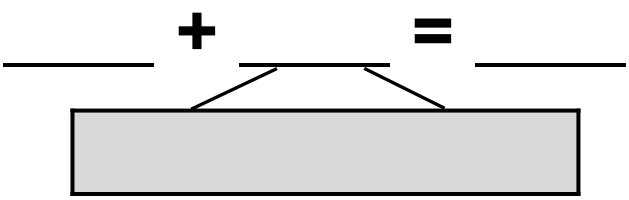

Lisa is making a necklace. She bought 299 blue beads and 218 red beads from the local craft store. How many beads does Lisa have? Use arrow addition to solve.

Answer in a complete sentence

_____

_____

_____

_____

6)

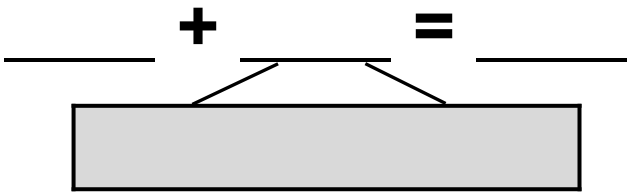

How many passengers flew on flights 720 and 711? Use arrow addition to solve.

Number of Passengers on Flights				
Flight 747	Flight 720	Flight 711	Flight 777	Flight 739
451	320	289	595	167

Answer in a complete sentence

_____

_____

_____

_____