MATH JOURNAL LESSON 7

NUMBER LINE WORD PROBLEMS

WATCH ME FIRST!

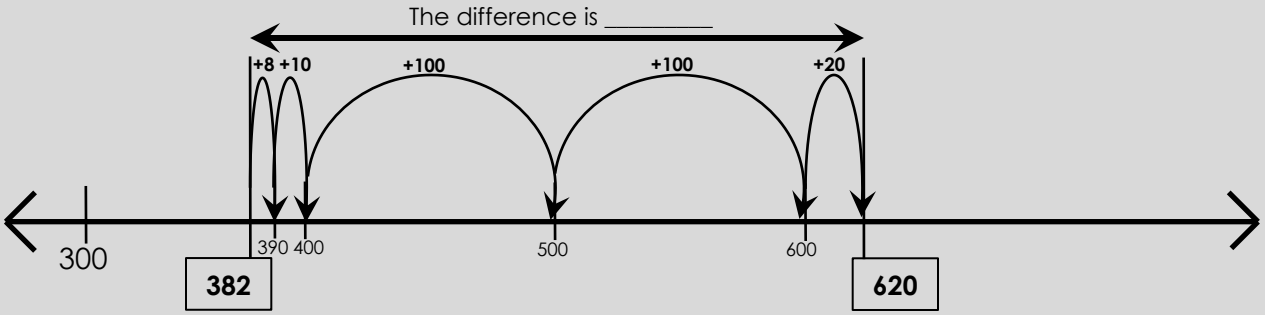

Maggie took a two-day trip to New York, which was 620 total miles. The first day she drove 382 miles. How many miles did she drive the second day?

Equation	Combine Your Jumps to Find the Difference

Answer in a Complete Sentence

Maggie drove _____ miles on the second day.

LET'S WORK TOGETHER!

1)

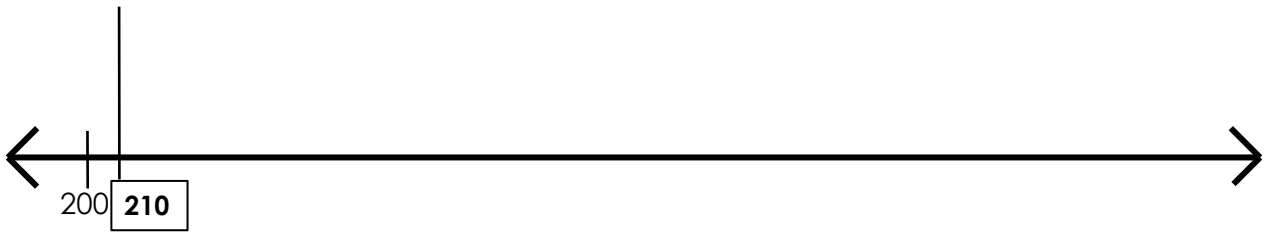

Ben weighs 210 pounds. His brother Robert weighs 157 pounds. What is their total weight?

Equation	Answer

NUMBER LINE WORD PROBLEMS

YOUR TURN!

1) Lisa's online jewelry shop received 134 reviews in April. In May, 258 reviews were left. How many reviews did the website have in April and May?

Equation	Answer

2) Jackie has 300 marbles. 85 of the marbles are in a jar on her desk. The rest of the marbles are in a shoebox under her bed. How many marble are inside the shoebox?

Equation	Answer

3) Sweety Pie Bakery made 500 pies to sell for Thanksgiving. On Monday, they baked 177 pies. They baked the rest of the pies on Tuesday. How many pies did they bake Tuesday?

Equation	Answer

NUMBER LINE WORD PROBLEMS

YOUR TURN! (continued)

4) A farmer picked 250 Gala apples on Saturday. She picked 155 Granny Smith apples on Sunday. How many applies did she pick on Saturday and Sunday?

Equation	Answer

5) While walking on a nature trail, Maria counted 360 stones. She counted 105 more stones than her sister, Isabella. How many stones did Isabella count?

Equation	Answer

6) Chase has 455 football cards. Hector has 139 fewer cards than Chase. How many football cards does Hector have?

Equation	Answer