Popcorn Models

Relating Decimals to Fractions with Models

Name:

Consider each decimal and shade the model to represent that decimal, then name the fraction or mixed number equivalent to that decimal.

2.05

Mixed Number:

Fraction:

0.04

Mixed Number:

1.2

Mixed Number:

4.3

Fraction:

0.4

Fraction:

0.06

Fraction:

0.6

Mixed Number:

1.07

1.7

Mixed Number:

Mixed Number:

4.7

© Melissa Johnson www.MarvelMath.com