Caterpillar Comparing

Put the caterpillars in order from longest to shortest. Write the letters in that order on your recording sheet.

Answer the questions.

Measure each caterpillar with cubes.

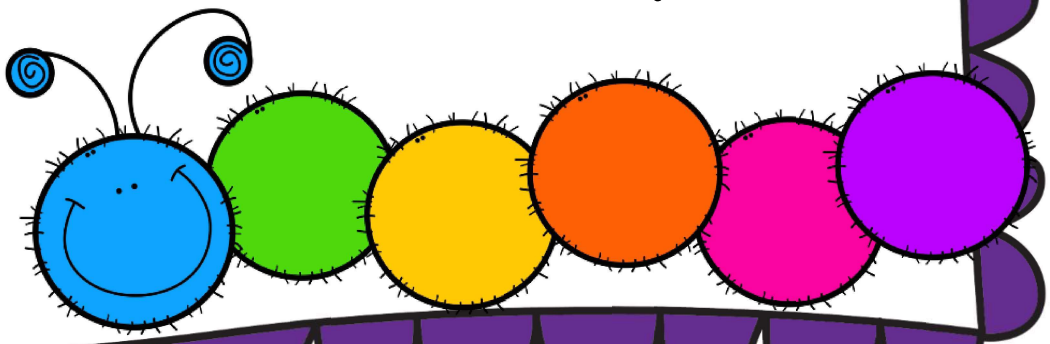

© Miss Giraffe

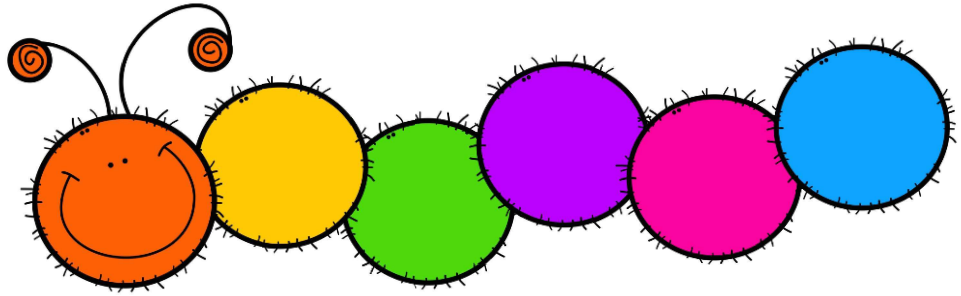

A

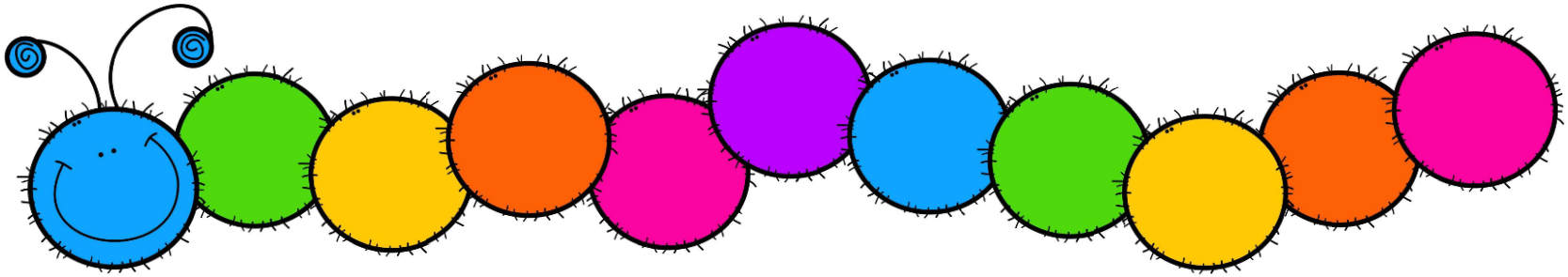

B

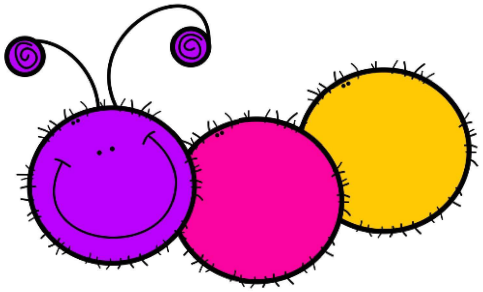

C

© Miss Giraffe

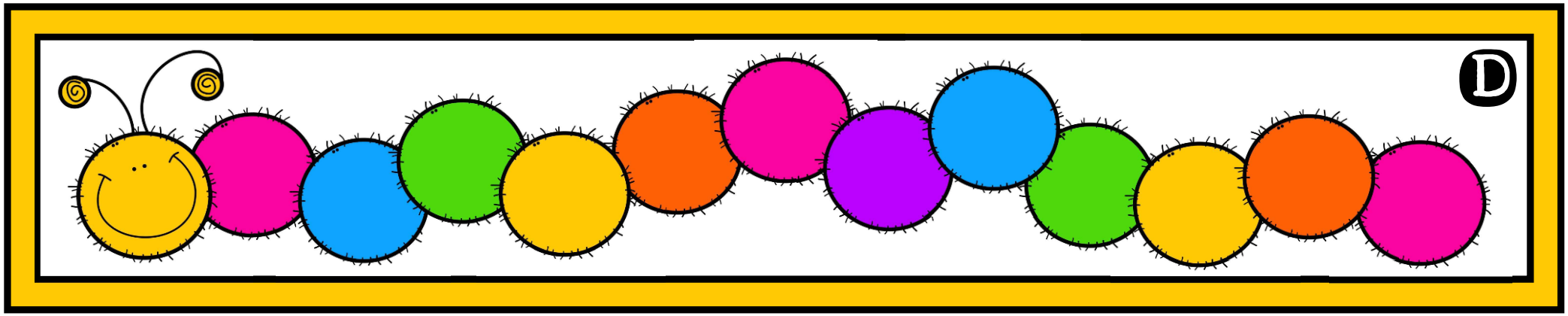

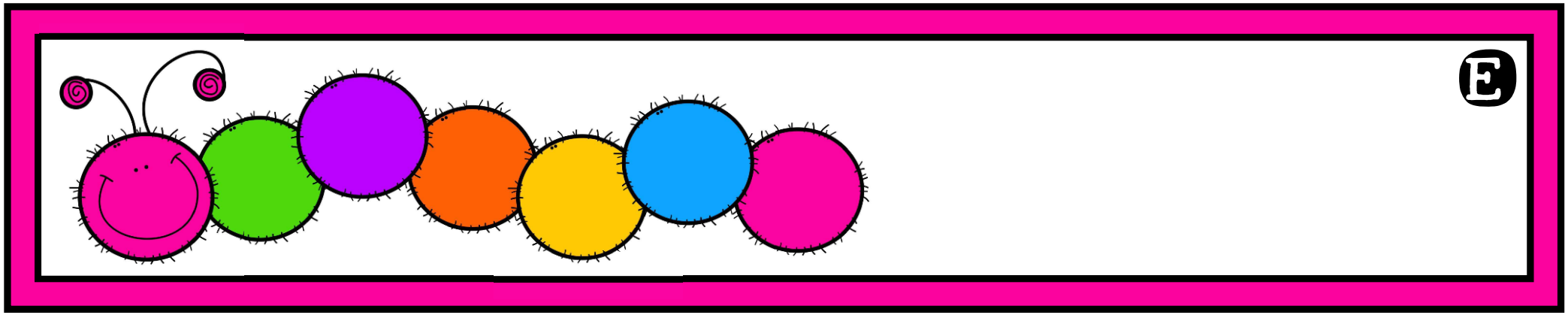

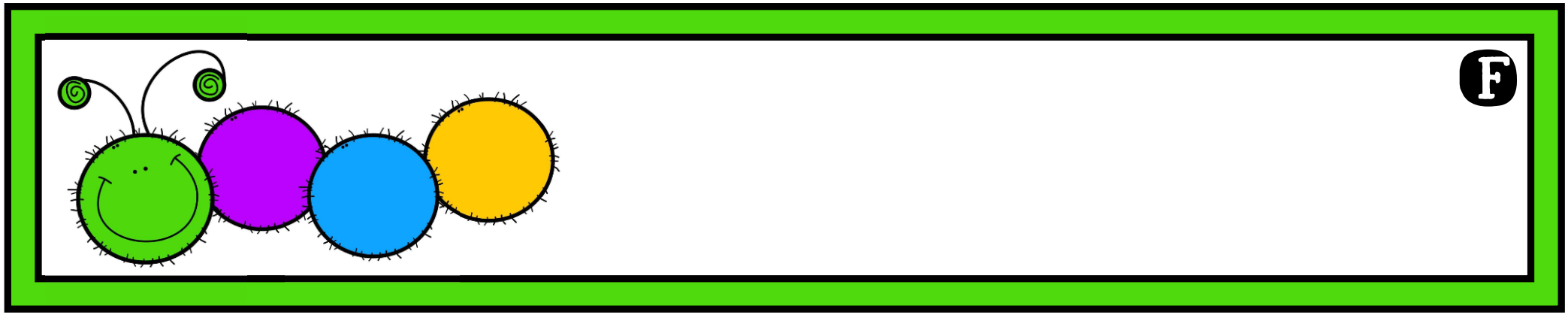

© Miss Giraffe

Name _____

© Miss Giraffe

Caterpillar Comparing

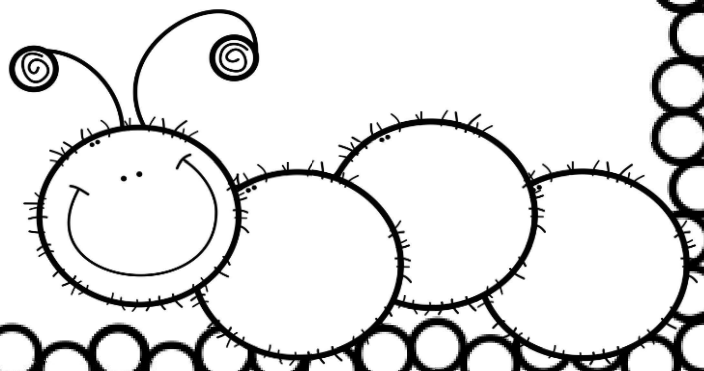

Put the caterpillars in order from longest to shortest.

____ ____ ____ ____ ____ ____

Which caterpillar was the longest? ____

Which caterpillar was the shortest? ____

CHALLENGE:

Measure each caterpillar using cubes.

A ____ B ____ C ____

D ____ E ____ F ____