Name _____

A

WHICH IS LONGER?

Color the **longer** animal or object.

1

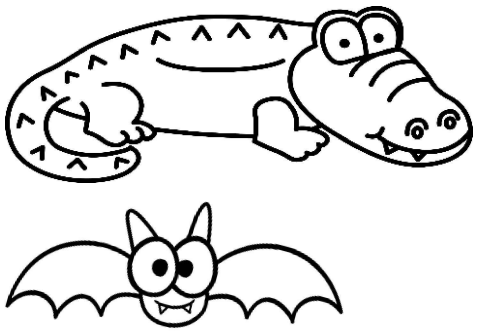

2

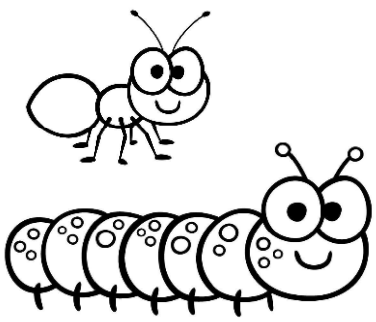

3

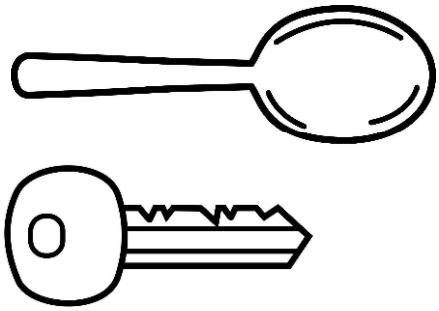

4

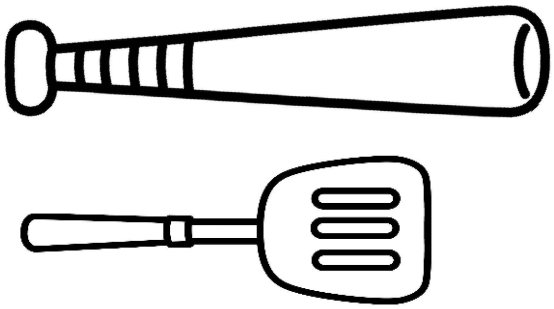

5

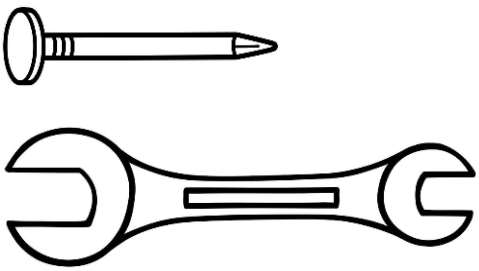

6

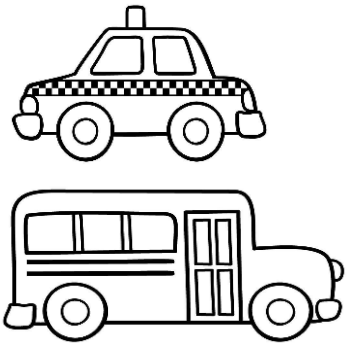

7

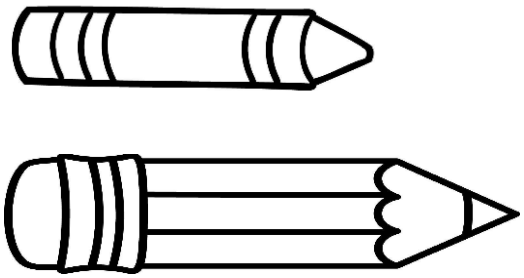

8

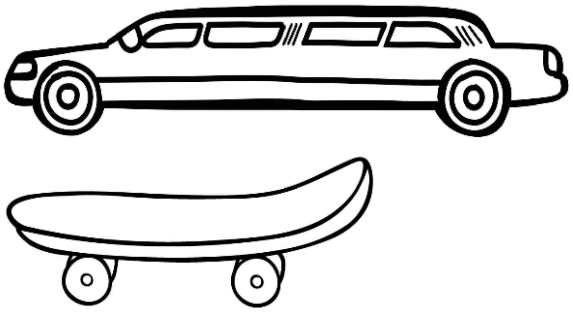

This was: Easy Just Right Hard

(Circle one)

© Miss Giraffe

Name _____

B

comparing length

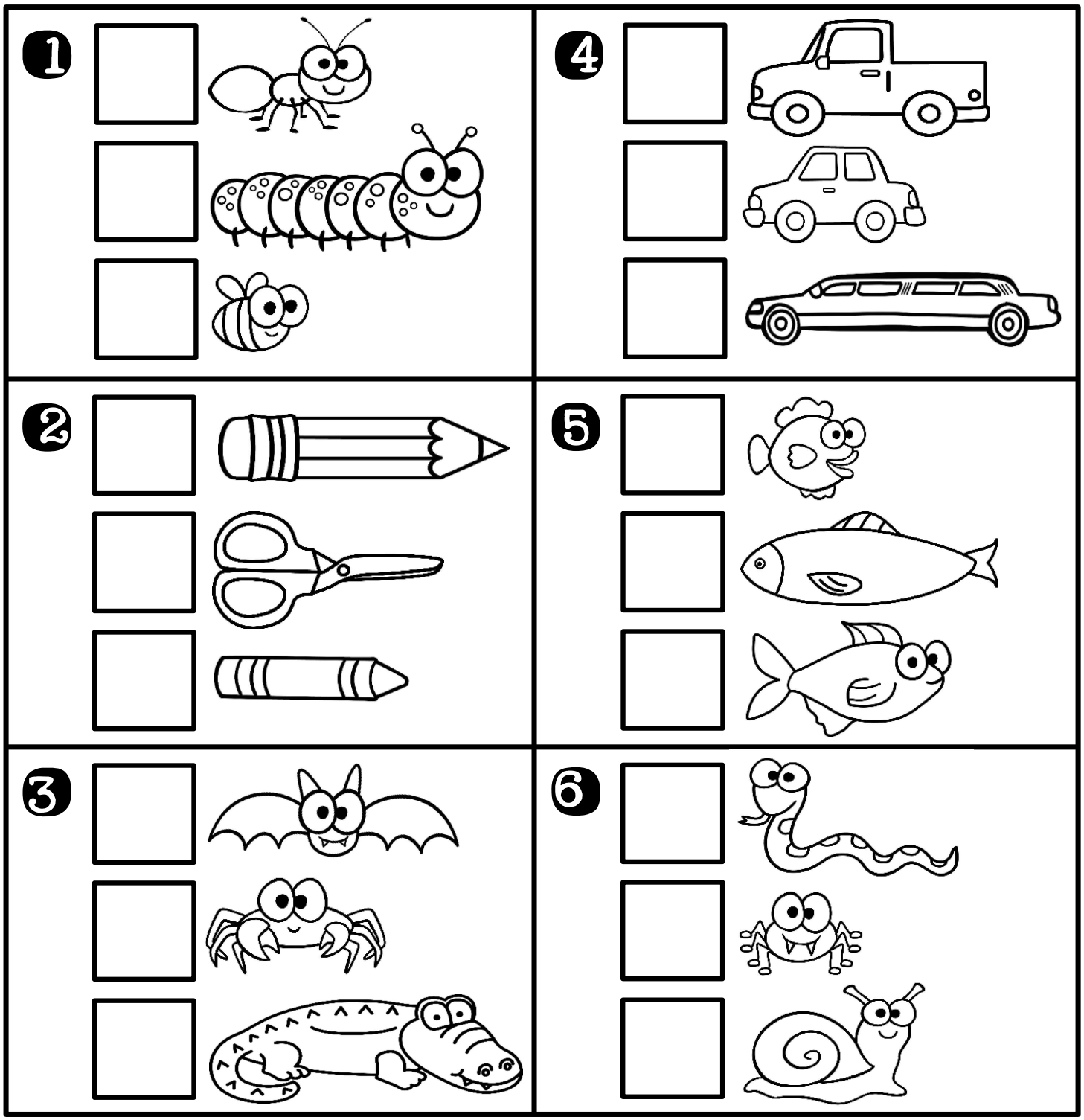

Write 1, 2, or 3 in each box to order the objects by length.

This was: Easy Just Right Hard

(Circle one)

© Miss Giraffe

Name _____

B

Comparing Height

Write 1, 2, or 3 in each box to order the objects by height.

1

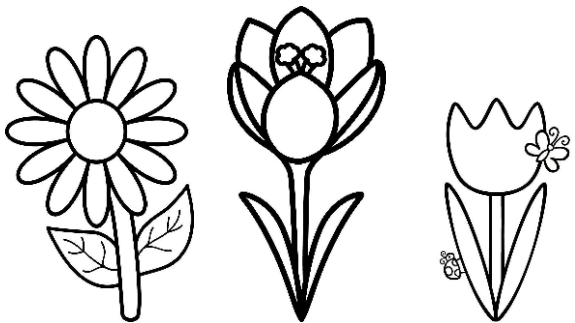

2

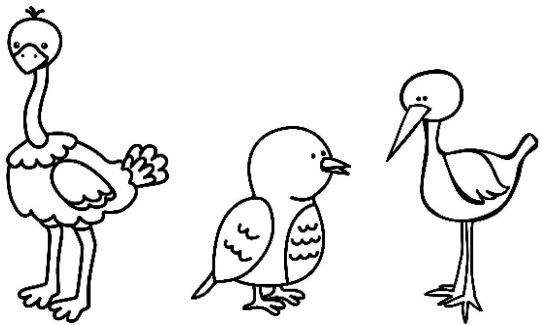

3

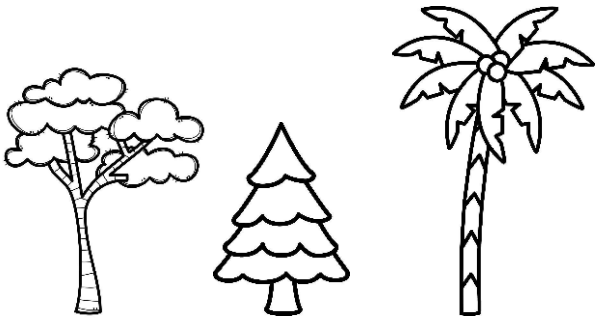

4

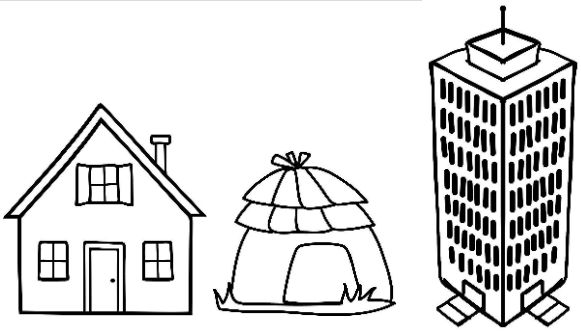

5

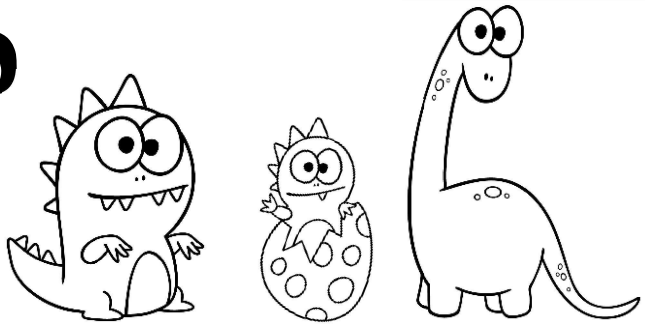

6

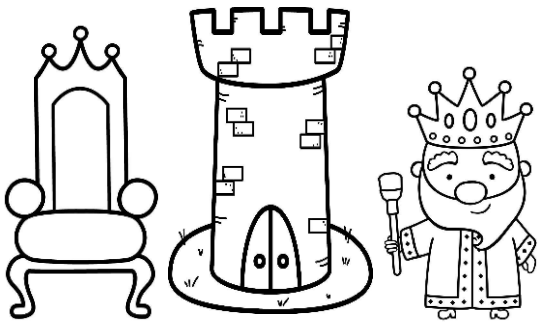

This was: Easy Just Right Hard

(Circle one)

© Miss Giraffe

Name _____

B

Comparing Height

Write 1, 2, or 3 in each box to order the objects by height.

1

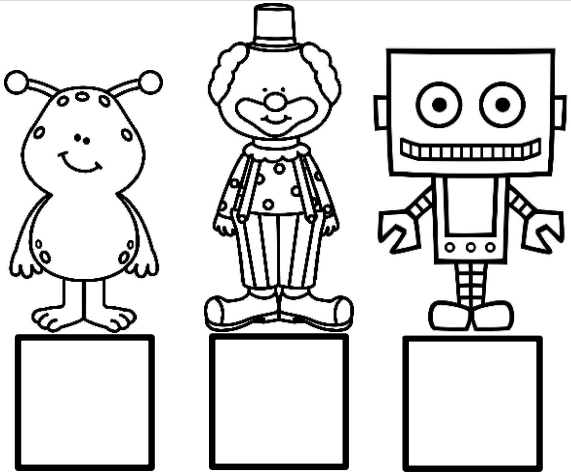

2

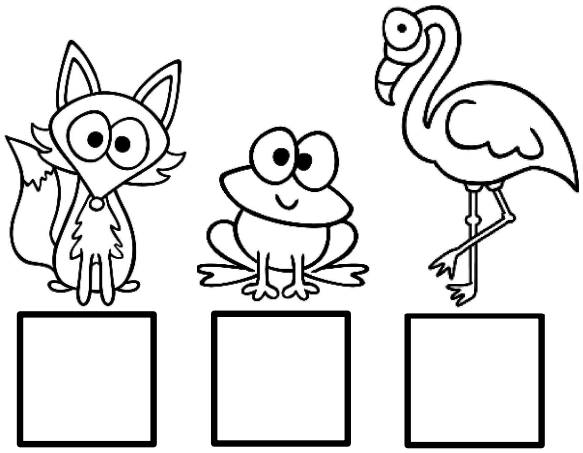

3

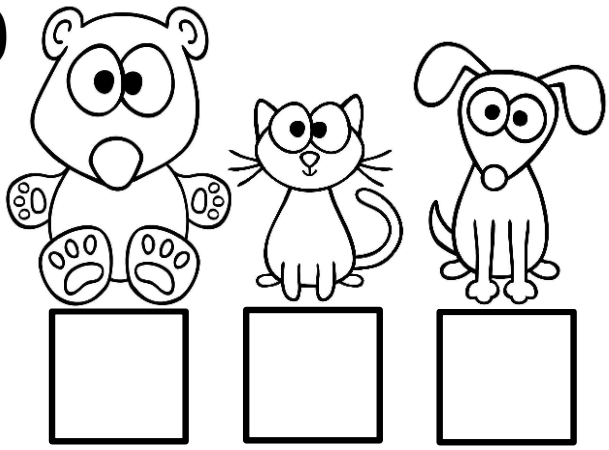

4

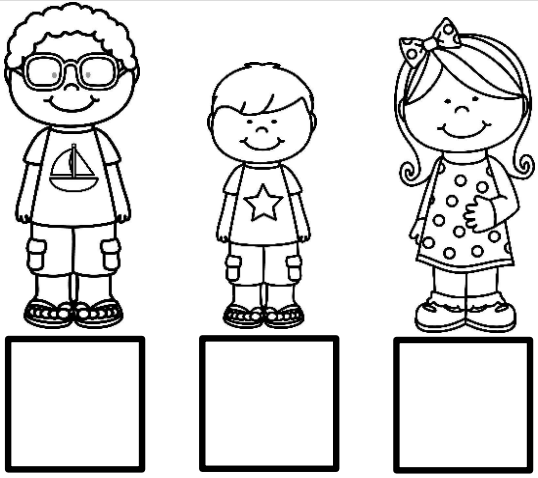

5

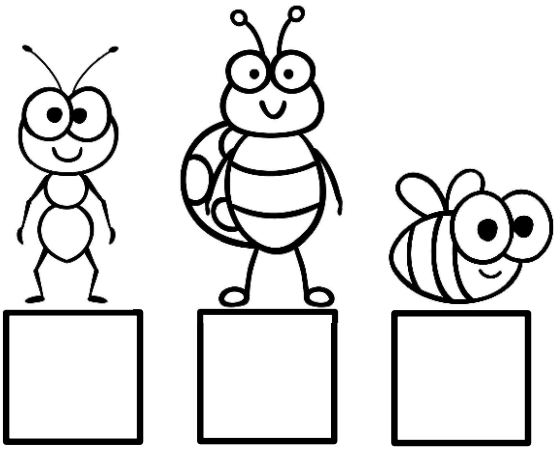

6

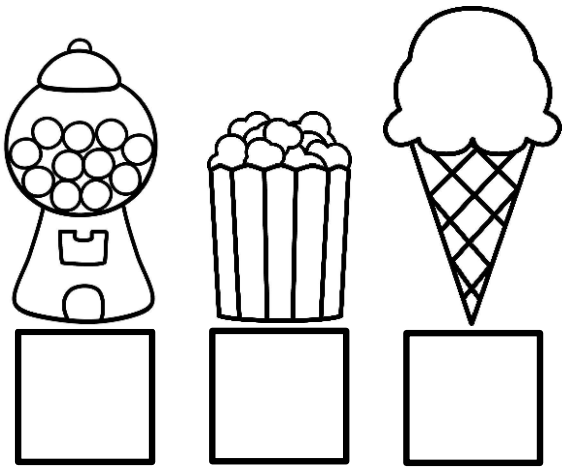

This was: Easy Just Right Hard

(Circle one)

© Miss Giraffe

Name _____

C

comparing length

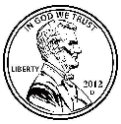

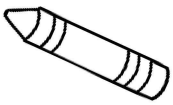

Compare the objects to figure out which is <u>longer</u>.

1.

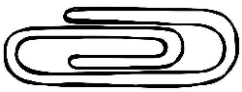

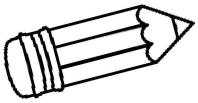

8 pennies or 3 crayons? _____

2.

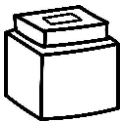

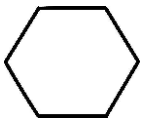

5 paperclips or 5 pencils? _____

3.

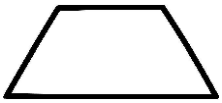

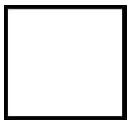

14 cubes or 4 hexagons? _____

4.

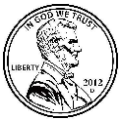

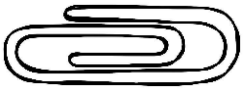

6 trapezoids or 6 squares? _____

5.

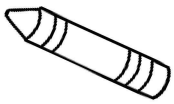

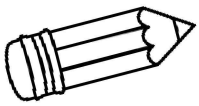

9 pennies or 12 paperclips? _____

6.

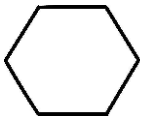

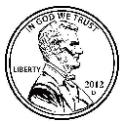

7 crayons or 5 pencils? _____

7. 2 hexagons or 9 pennies? _____

This was: Easy Just Right Hard
(Circle one)

© Miss Giraffe