Name: _____

Mindful MATH 2nd
Money - Lesson 2

COUNTING COINS RECORDING SHEET: Find out how many coins are needed to buy the item on the task card using coin manipulatives. Record answers below.

1	2	3	4
5	6	7	8
9	10	11	12
13	14	15	16

© Proud to be PRIMARY 2019

1

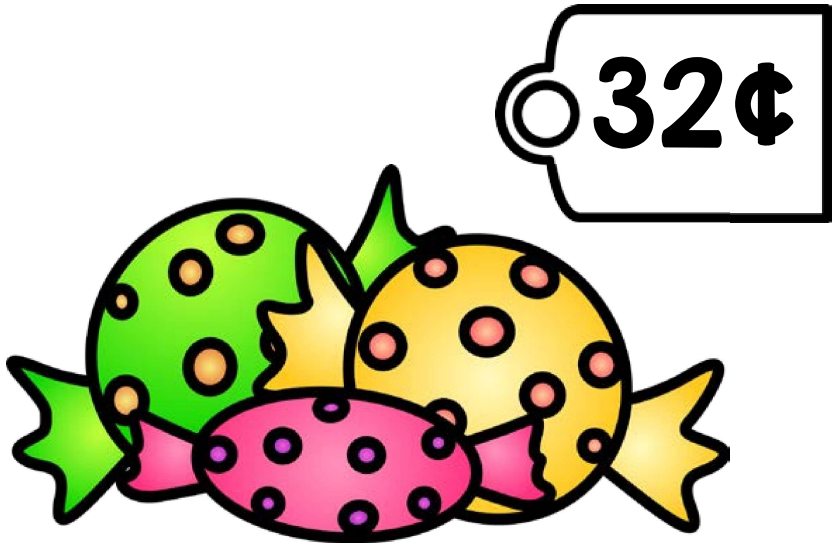

How many 's are needed?

2

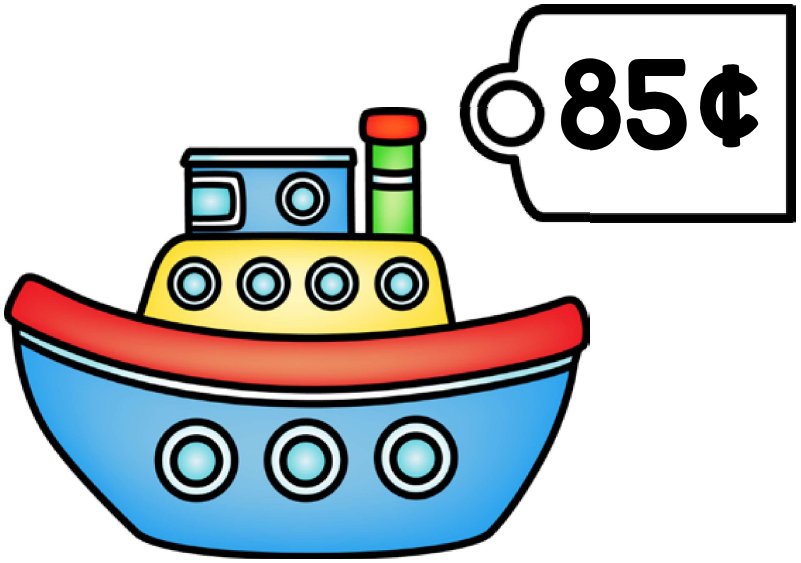

How many 's are needed?

3

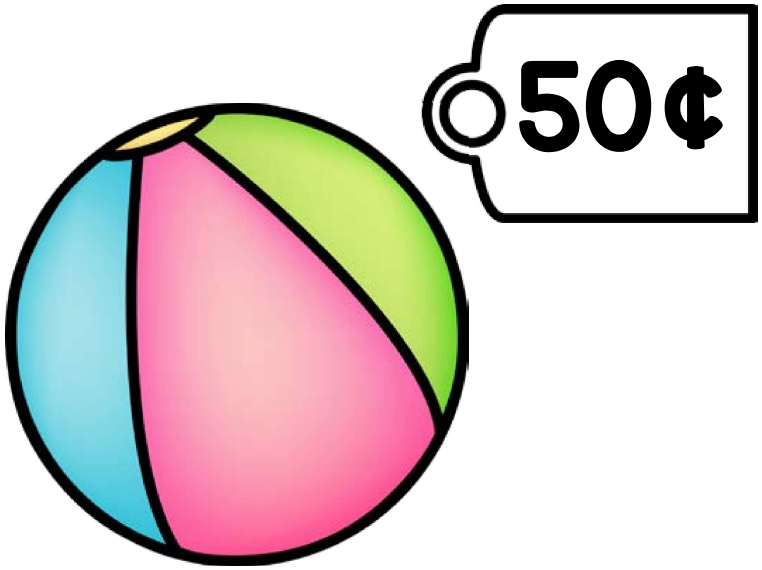

How many 's are needed?

4

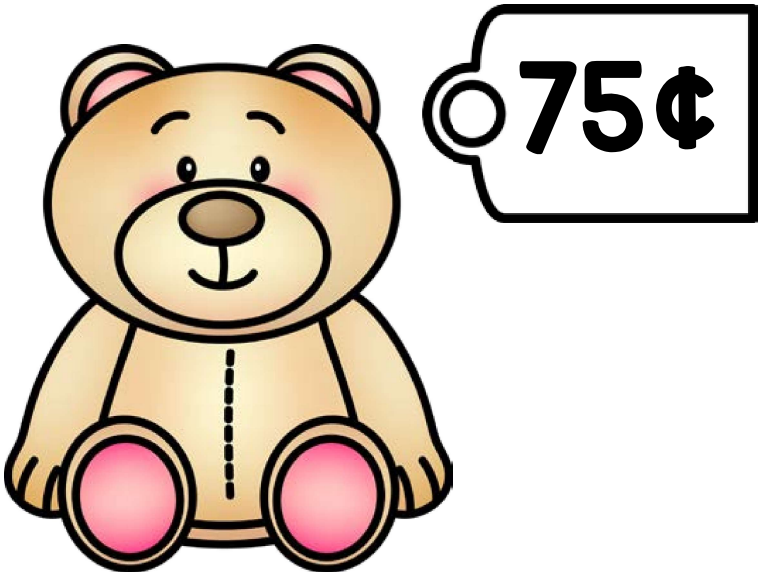

How many 's are needed?

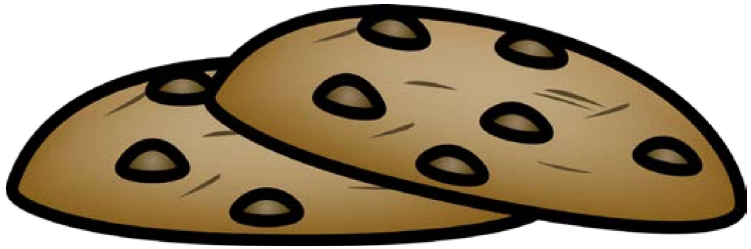

5

17¢

How many 's are needed?

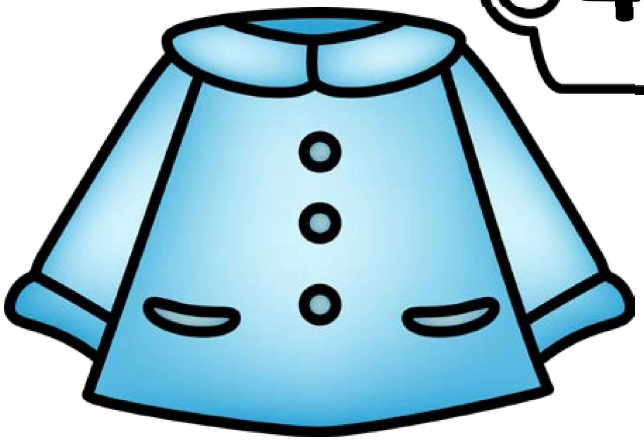

6

45¢

How many 's are needed?

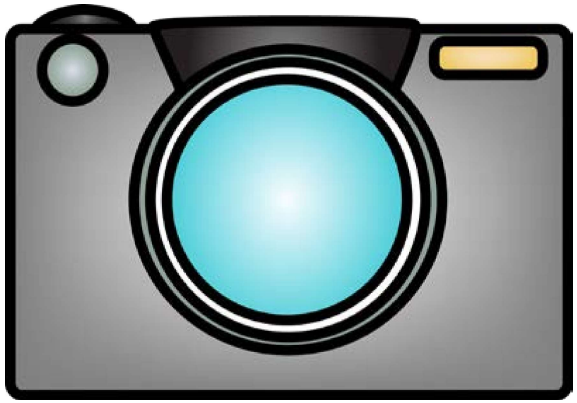

7

80¢

How many 's are needed?

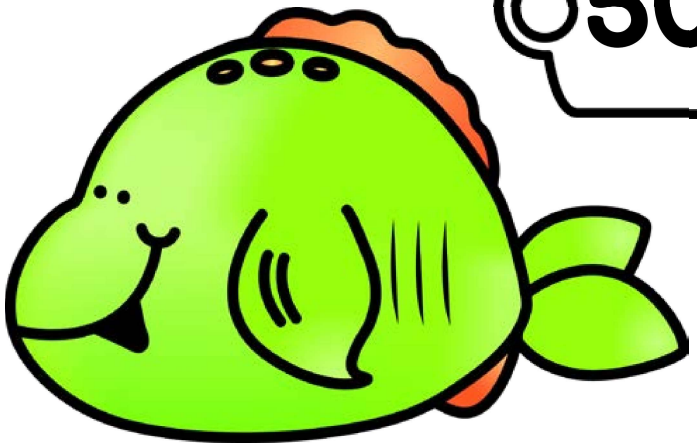

8

50¢

How many 's are needed?

9

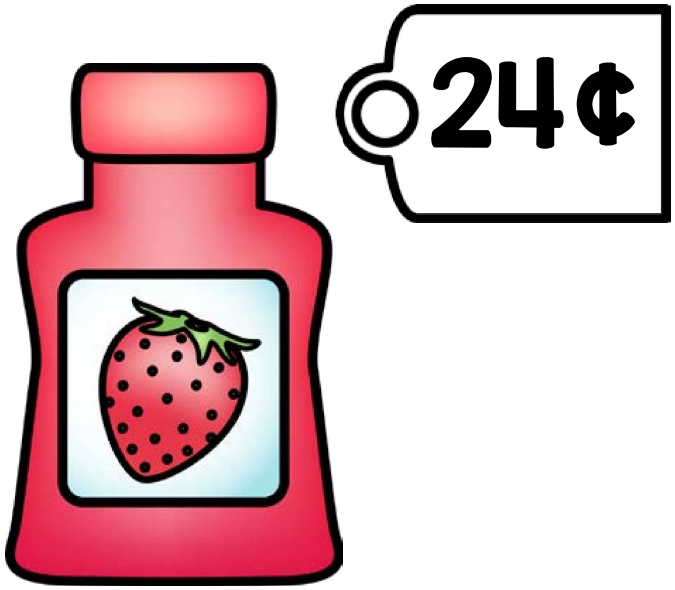

How many 's are needed?

10

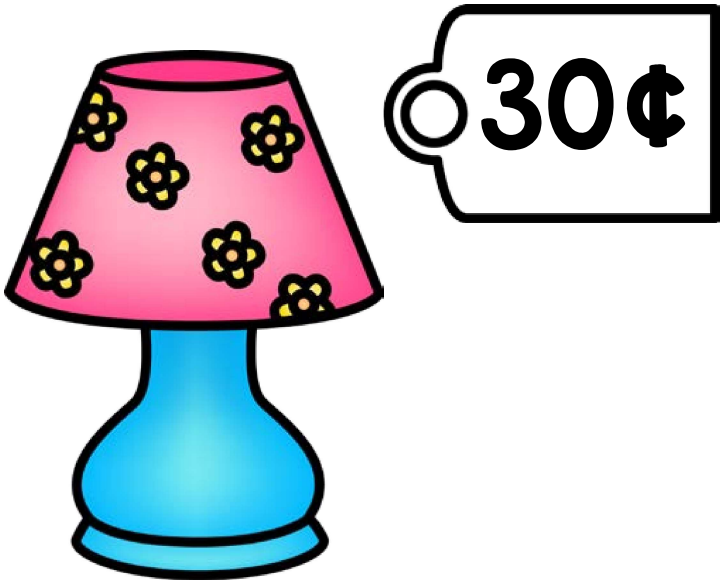

How many 's are needed?

11

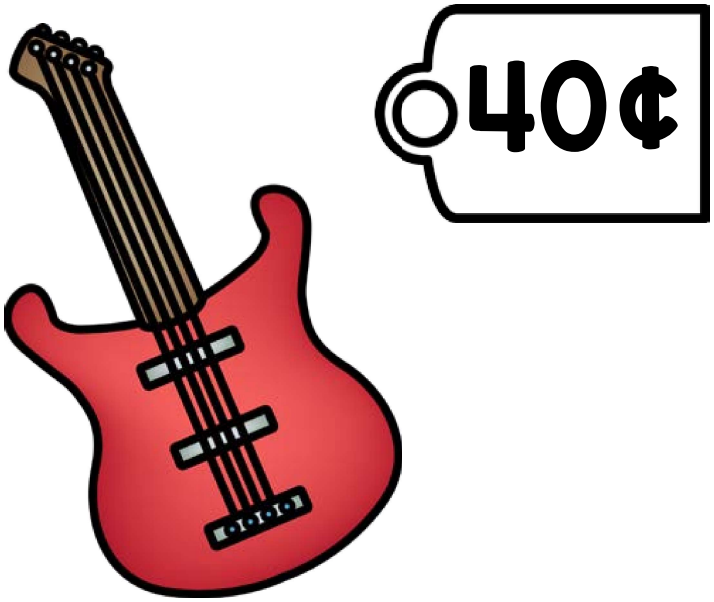

How many 's are needed?

12

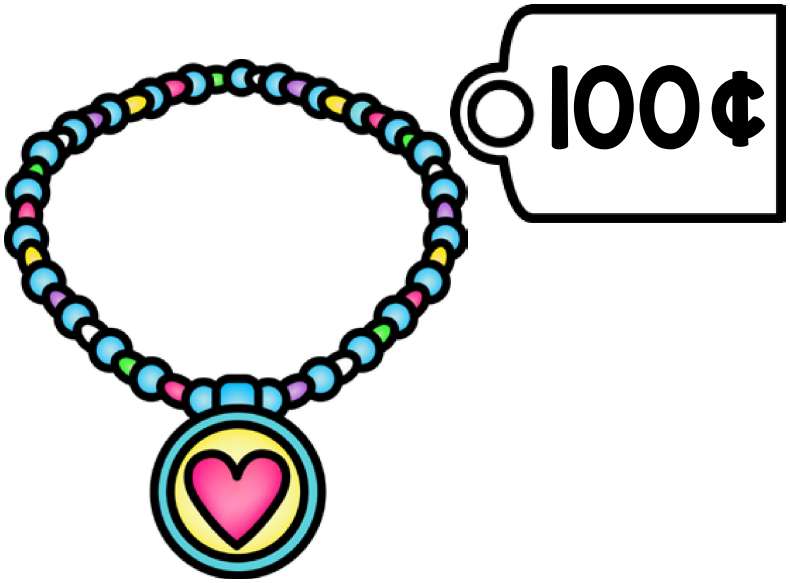

How many 's are needed?

13

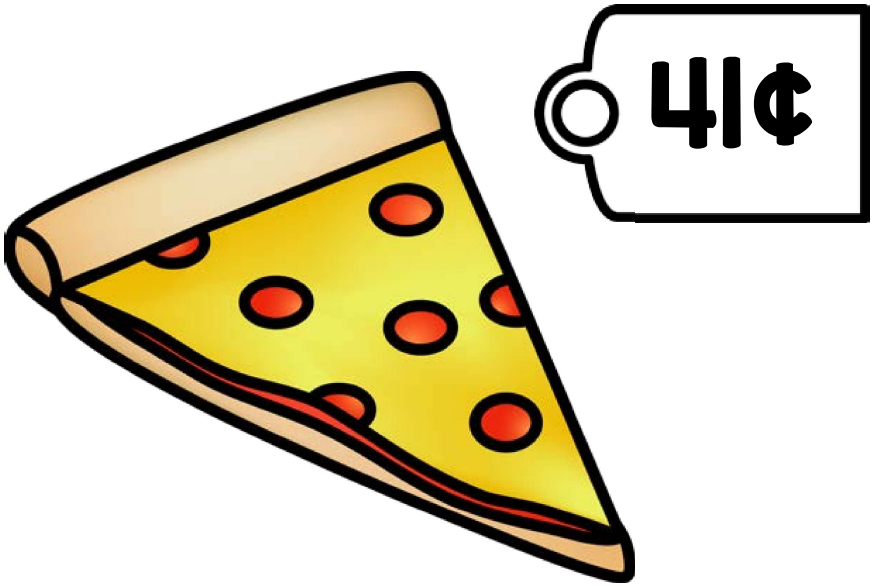

How many 's are needed?

14

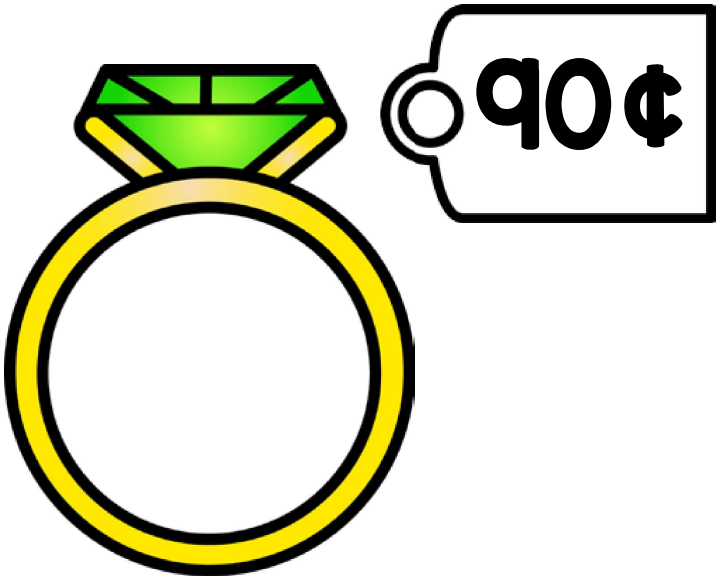

How many 's are needed?

15

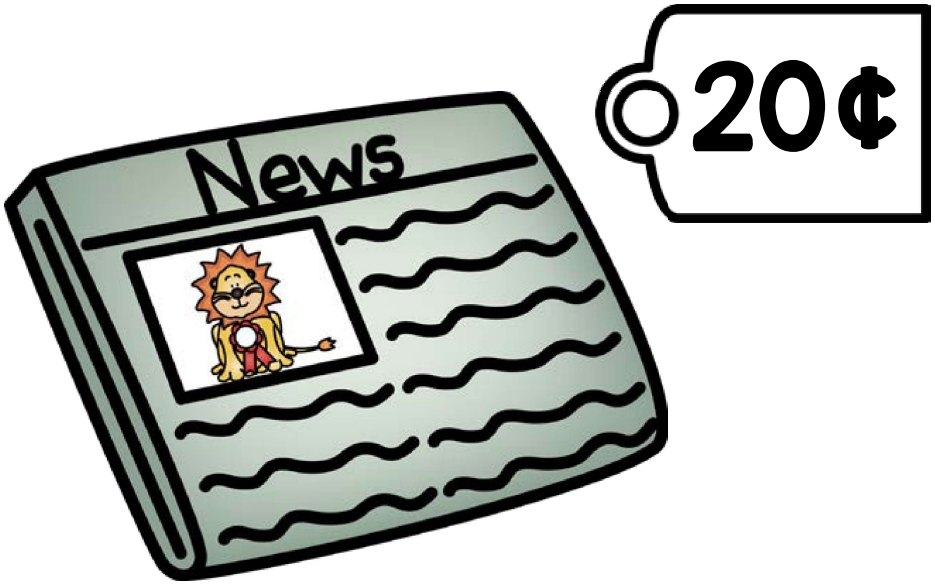

How many 's are needed?

16

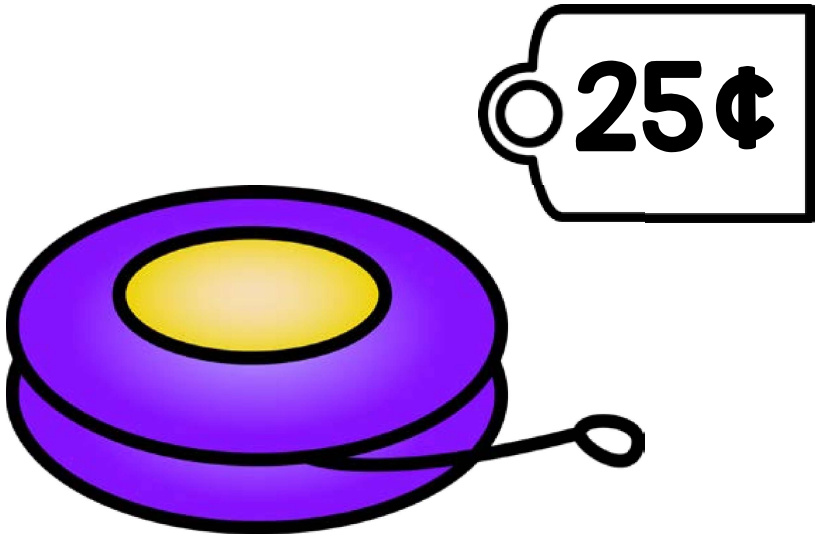

How many 's are needed?