Name: _____

Mindful MATH 2nd
Money - Lesson 3

MONEY SCOOT RECORDING SHEET: Answer the question on each Money Scoot card and record answers below.

1	2	3	4
5	6	7	8
9	10	11	12
13	14	15	16

© Proud to be PRIMARY 2019

①

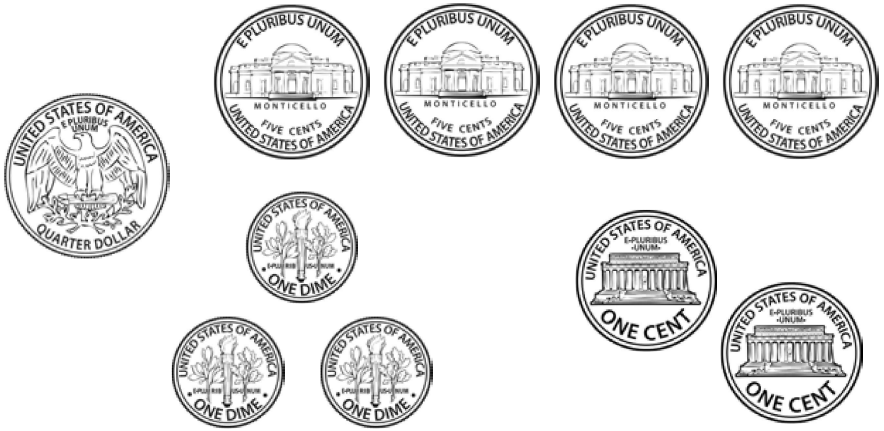

What's the total value?

②

What's the total value?

1 quarter
3 dimes
7 nickels
2 pennies

③

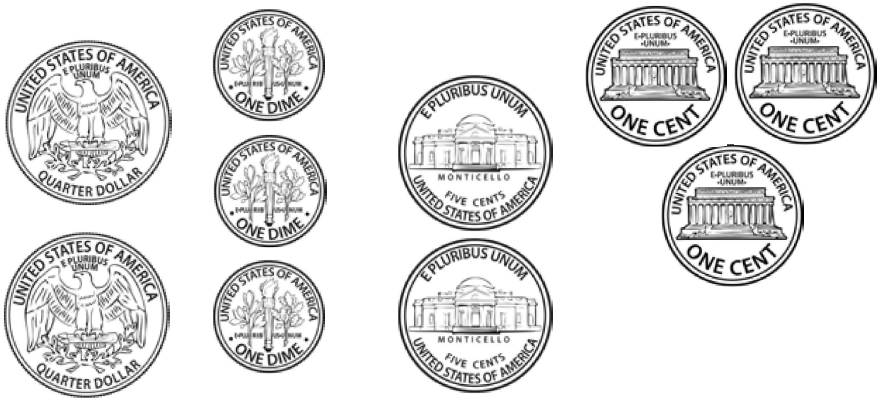

What's the total value?

④

Draw coins to show...

70¢

© Proud to be PRIMARY 2019

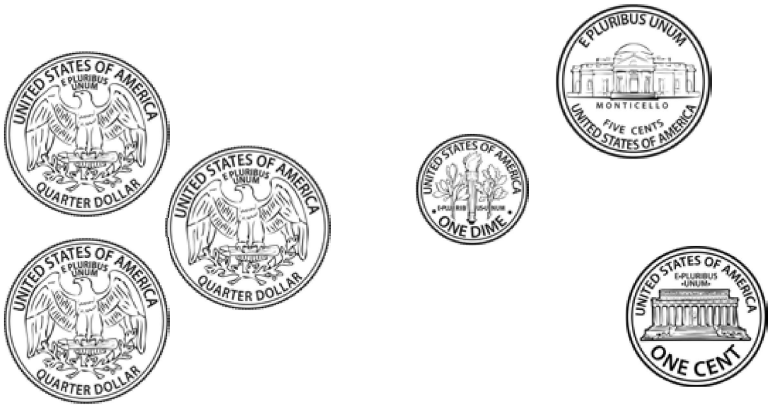

5

What's the total value?

6

What's the total value?

2 quarters
1 dime
5 nickels
8 pennies

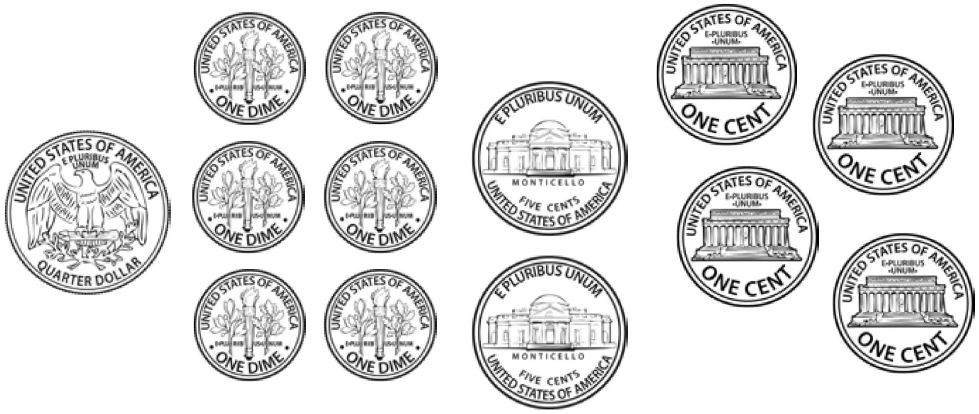

7

What's the total value?

8

Draw coins to show...

32¢

© Proud to be PRIMARY 2019

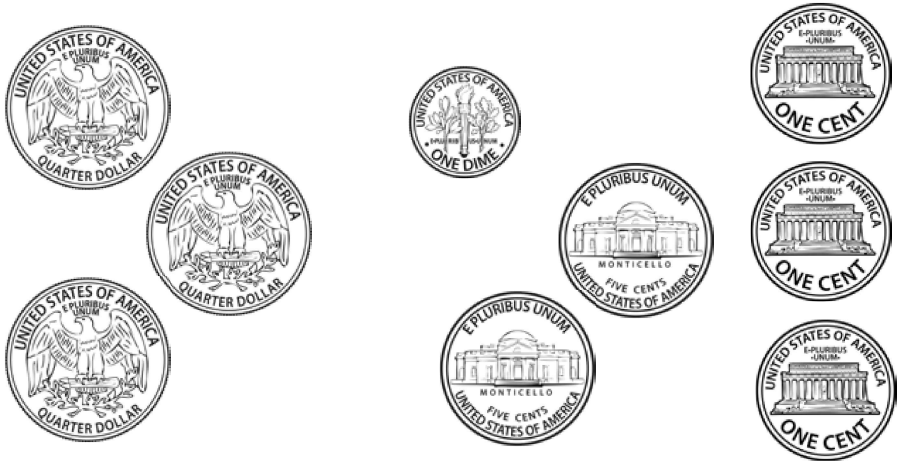

9

What's the total value?

10

What's the total value?

3 quarters
1 dime
2 nickels
4 pennies

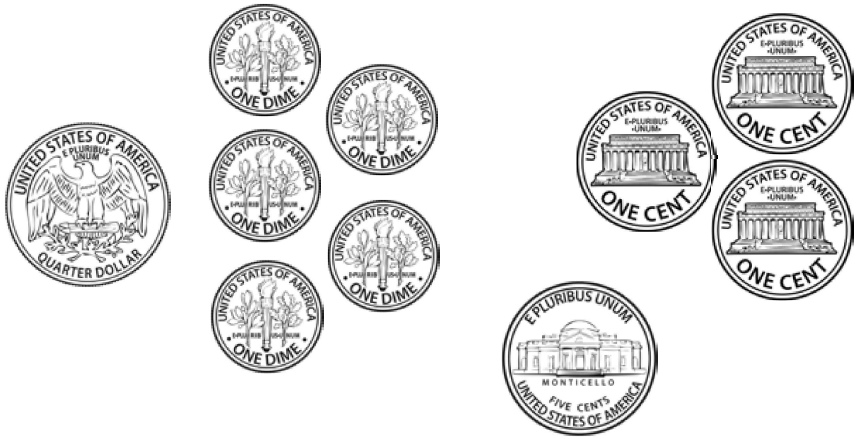

11

What's the total value?

12

Draw coins to show...

84¢

© Proud to be PRIMARY 2019

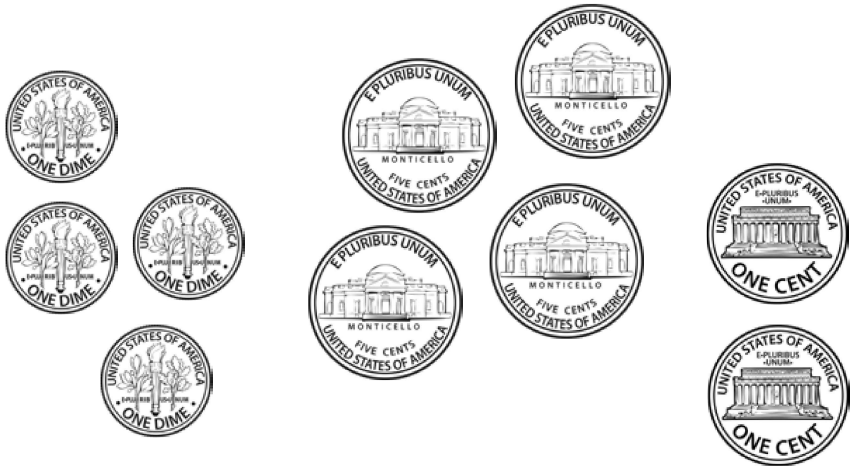

13

What's the total value?

14

What's the total value?

1 quarter
4 dimes
3 nickels
6 pennies

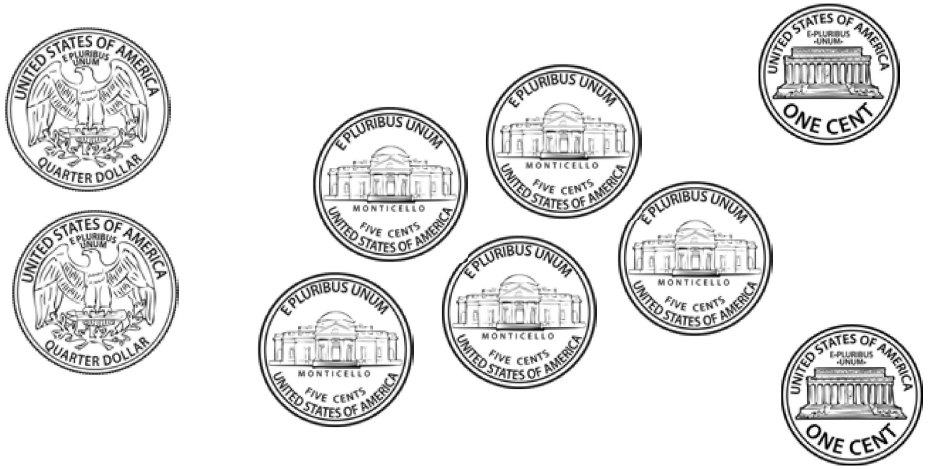

15

What's the total value?

16

Draw coins to show...

55¢

© Proud to be PRIMARY 2019