Measure Me

Write your name in the box.

Measure yourself in robots and write how many robots tall you are.

Measure and write how many aliens tall you are.

Write a friend's name in the next box and help them measure how many aliens and robots tall they are.

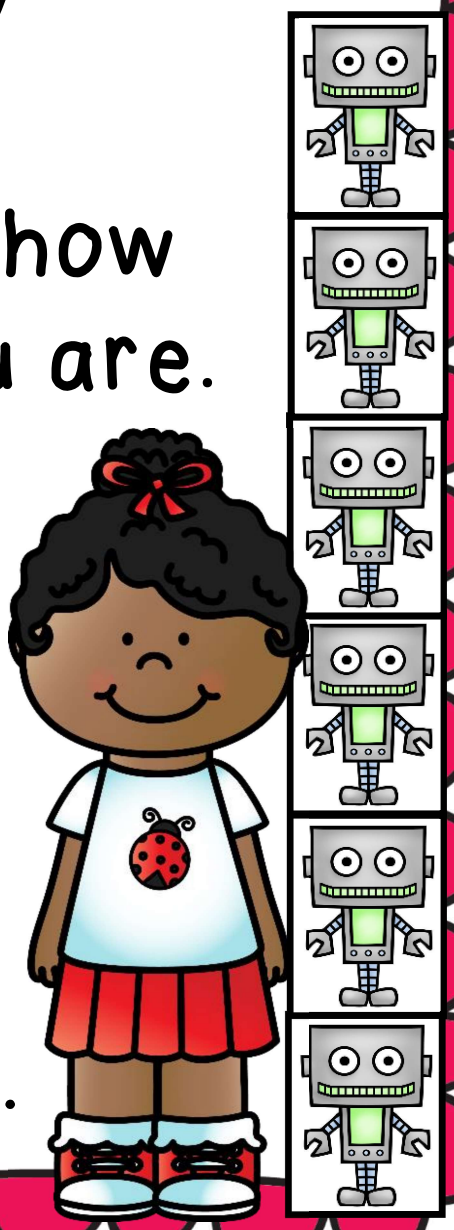

© Miss Giraffe

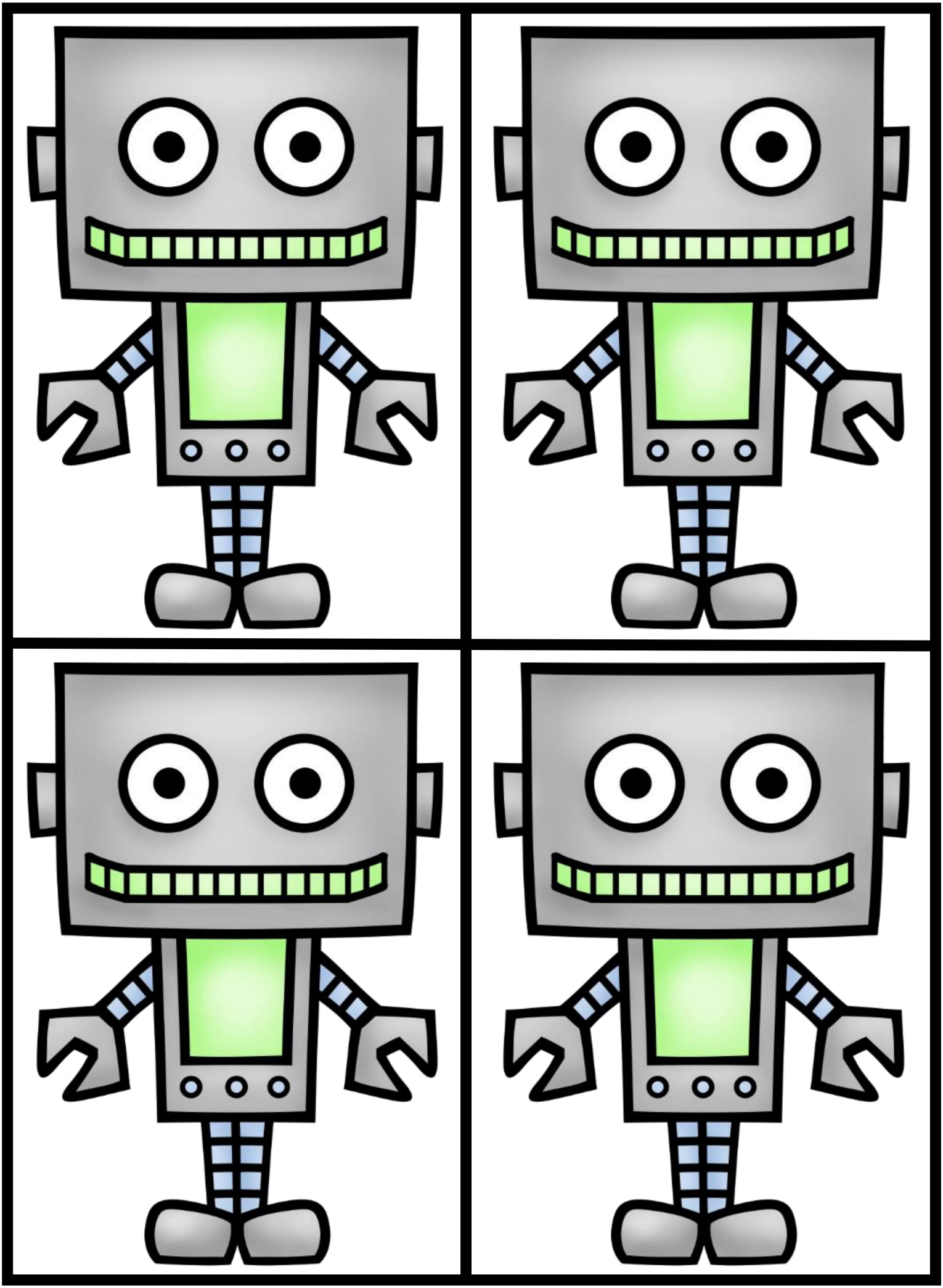

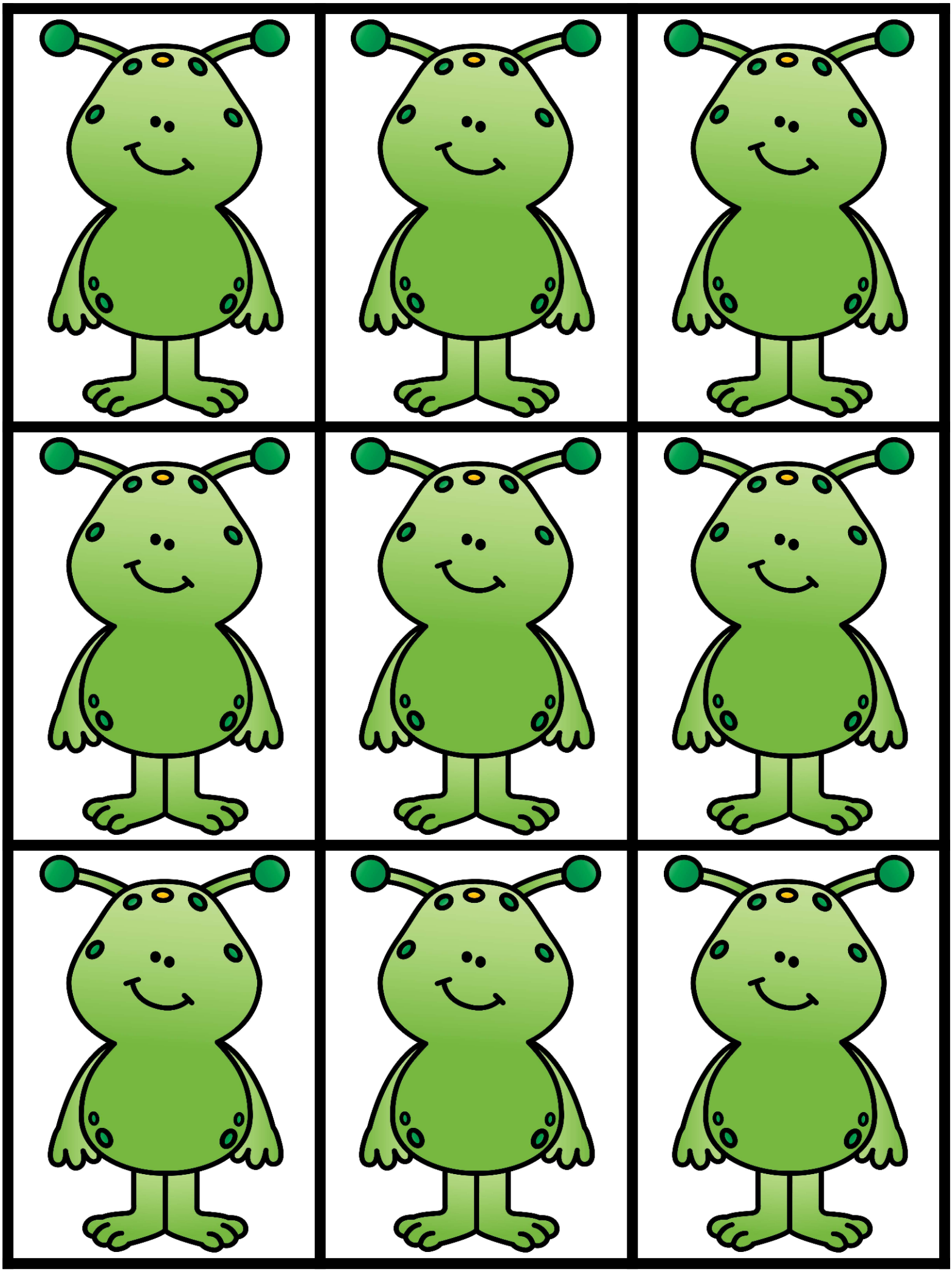

© Miss Giraffe

Name _____

Measure Me!

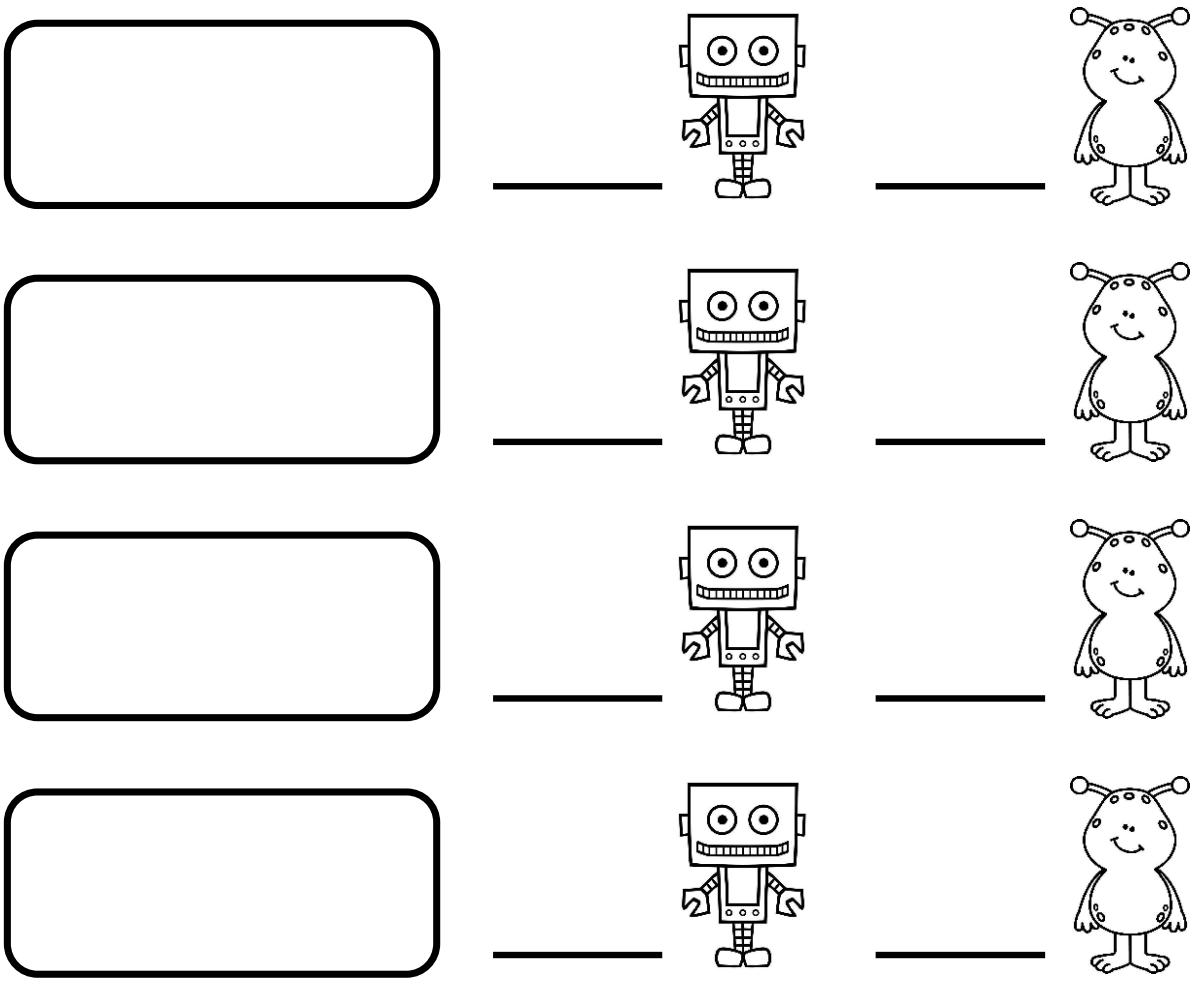

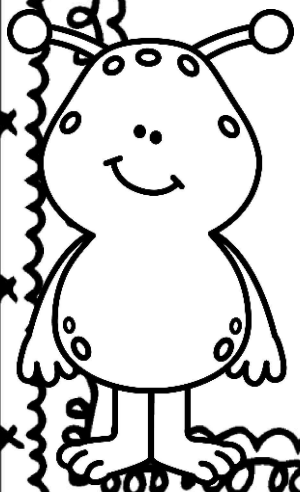

I am shorter than _____

I am taller than _____

© Miss Giraffe

Name _____

Measure Me!

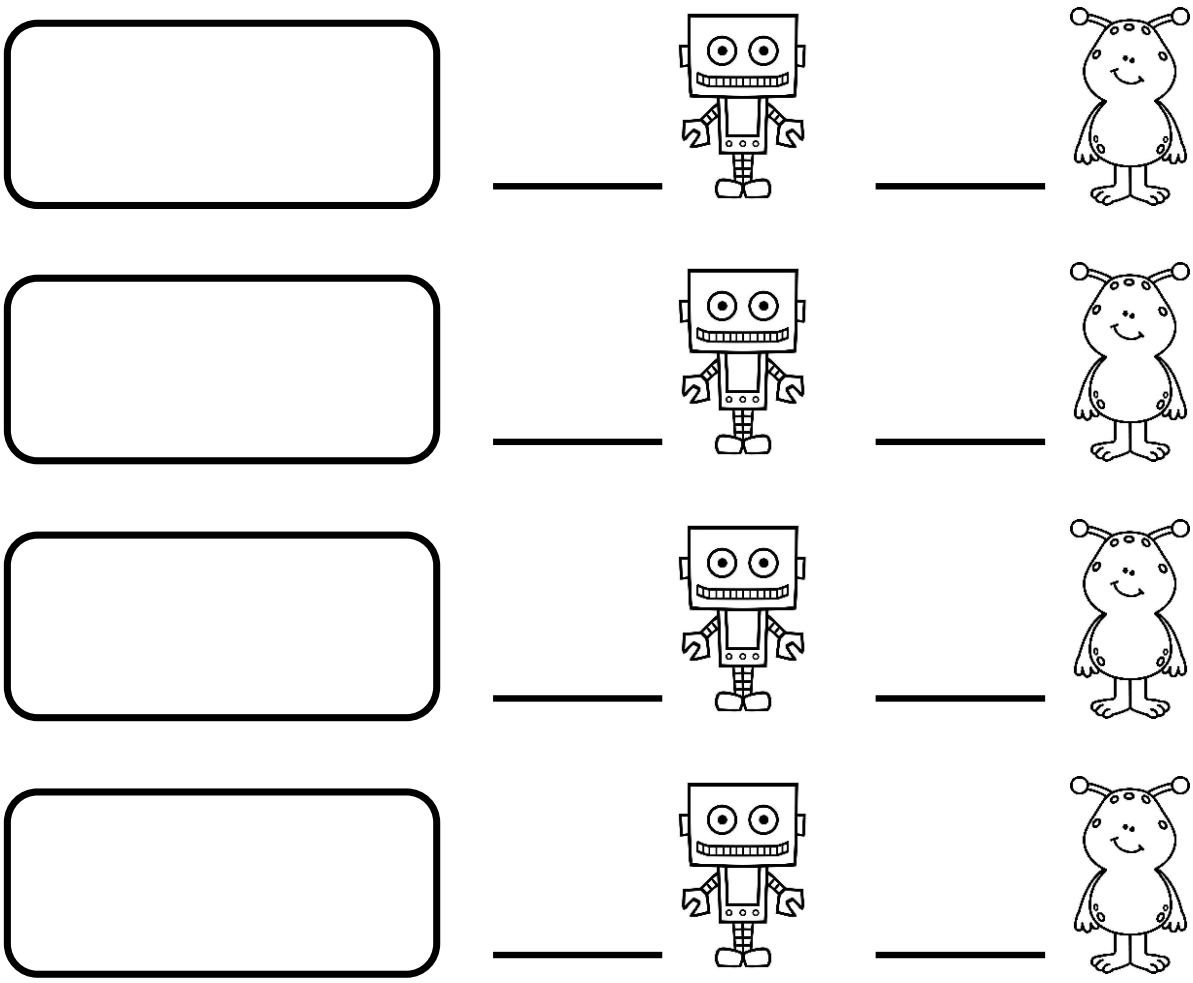

Which is taller: 4 robots or 5 aliens?

Explain why. _____

_____

_____