Name: - - - - - - - - - - - - - - -

Mindful MATH
Measure. & Time – **Lesson 9**

DIRECTIONS: Add the missing hand on each clock to represent the time given.

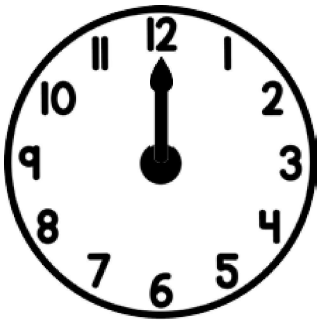 10 o'clock	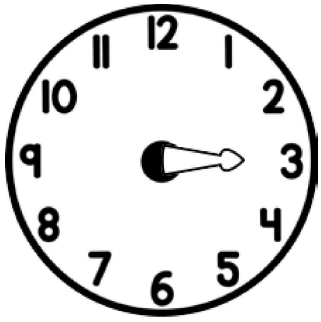 3 o'clock	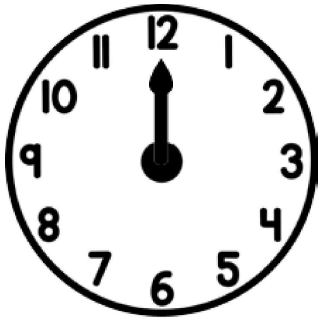 8 o'clock
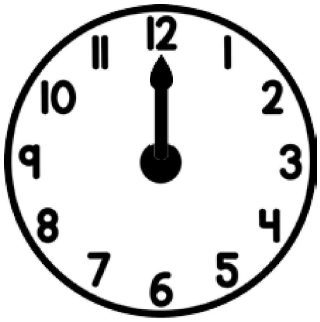 2 o'clock	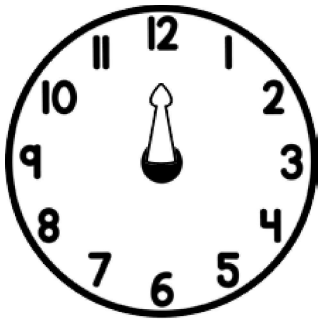 12 o'clock	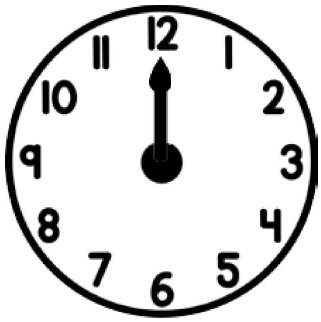 9 o'clock
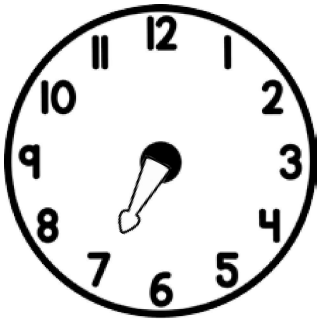 7 o'clock	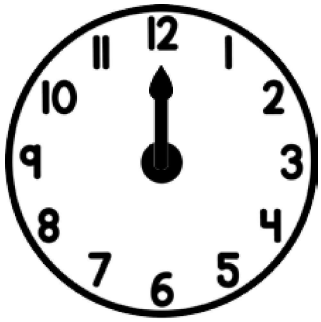 1 o'clock	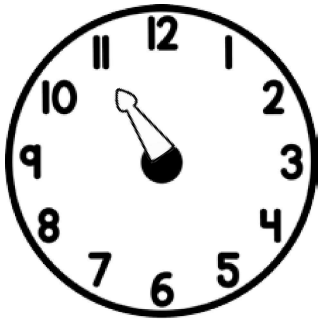 11 o'clock
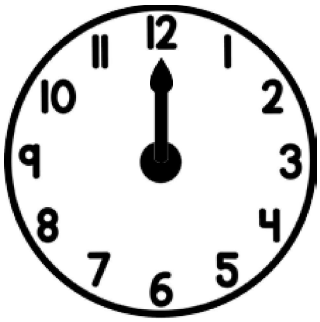 4 o'clock	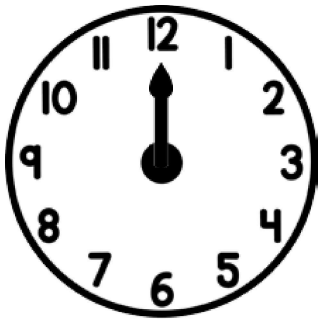 6 o'clock	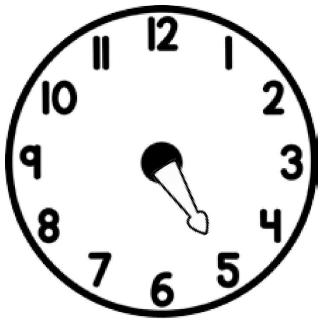 5 o'clock

© Proud to be PRIMARY 2017

Name: - - - - - - - - - - - - - - -

Mindful MATH
Measure. & Time – **Lesson 9**

DIRECTIONS: Add the hour and minute hand on each clock to represent the time given.

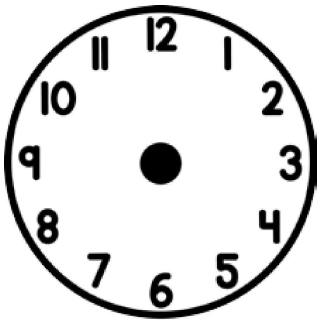 1 o'clock	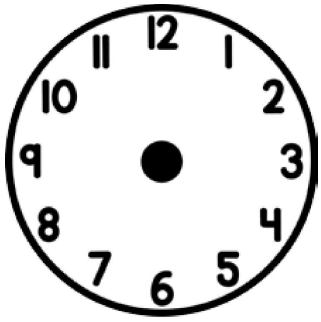 11 o'clock	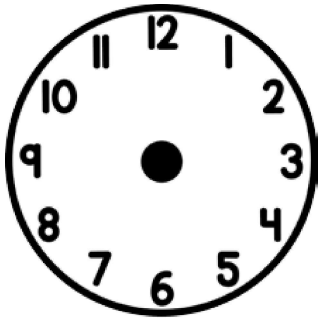 7 o'clock
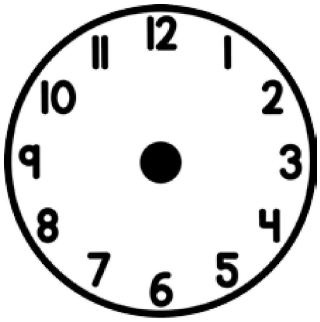 9 o'clock	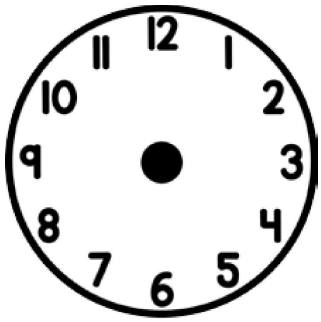 3 o'clock	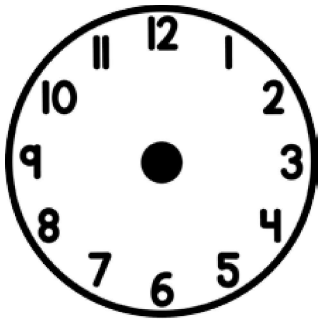 5 o'clock
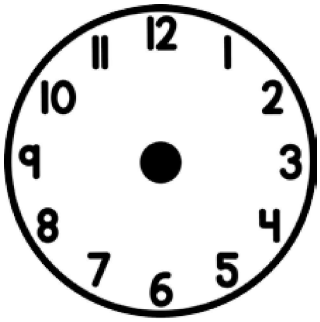 12 o'clock	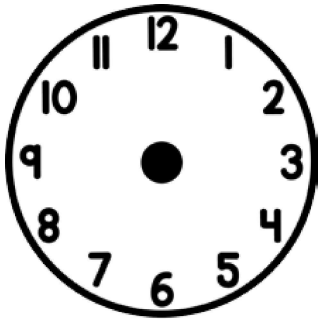 10 o'clock	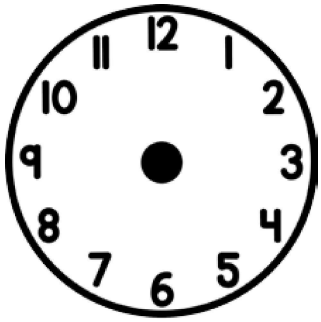 2 o'clock
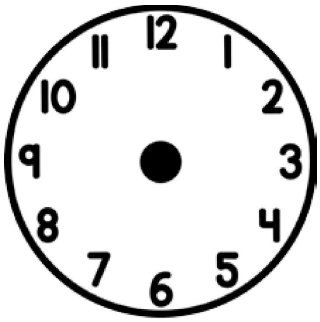 6 o'clock	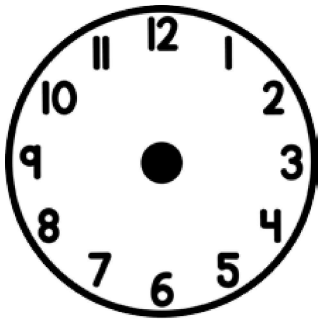 4 o'clock	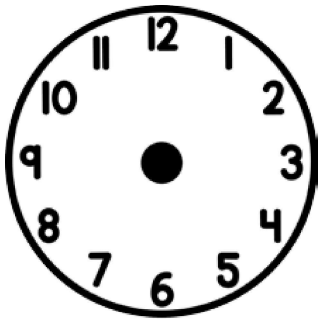 8 o'clock

© Proud to be PRIMARY 2017

Name: _____

Mindful MATH
Measure. & Time – **Lesson 9**

DIRECTIONS: Write the time to the hour given the analog clocks.

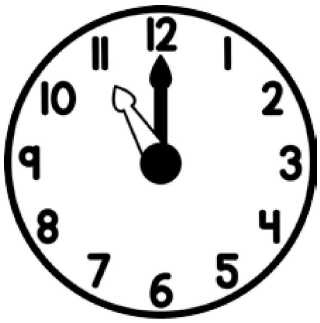 _____ o'clock	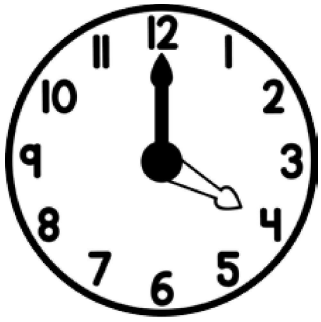 _____ o'clock	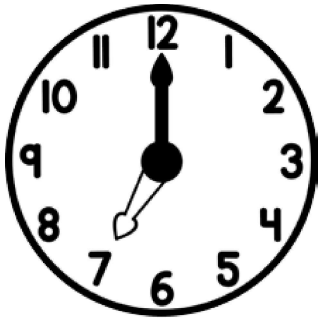 _____ o'clock
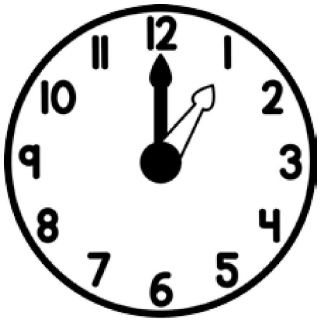 _____ o'clock	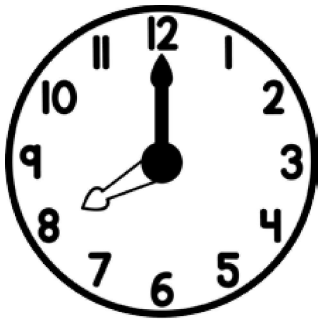 _____ o'clock	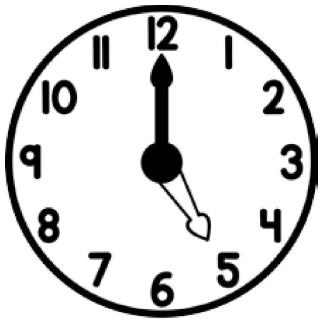 _____ o'clock
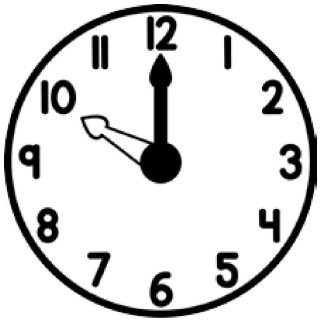 _____ o'clock	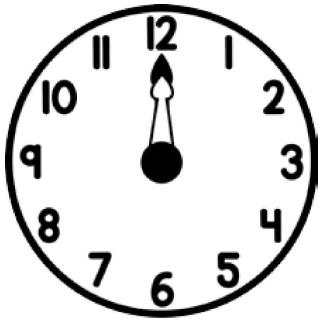 _____ o'clock	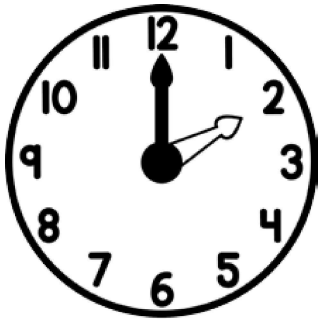 _____ o'clock
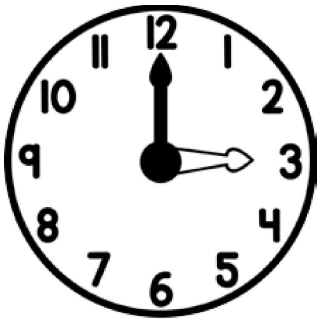 _____ o'clock	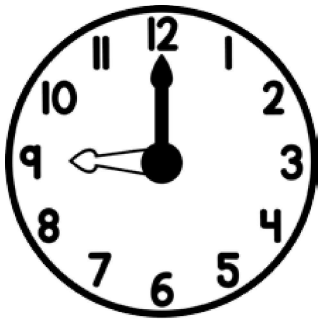 _____ o'clock	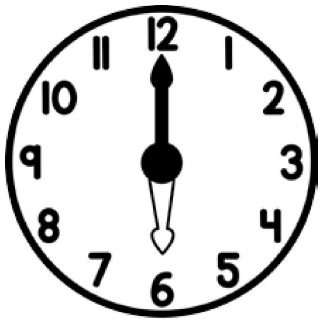 _____ o'clock

© Proud to be PRIMARY 2017

1

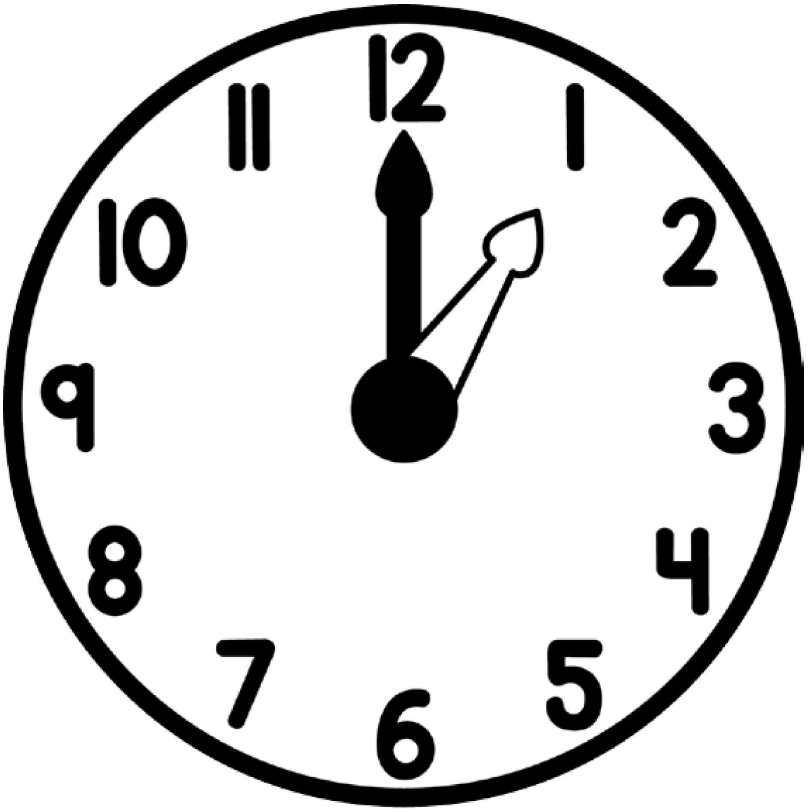

2

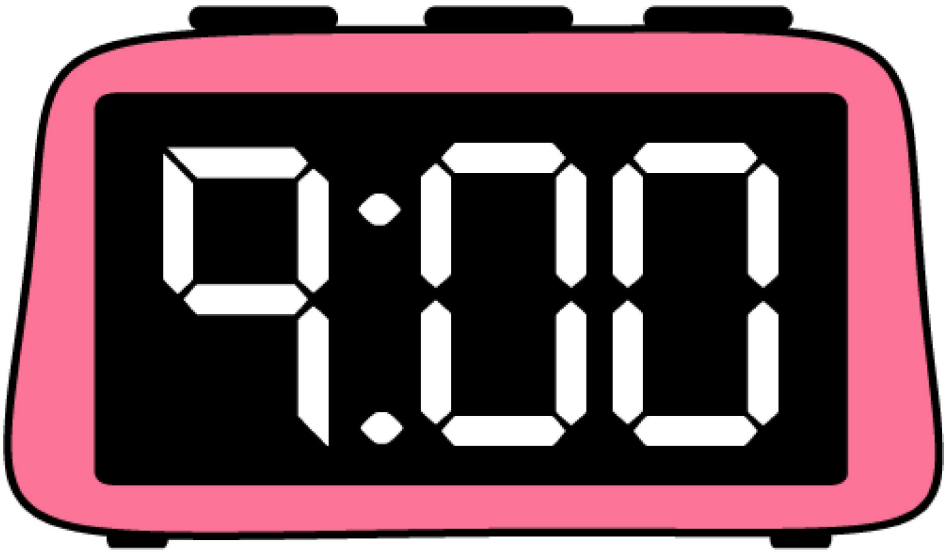

© Proud to be PRIMARY 2017

Print, laminate, and cut the cards. Post the cards around the room for students to solve.

3

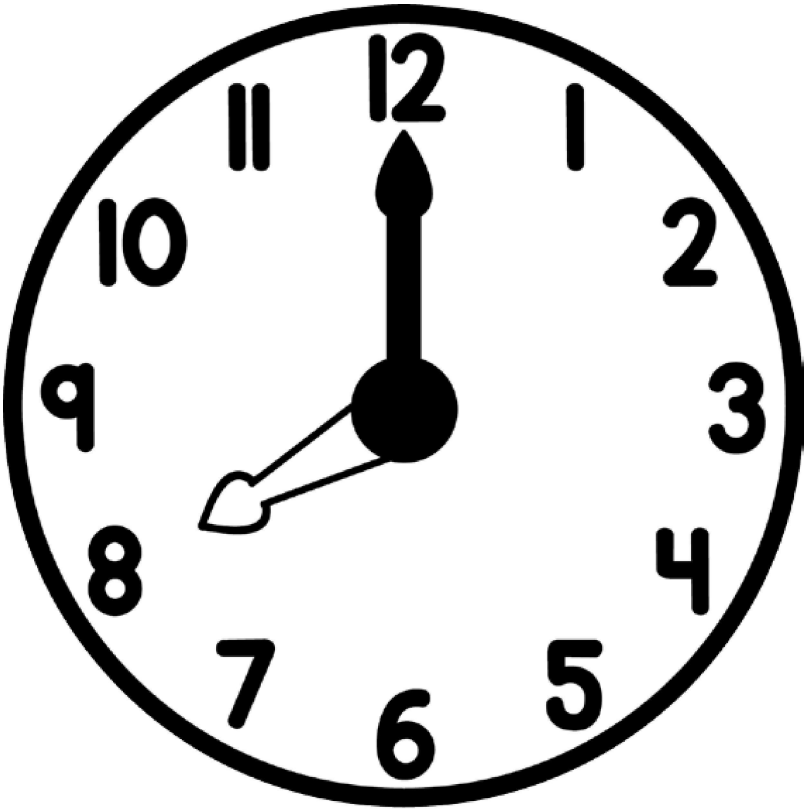

4

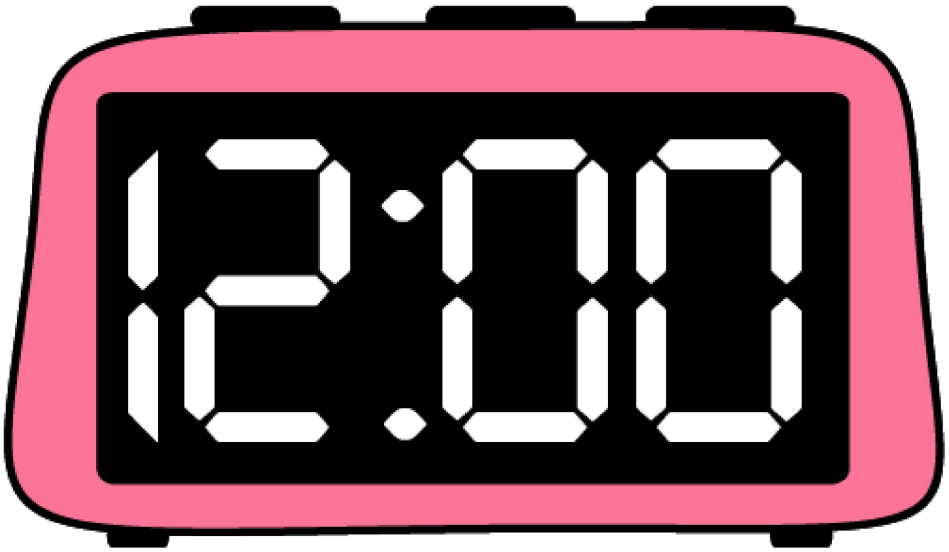

© Proud to be PRIMARY 2017

Print, laminate, and cut the cards. Post the cards around the room for students to solve.

5

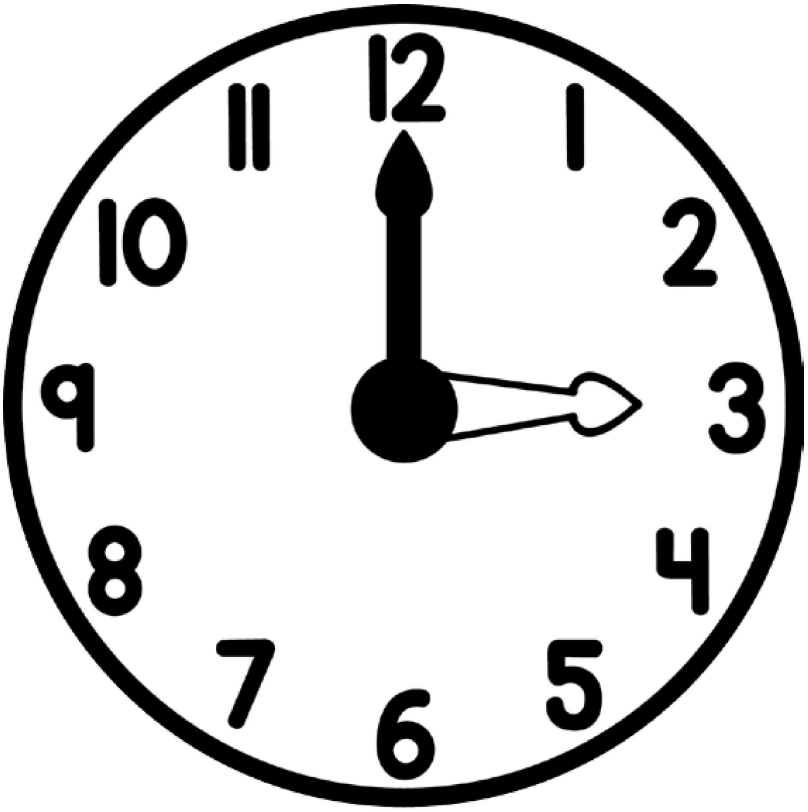

6

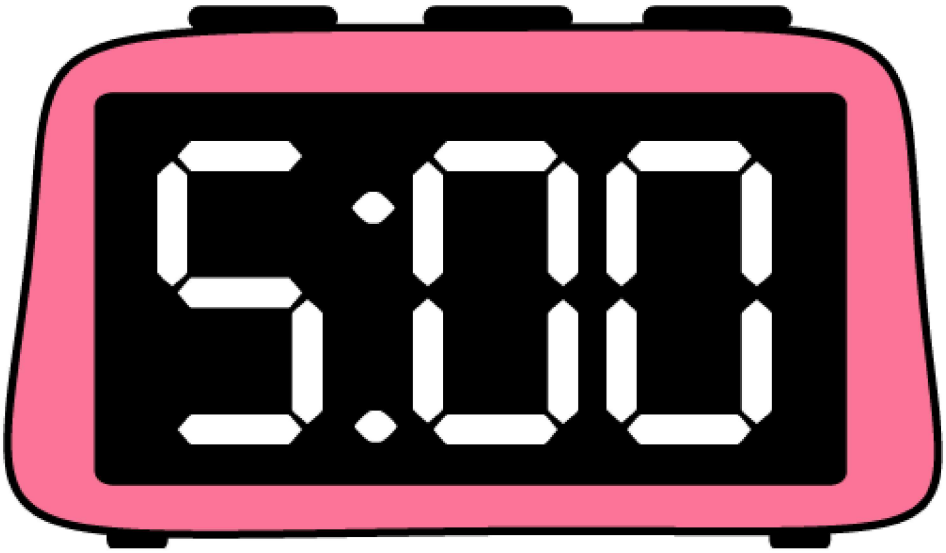

© Proud to be PRIMARY 2017

Print, laminate, and cut the cards. Post the cards around the room for students to solve.

7

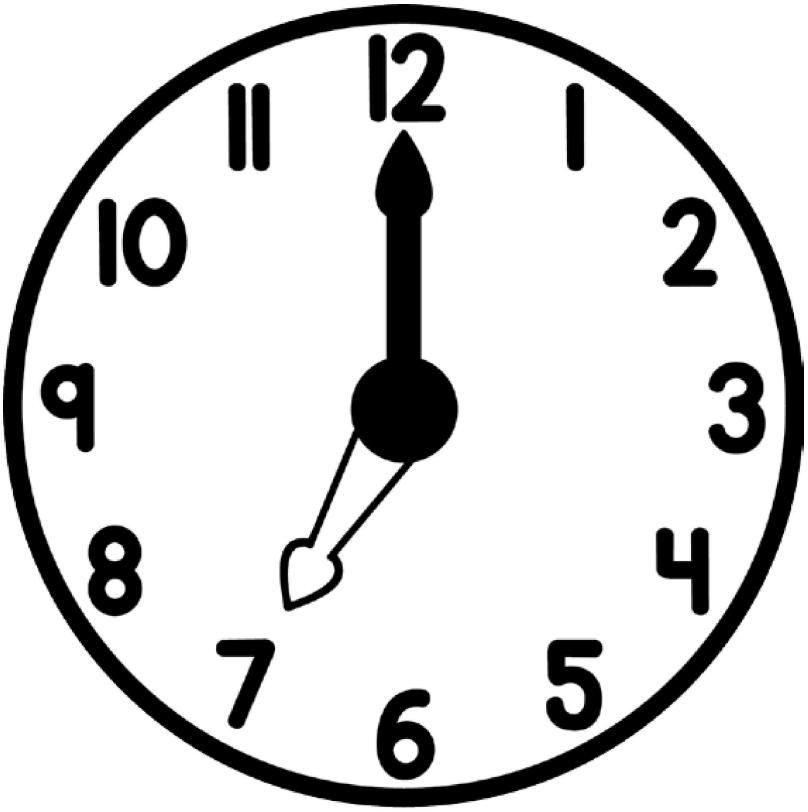

8

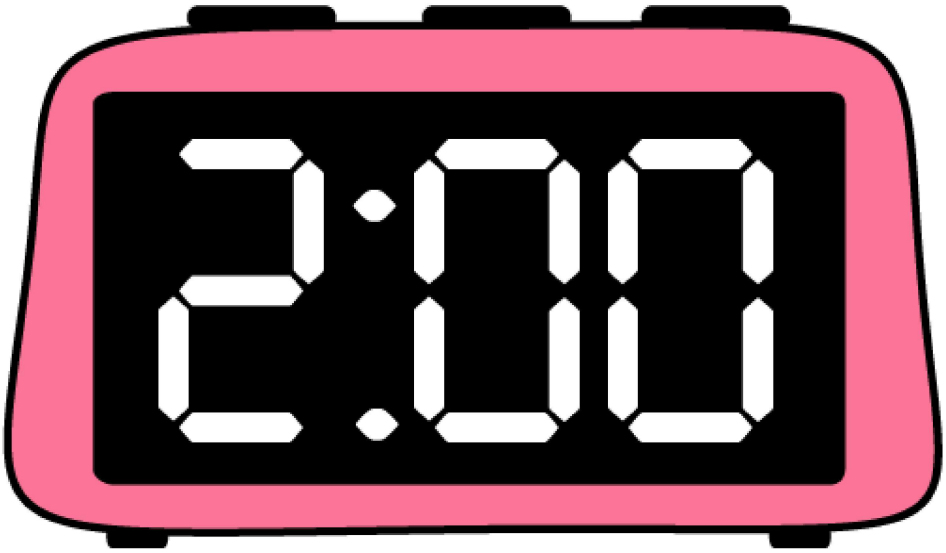

© Proud to be PRIMARY 2017

Print, laminate, and cut the cards. Post the cards around the room for students to solve.

9

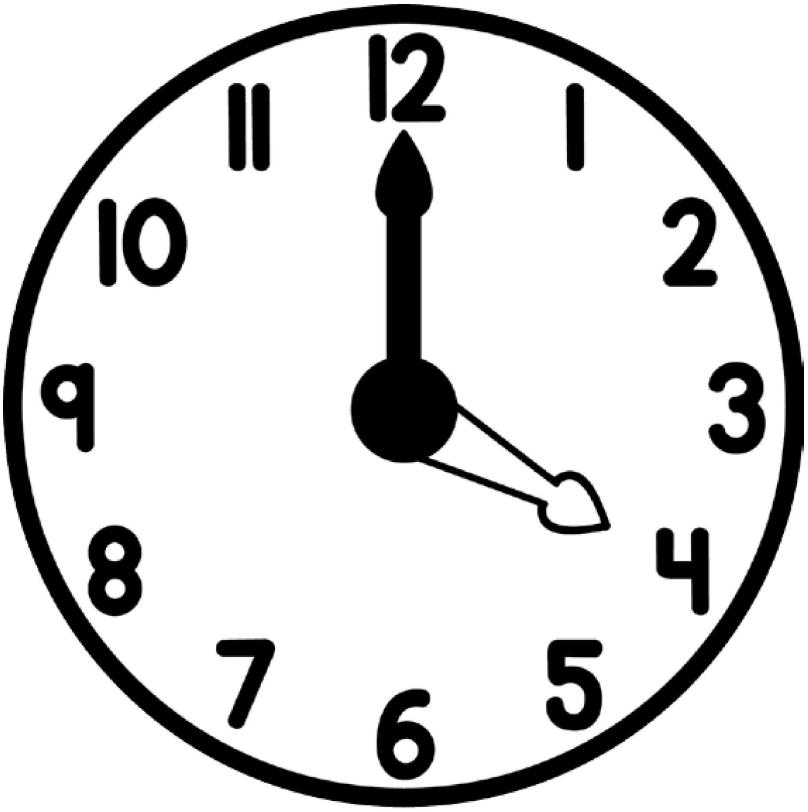

10

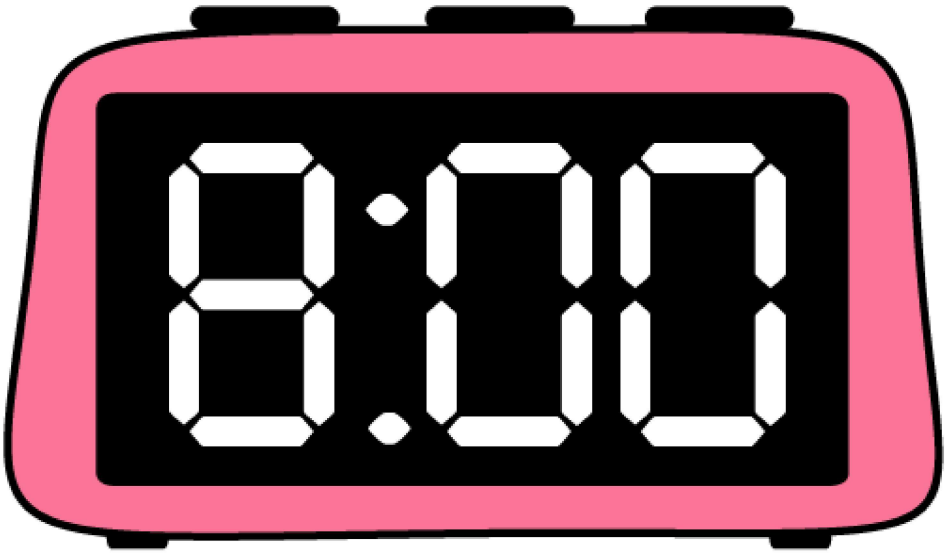

© Proud to be PRIMARY 2017

Print, laminate, and cut the cards. Post the cards around the room for students to solve.

11

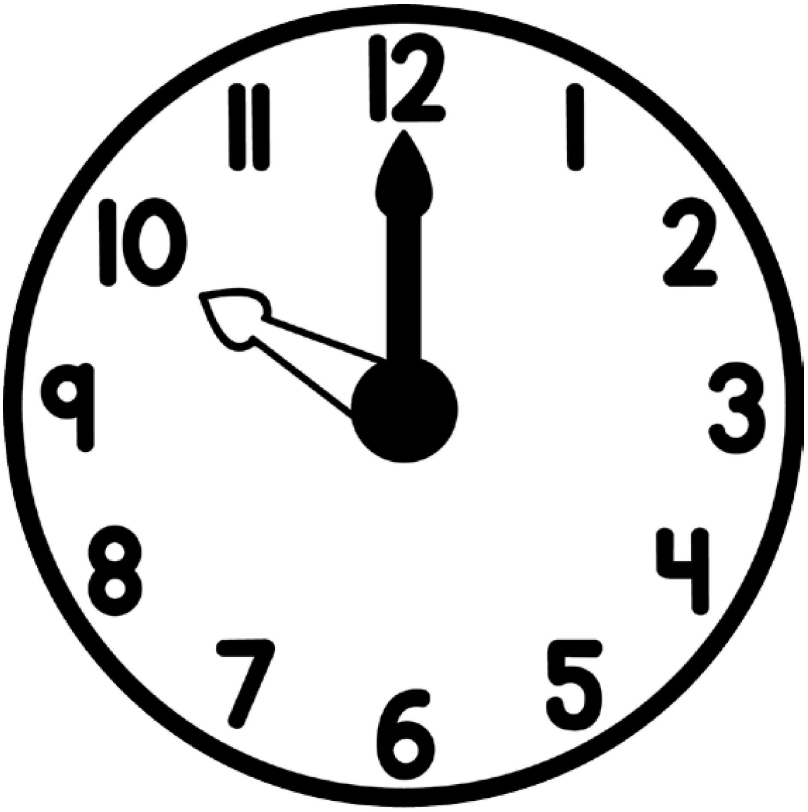

12

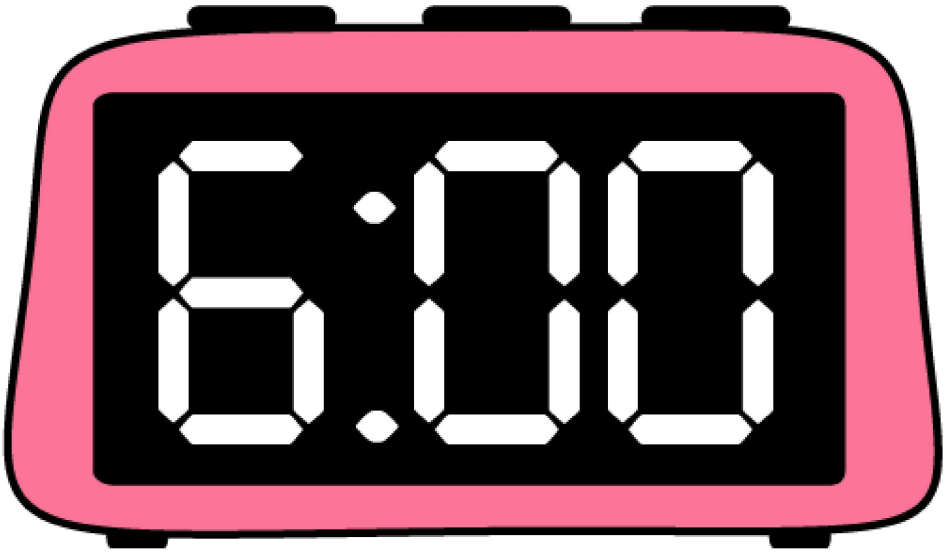

© Proud to be PRIMARY 2017

Print, laminate, and cut the cards. Post the cards around the room for students to solve.

Name: _____

Mindful MATH
Measure. & Time - Lesson 9

HOUR SCOOT RECORDING SHEET: Read the time on the clock on each Hour Scoot card and record answers below.

1	2	3
4	5	6
7	8	9
10	11	12

© Proud to be PRIMARY 2017