Name: _____

Mindful MATH 2nd
Measure. & Time – Lesson 8

DIRECTIONS: Add the minute hand on each clock to represent the time given.

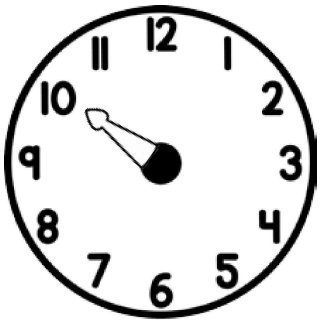 10:05	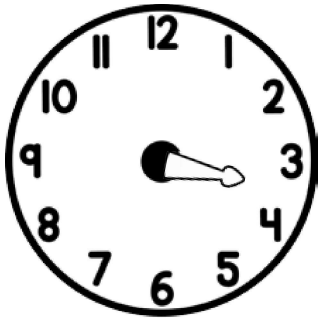 3:20	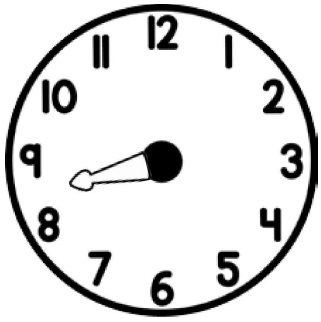 8:40
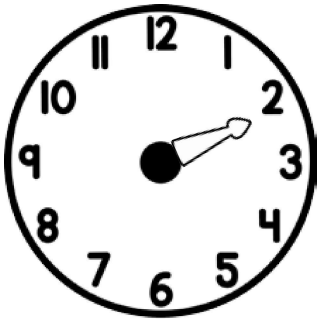 2:10	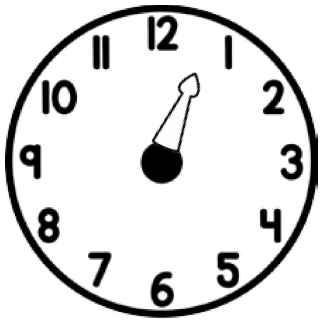 12:35	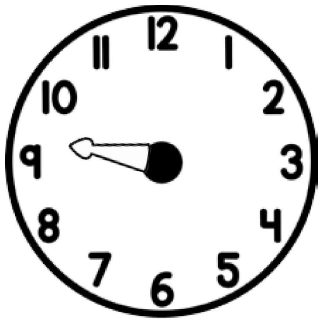 9:25
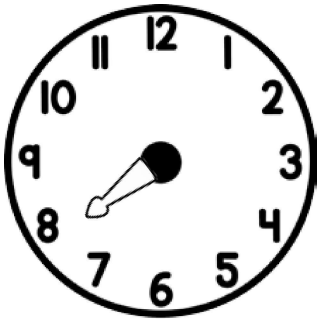 7:55	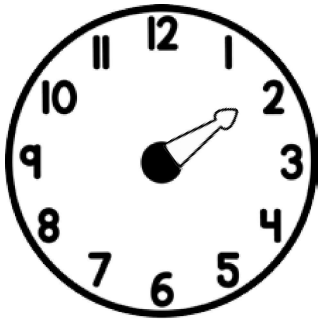 1:40	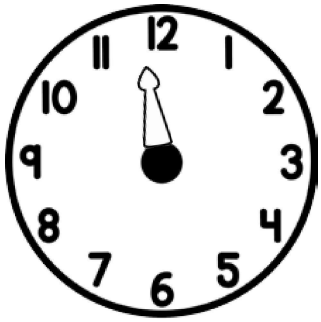 11:50
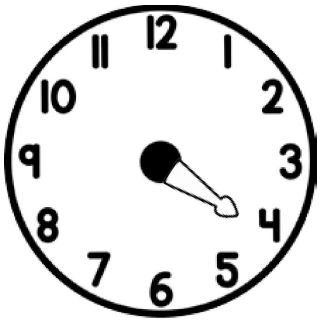 4:05	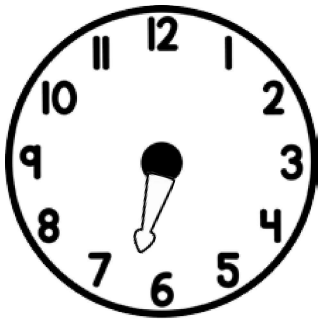 6:20	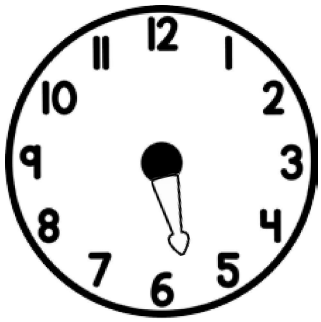 5:40

© Proud to be PRIMARY 2019

Name: _____

Mindful MATH 2nd
Measure. & Time – Lesson 8

DIRECTIONS: Add the hour and minute hand on each clock to represent the time given.

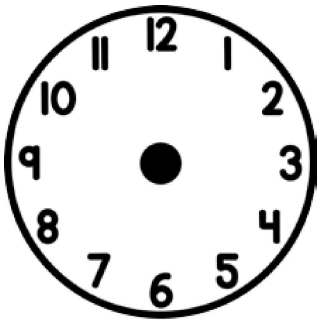 twelve fifty-five	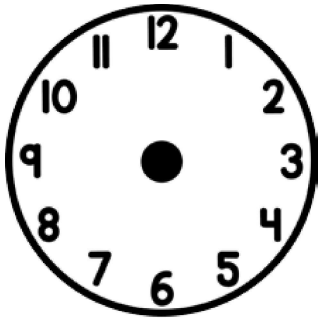 ten after eleven	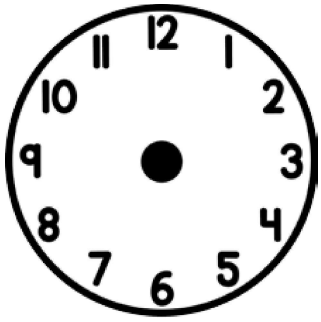 seven thirty-five
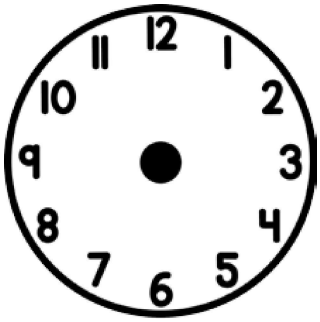 five after nine	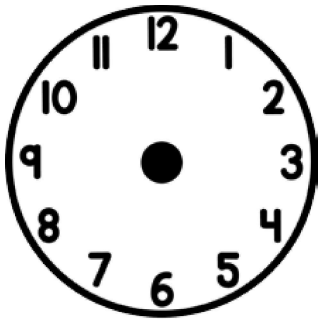 ten to three	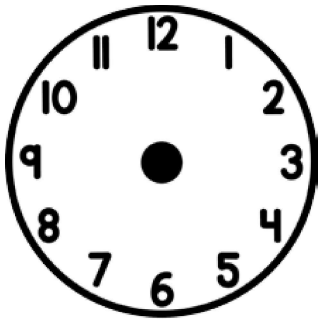 five twenty
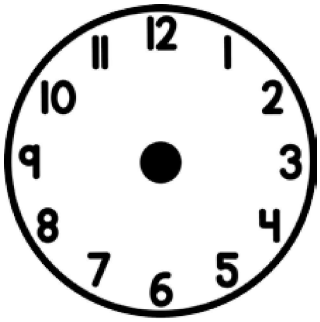 twelve forty	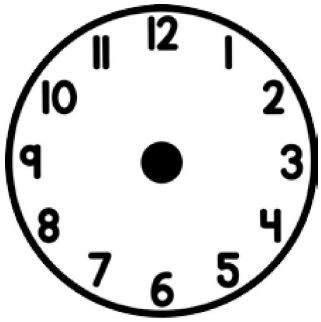 ten twenty-five	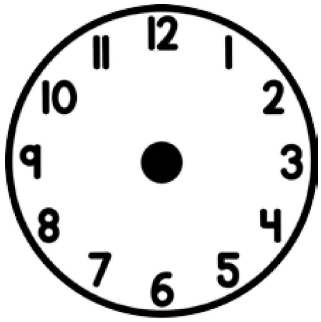 two fifty
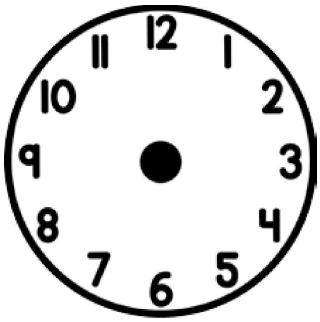 ten to six	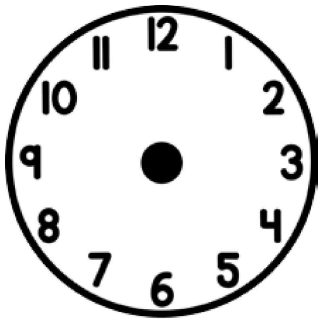 five to four	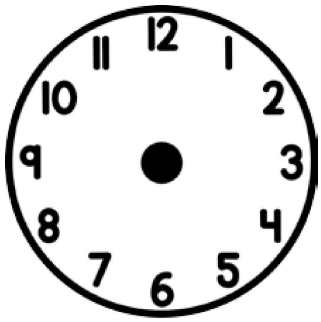 eight fifty

© Proud to be PRIMARY 2019

Name: _____

Mindful MATH 2nd
Measure. & Time – Lesson 8

DIRECTIONS: Add the hour and minute hand on each clock to represent the time given.

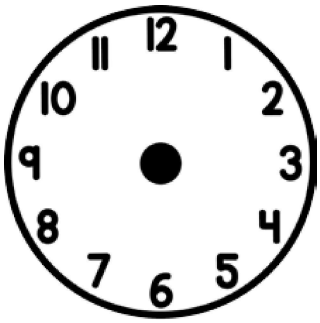 12:50	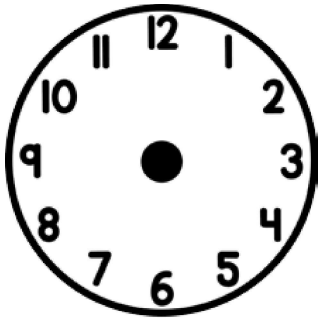 4:25	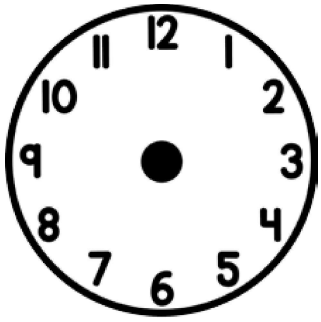 6:55
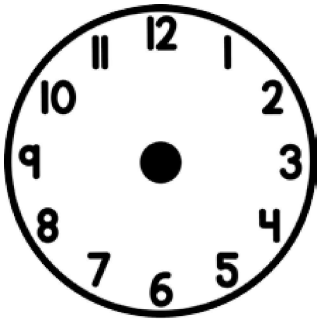 1:10	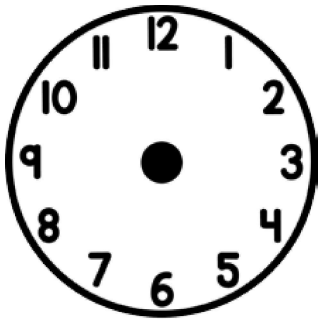 5:20	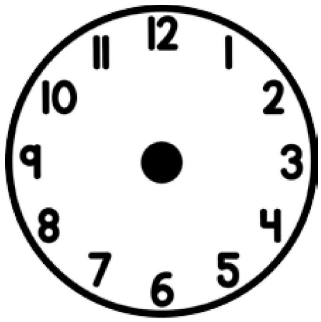 9:05
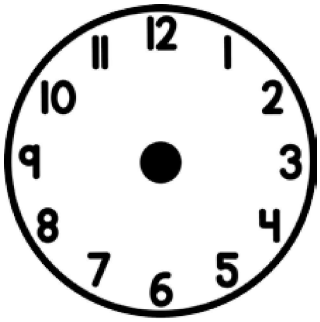 11:35	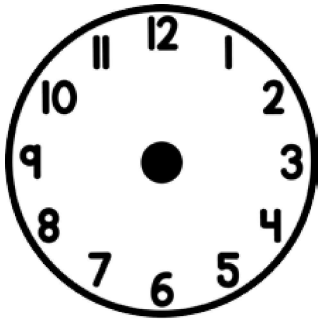 2:40	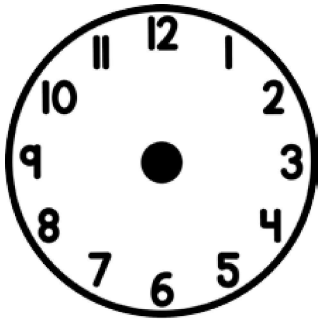 7:10
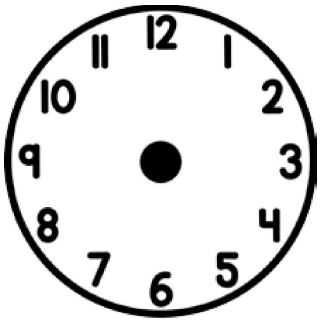 3:55	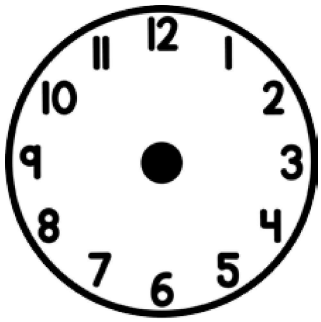 8:20	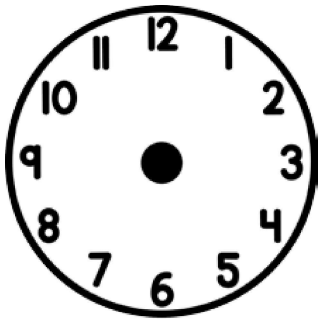 10:50

© Proud to be PRIMARY 2019

Name: _____

Mindful MATH 2nd
Measure. & Time – Lesson 8

DIRECTIONS: Write the time to the nearest five minutes shown on the analog clocks.

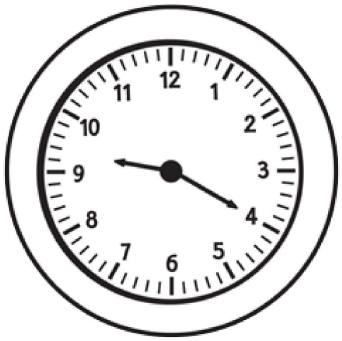
_____

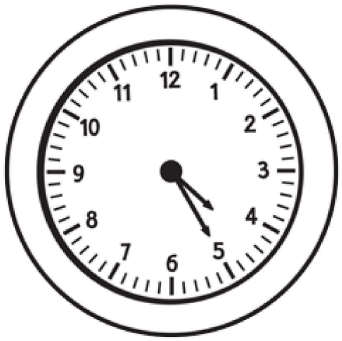
_____

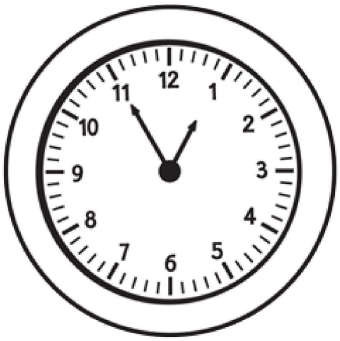
_____

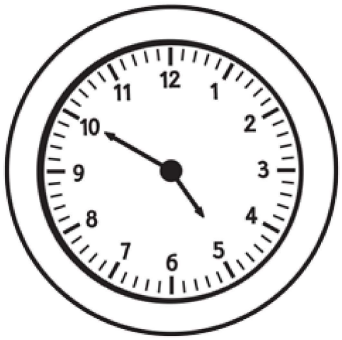
_____

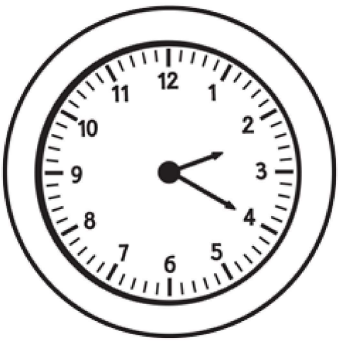
_____

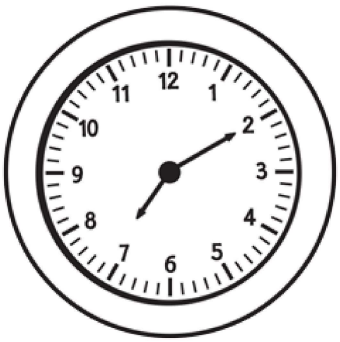
_____

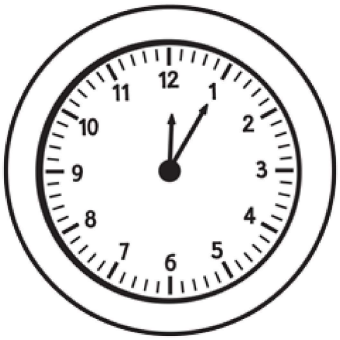
_____

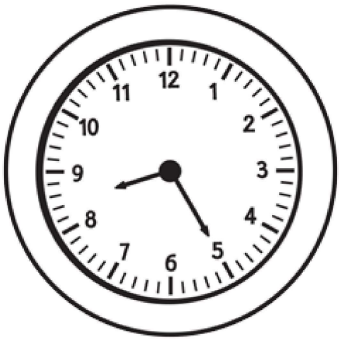
_____

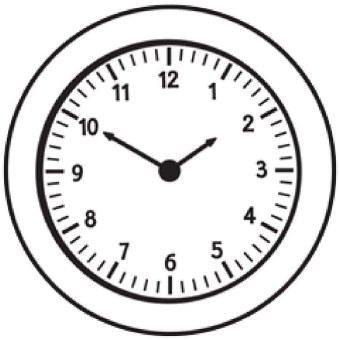
_____

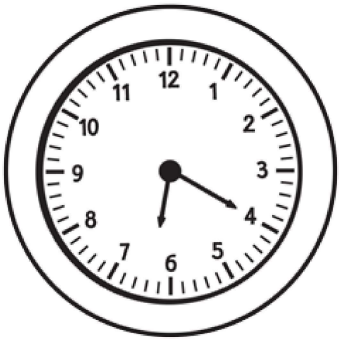
_____

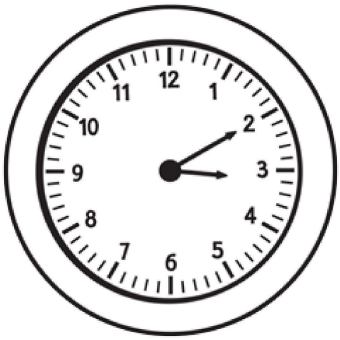
_____

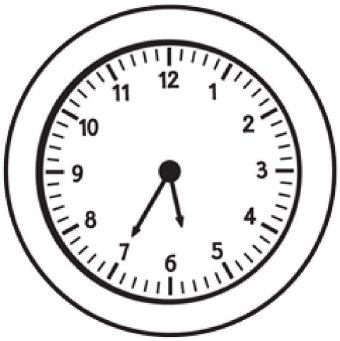
_____

© Proud to be PRIMARY 2019

Name: _____

Mindful MATH 2nd
Measure. & Time – Lesson 8

DIRECTIONS: Write the time to the nearest five minutes shown on the analog clocks.

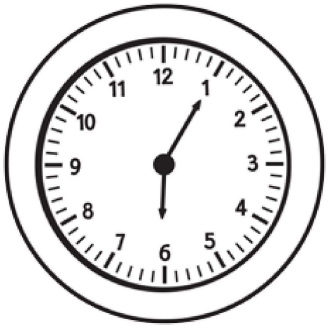
_____

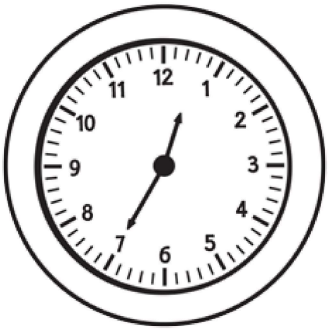
_____

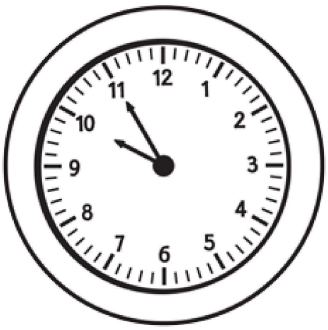
_____

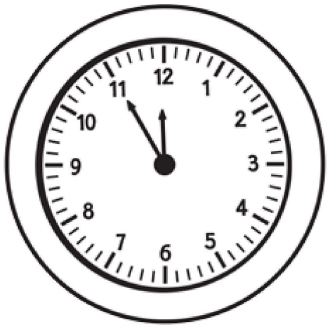
_____

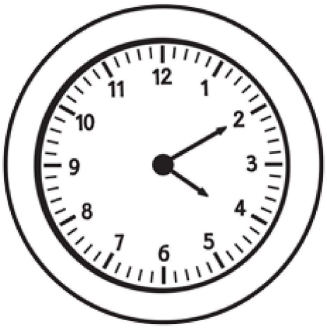
_____

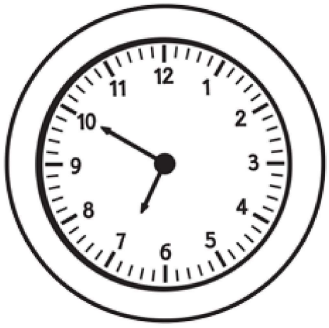
_____

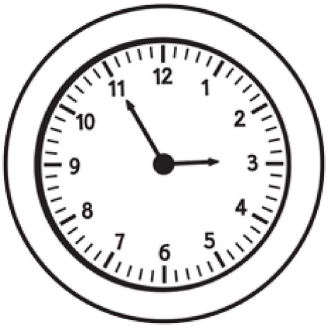
_____

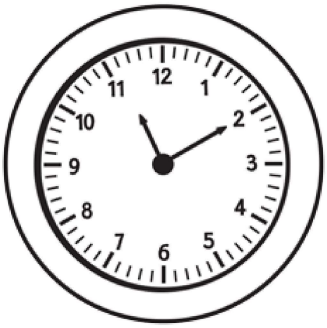
_____

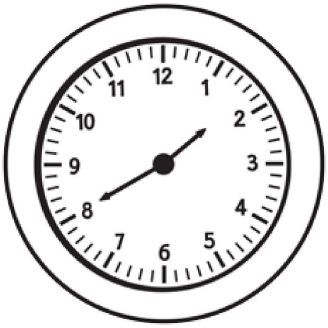
_____

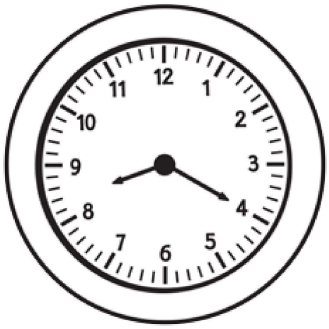
_____

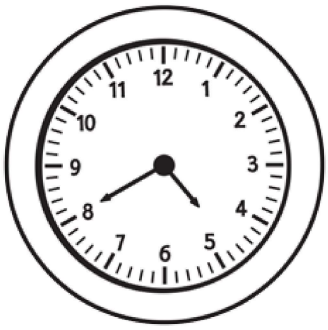
_____

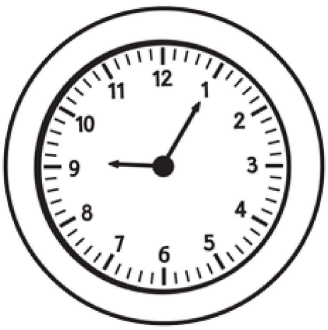
_____

© Proud to be PRIMARY 2019

Name: _____

Mindful MATH 2nd
Measure. & Time – Lesson 8

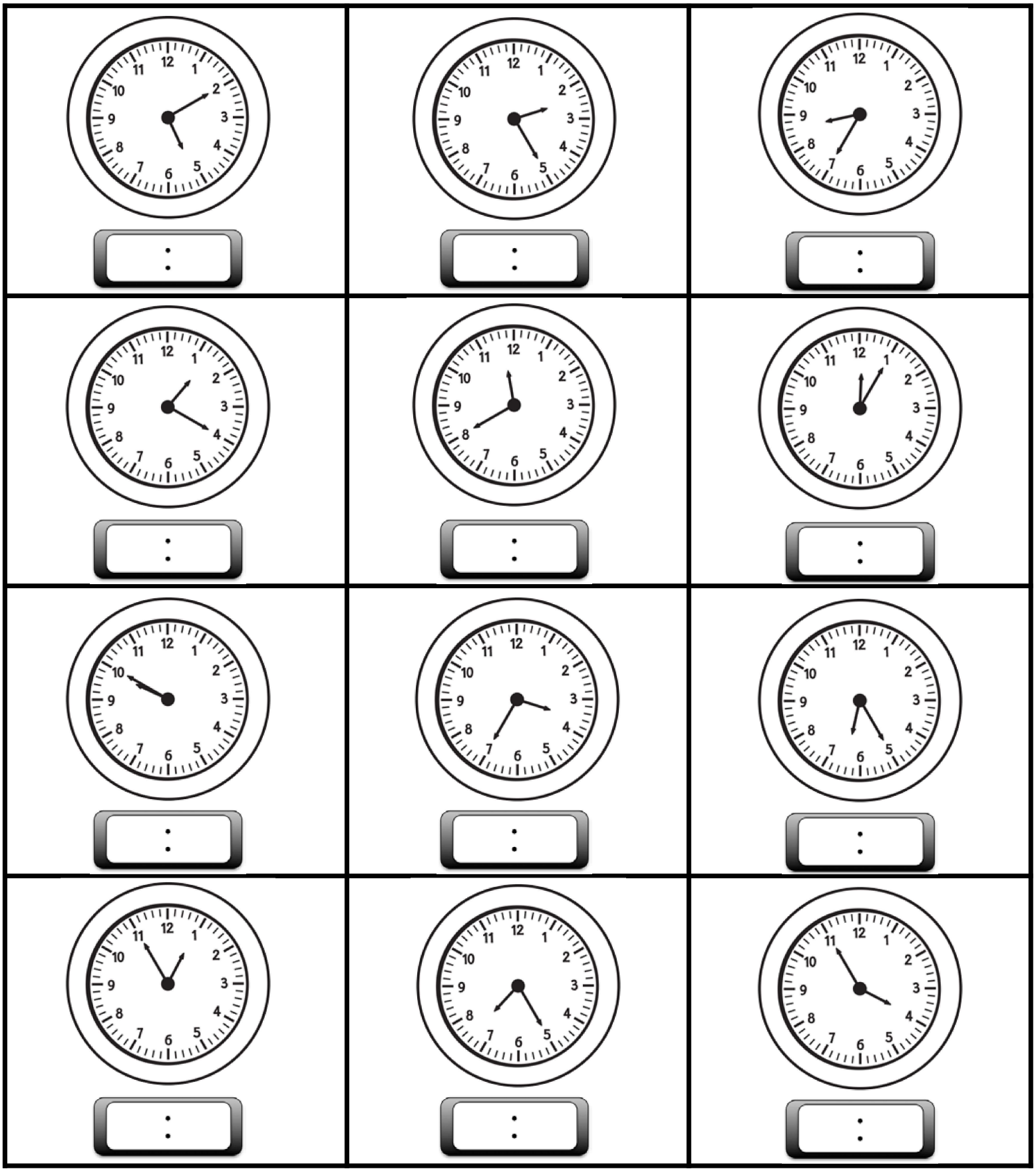

DIRECTIONS: Write the time on the digital clock to match the analog clock.

© Proud to be PRIMARY 2019