© Proud to be PRIMARY 2019

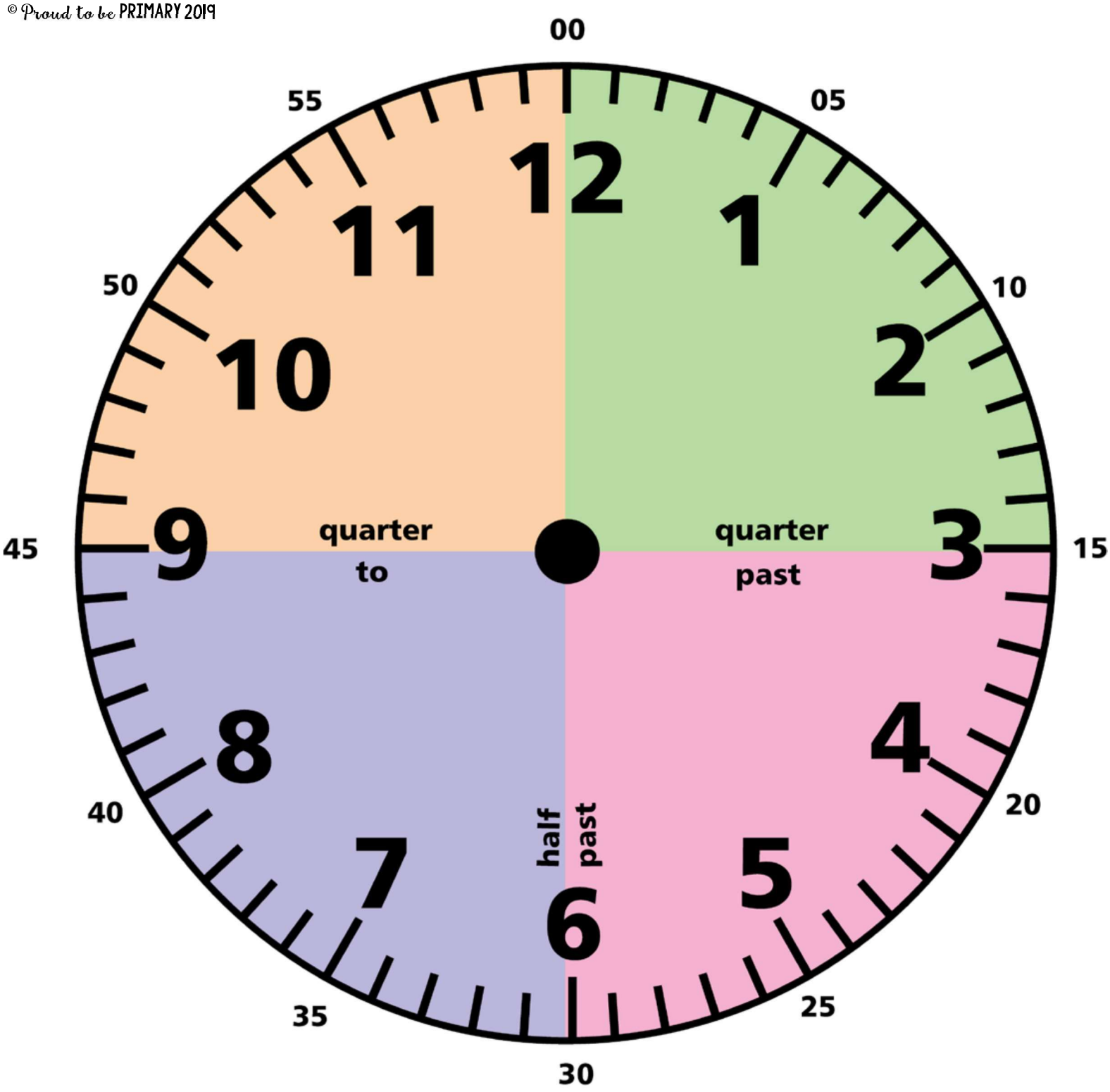

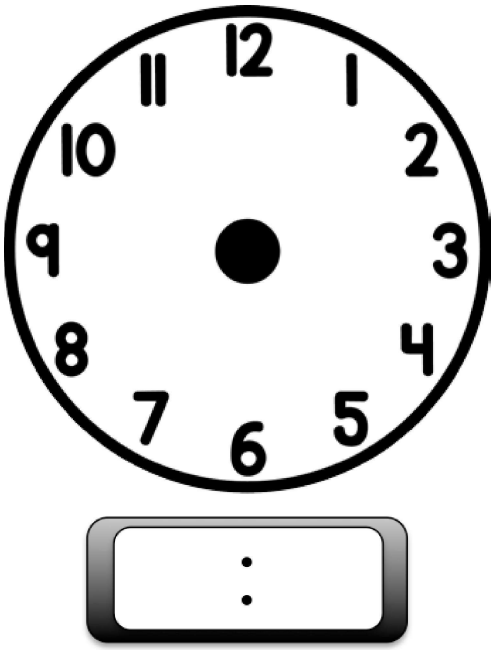

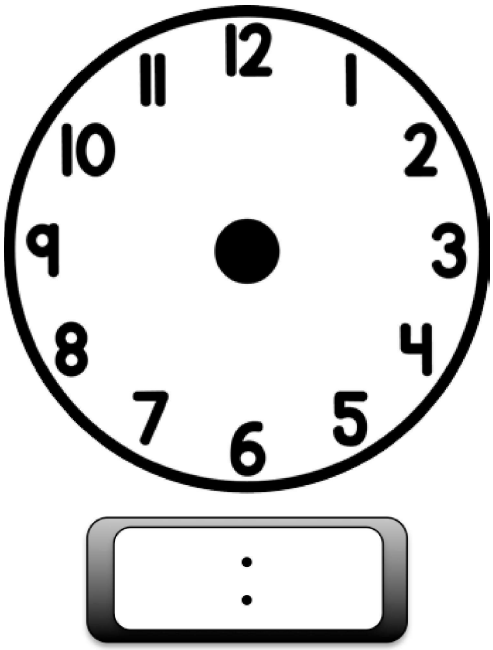

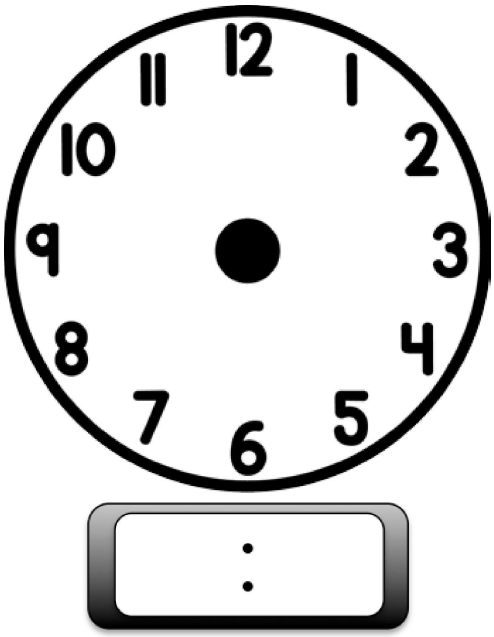

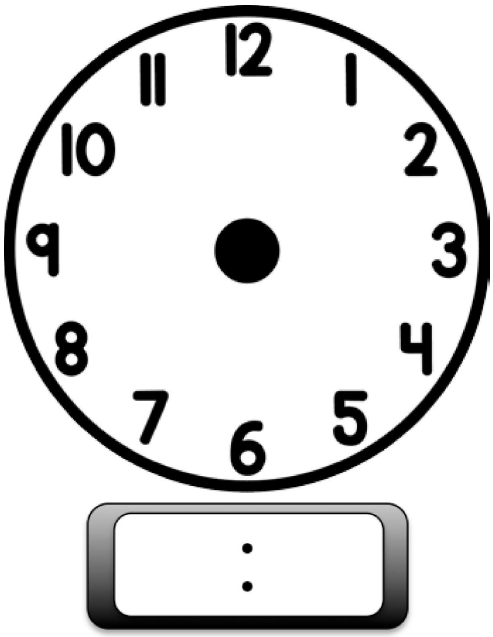

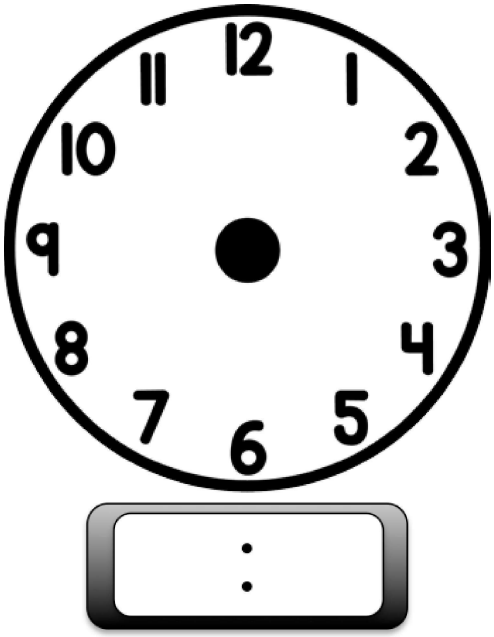

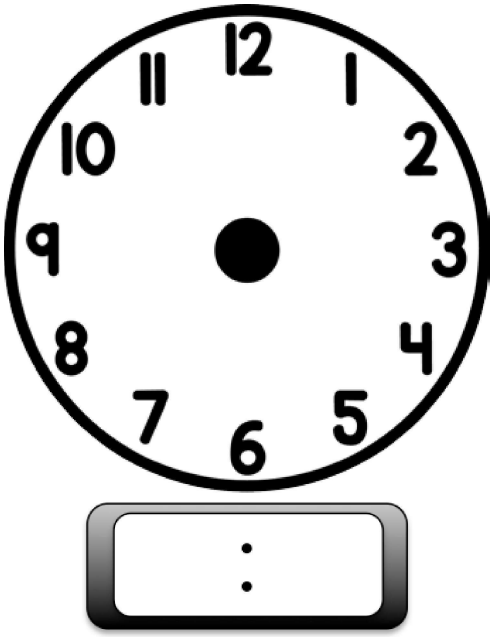

Mindful **MATH** Measurement & Time - **Large Demo Clock for Lesson #7**

(Enlarge to poster size in your printer settings)

*Mindful* **MATH** *Measurement & Time* - **Clock templates for Lesson #7 & 8 (laminate, write, & wipe)**

© Proud to be PRIMARY 2019

# Name: _____

**Mindful MATH 2nd**
**Measurement – Lesson 7**

**DIRECTIONS:** Color all the clocks showing and times that read quarter past the hour RED. Color all the clocks showing and times that read quarter to the hour BLUE.

| | | | | |
|---|---|---|---|---|
| 4:15 | 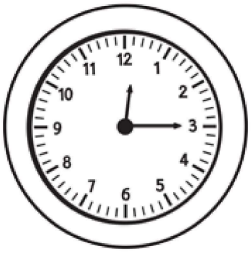 | 8:45 | 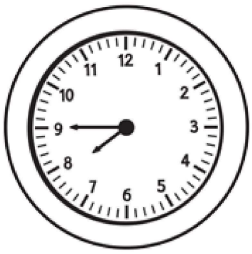 | 11:15 |
| 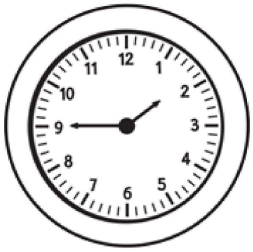 | 12:15 | 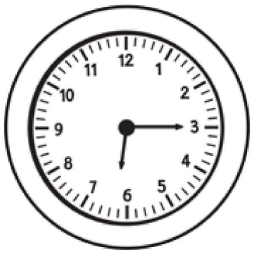 | 9:45 | 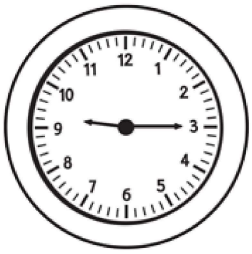 |
| 11:45 | 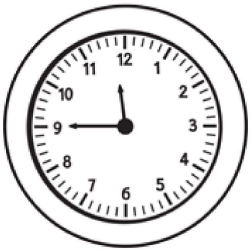 | 7:15 | 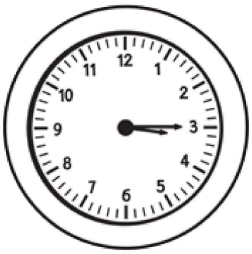 | 6:15 |
| 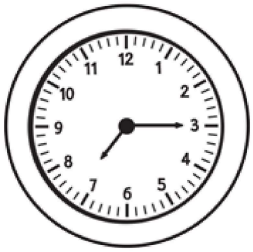 | 3:45 | 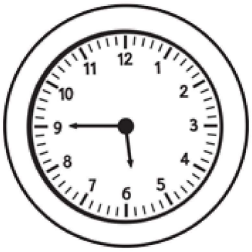 | 10:45 | 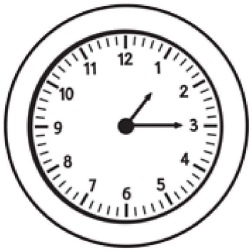 |
| 1:15 | 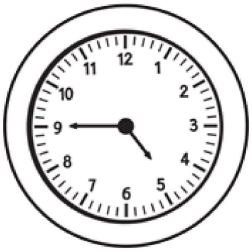 | 2:45 | 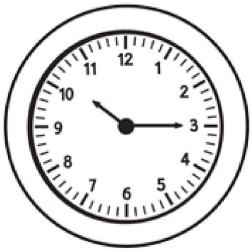 | 9:15 |
| 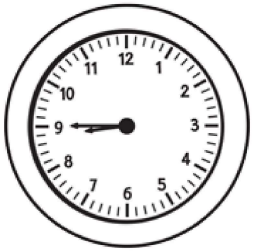 | 10:15 | 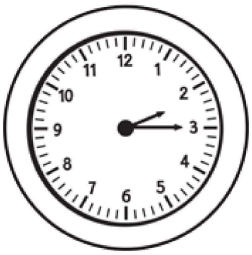 | 6:45 | 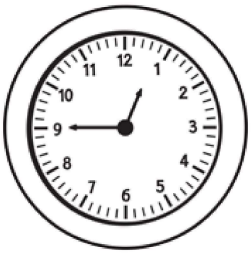 |

© Proud to be PRIMARY 2019

# Name: _____

**Mindful MATH 2nd**
**Measure. & Time – Lesson 7**

**DIRECTIONS:** Add the missing hand on each clock to represent the time given.

| | | |
|---|---|---|
| 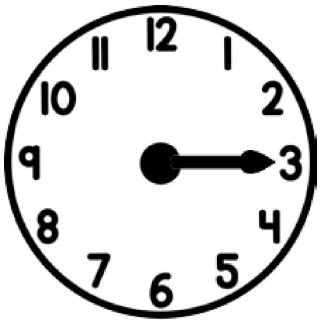 10:15 | 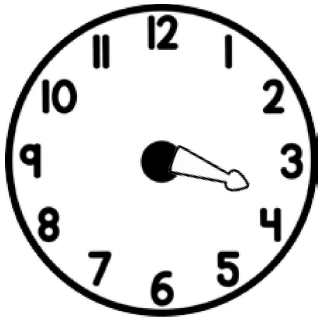 3:45 | 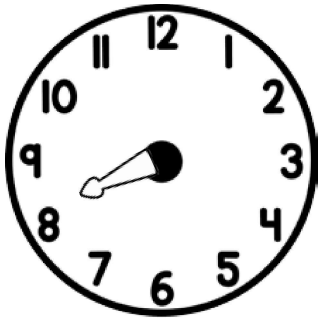 8:15 |
| 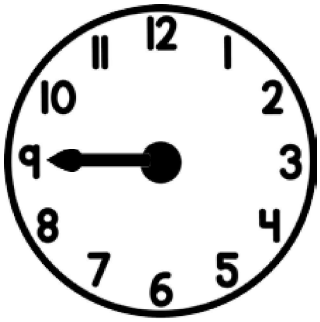 2:45 | 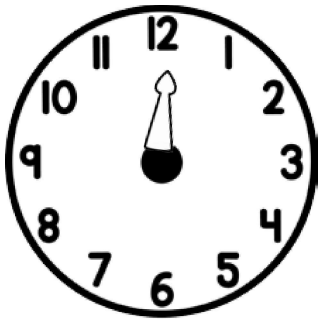 12:15 | 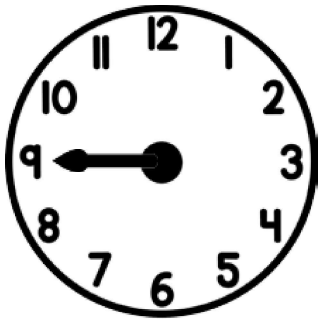 9:45 |
| 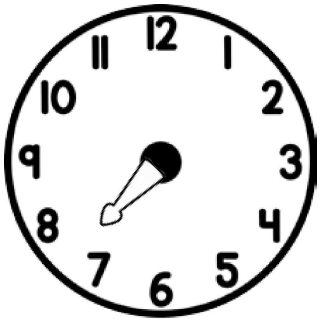 7:15 | 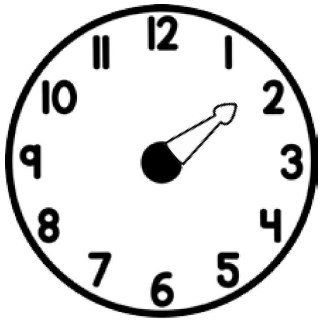 1:45 | 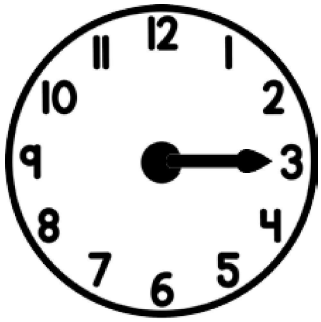 11:15 |
| 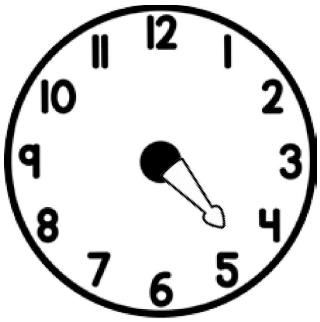 4:45 | 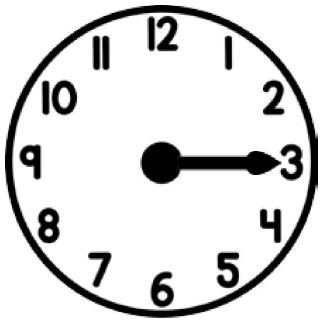 6:15 | 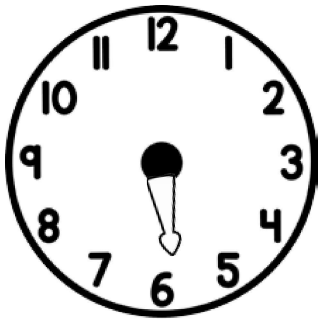 5:45 |

© Proud to be PRIMARY 2019

# Name: _____

**Mindful MATH 2nd**
**Measure. & Time – Lesson 7**

**DIRECTIONS:** Add the hour and minute hand on each clock to represent the time given.

| | | |
|---|---|---|
| 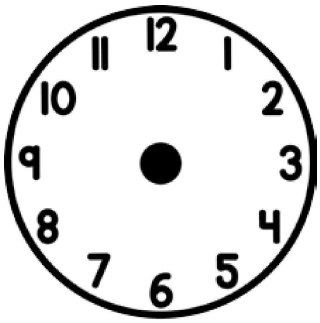 12:45 | 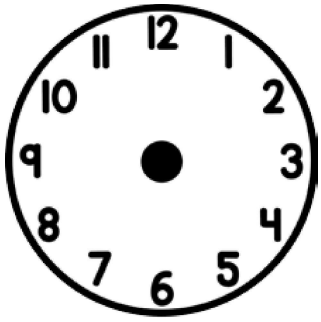 11:15 | 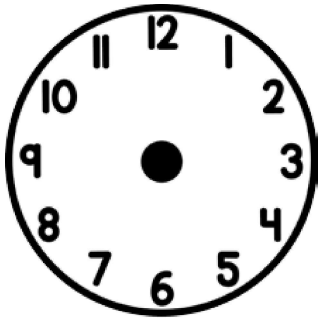 7:45 |
| 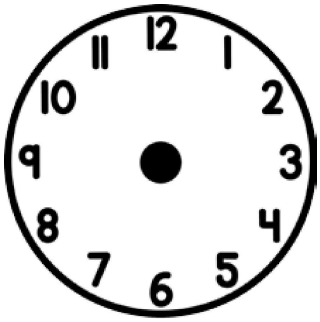 9:15 | 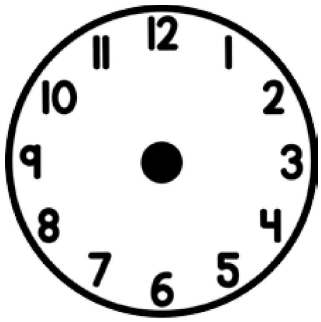 3:45 | 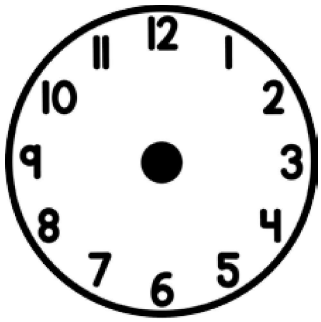 5:15 |
| 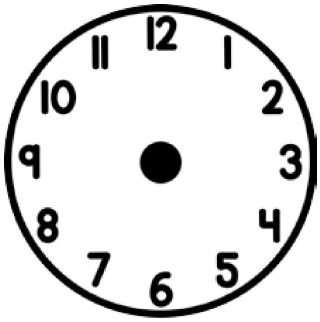 12:45 | 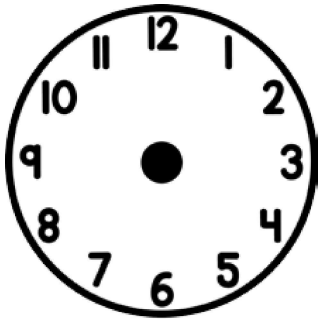 10:15 | 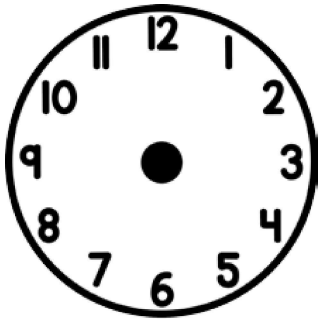 2:45 |
| 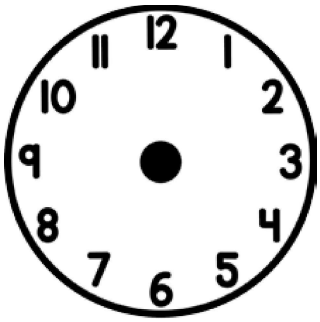 6:15 | 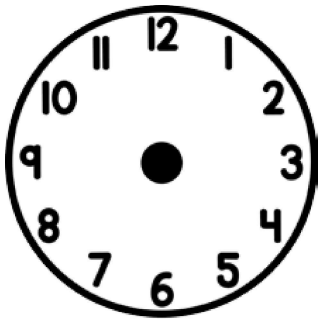 4:45 | 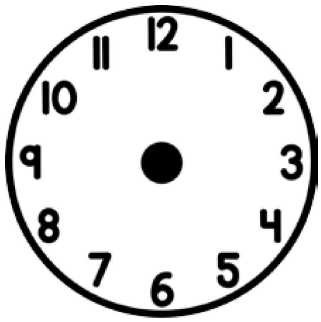 8:15 |

© Proud to be PRIMARY 2019

# Name: _____

**Mindful MATH 2nd**
**Measure. & Time – Lesson 7**

**DIRECTIONS:** Write the quarter past the hour time given the analog clocks.

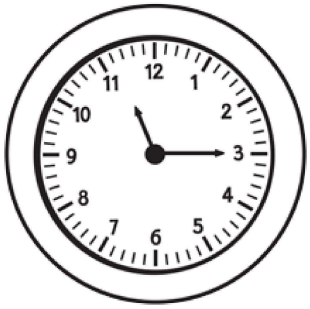
_____

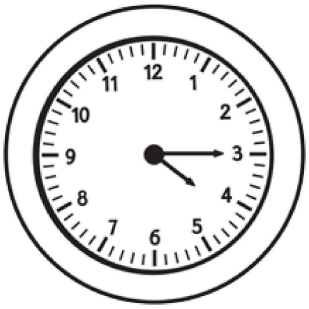
_____

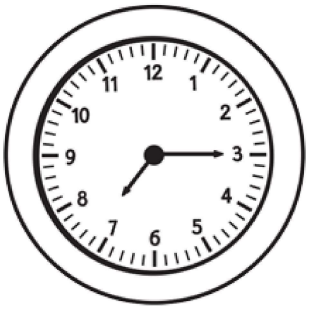
_____

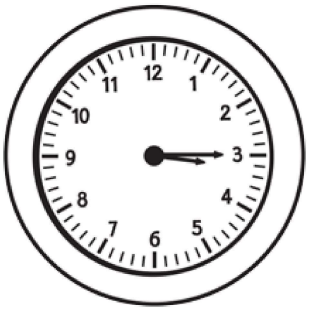
_____

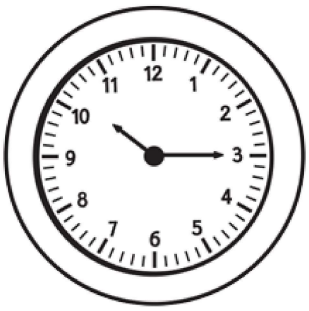
_____

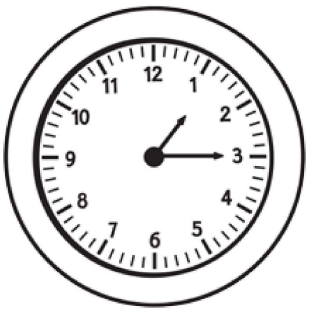
_____

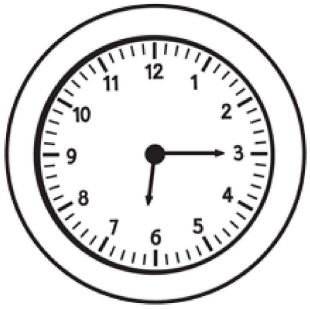
_____

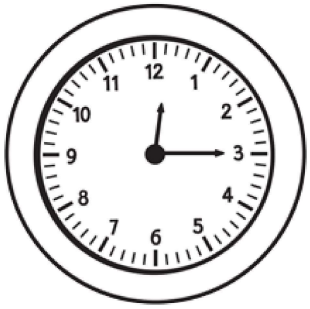
_____

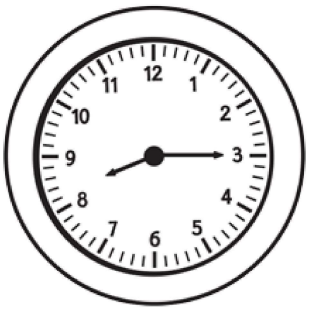
_____

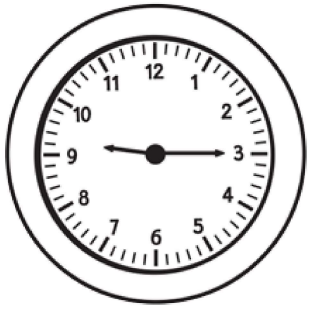
_____

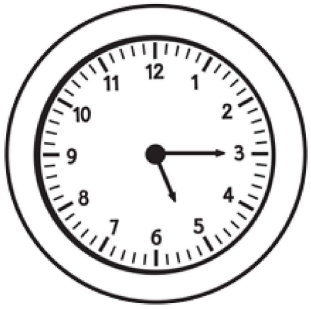
_____

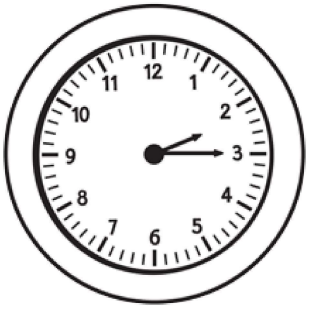
_____

© Proud to be PRIMARY 2019

# Name: _____

**Mindful MATH 2nd**
**Measure. & Time – Lesson 7**

**DIRECTIONS:** Write the quarter to the hour time given the analog clocks.

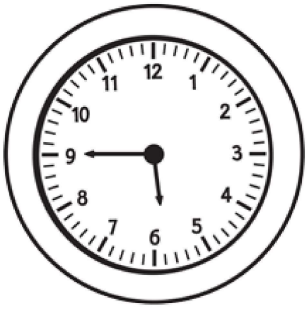
_____

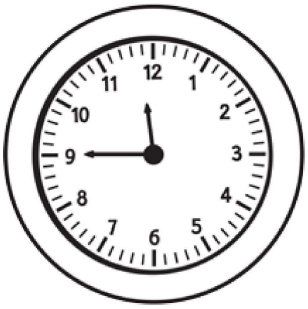
_____

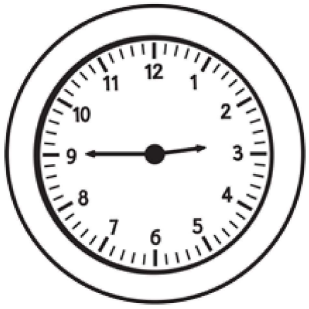
_____

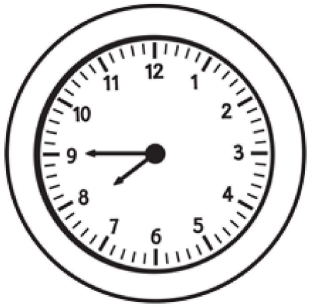
_____

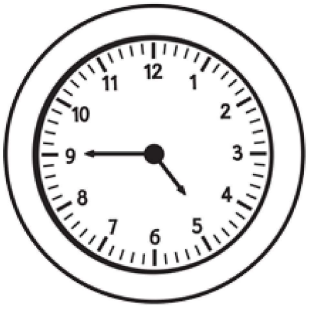
_____

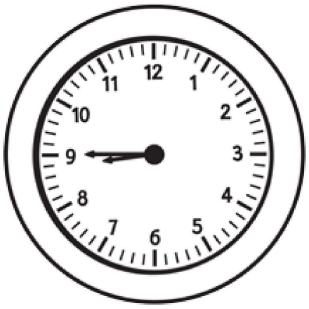
_____

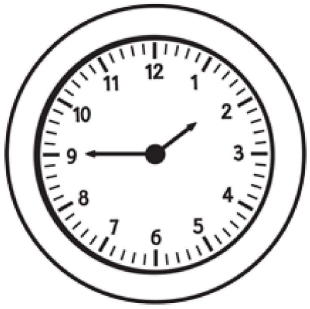
_____

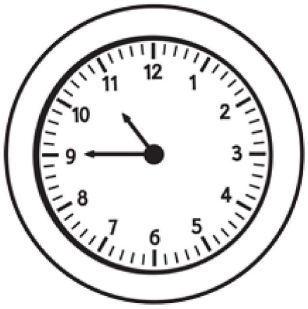
_____

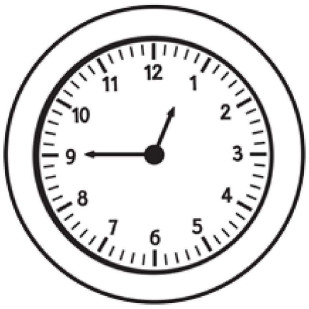
_____

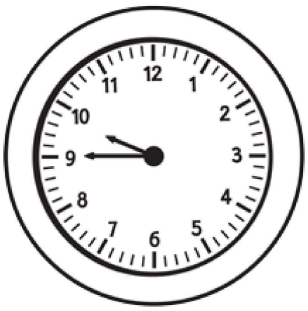
_____

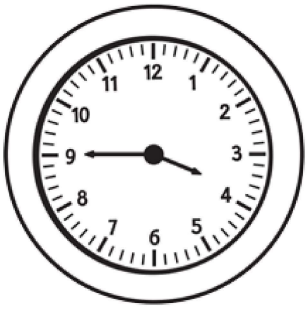
_____

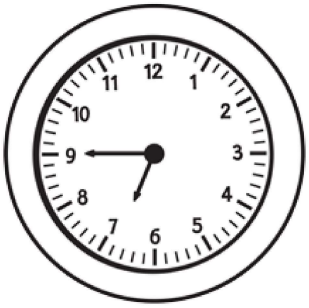
_____

© Proud to be PRIMARY 2019

# Name: _____

**Mindful MATH 2nd**
**Measure. & Time – Lesson 7**

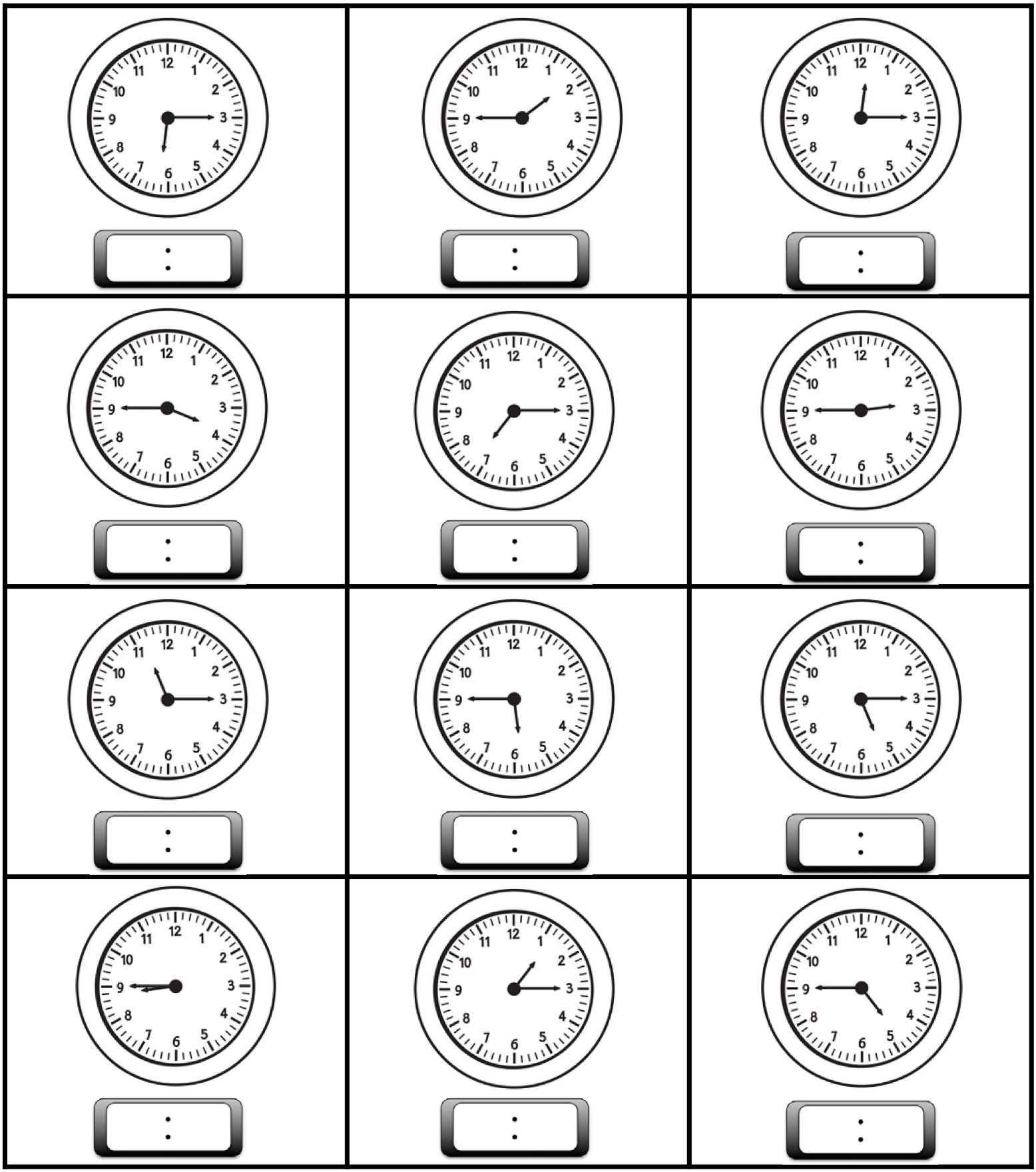

**DIRECTIONS:** Write the time on the digital clock to match the analog clock.

© Proud to be PRIMARY 2019

# Name: _____

**Mindful MATH 2nd**
**Measure. & Time – Lesson 7**

**DIRECTIONS:** Draw the hands on the clock to represent the digital time.

| | | |
|---|---|---|
| 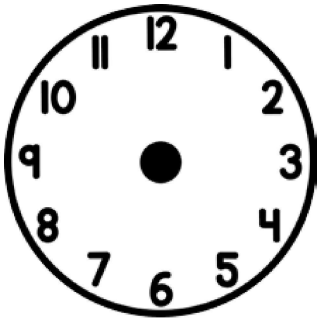 12:15 | 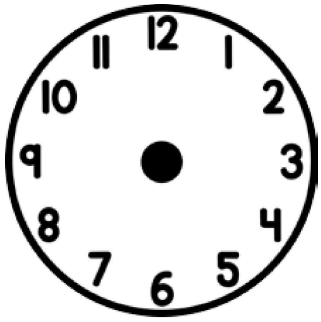 8:45 | 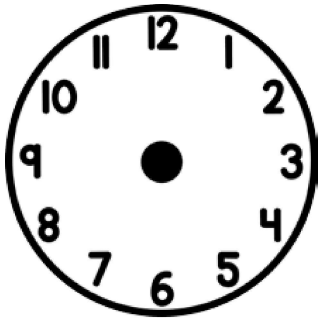 6:15 |
| 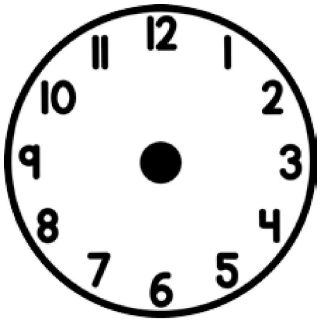 7:45 | 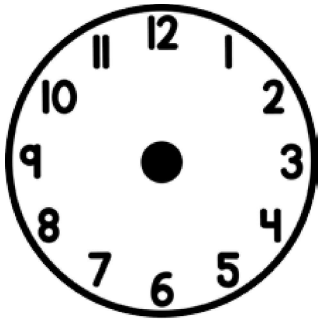 9:15 | 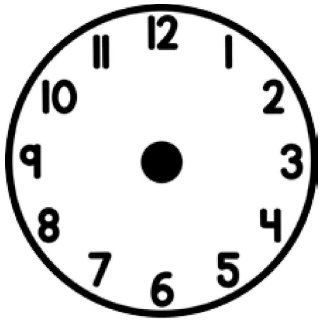 11:45 |
| 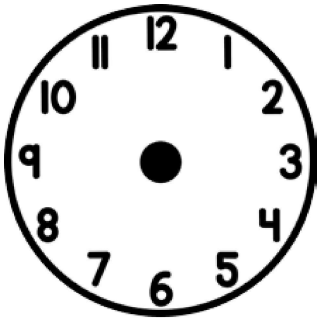 5:15 | 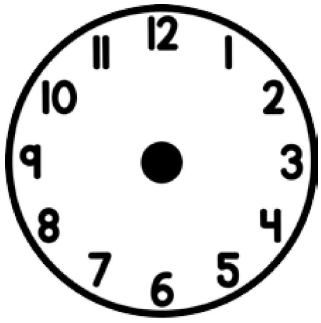 3:45 | 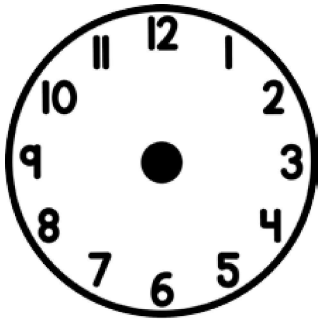 2:15 |
| 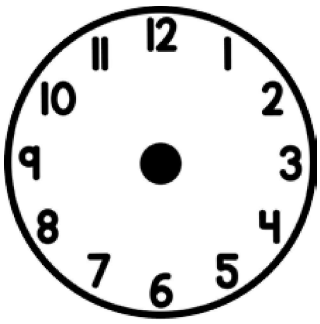 12:45 | 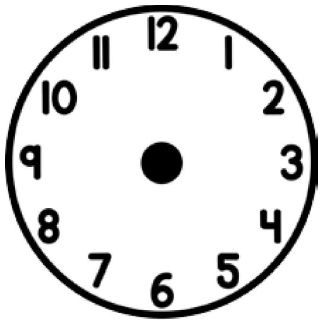 6:45 | 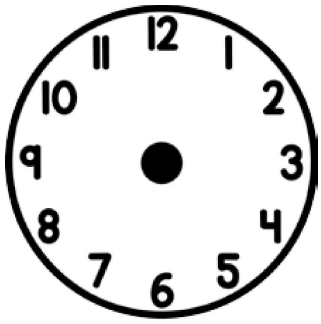 1:15 |

© Proud to be PRIMARY 2019

# Name: _____

**Mindful MATH 2nd**
**Measure. & Time – Lesson 7**

**DIRECTIONS:** Cut and paste the clocks and time under the correct heading.

| Quarter Past the Hour | Quarter to the Hour |
|---|---|
| | |

| | | | | |
|---|---|---|---|---|
| two fifteen | 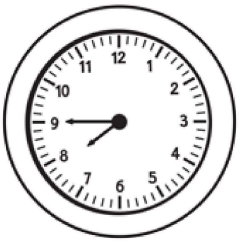 | quarter to 5 | 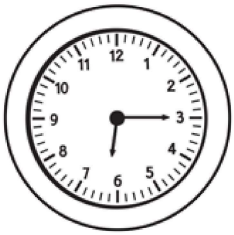 | 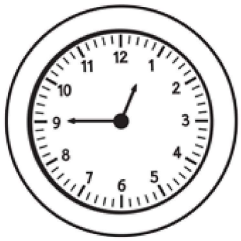 |
| 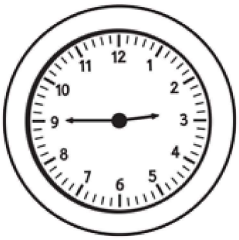 | 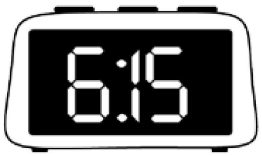 | 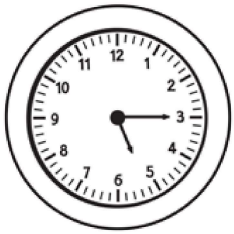 | quarter after 7 | 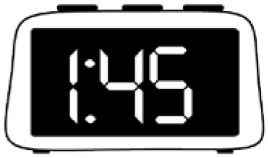 |
| 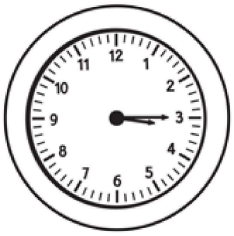 | 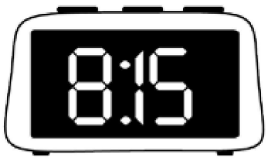 | 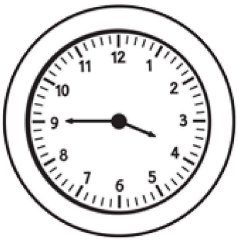 | 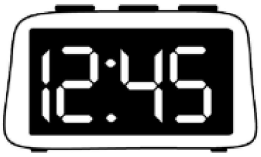 | 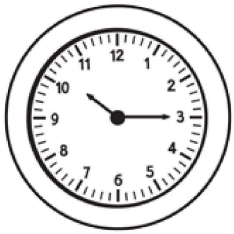 |

© Proud to be PRIMARY 2019