2D Shapes
Mini Book

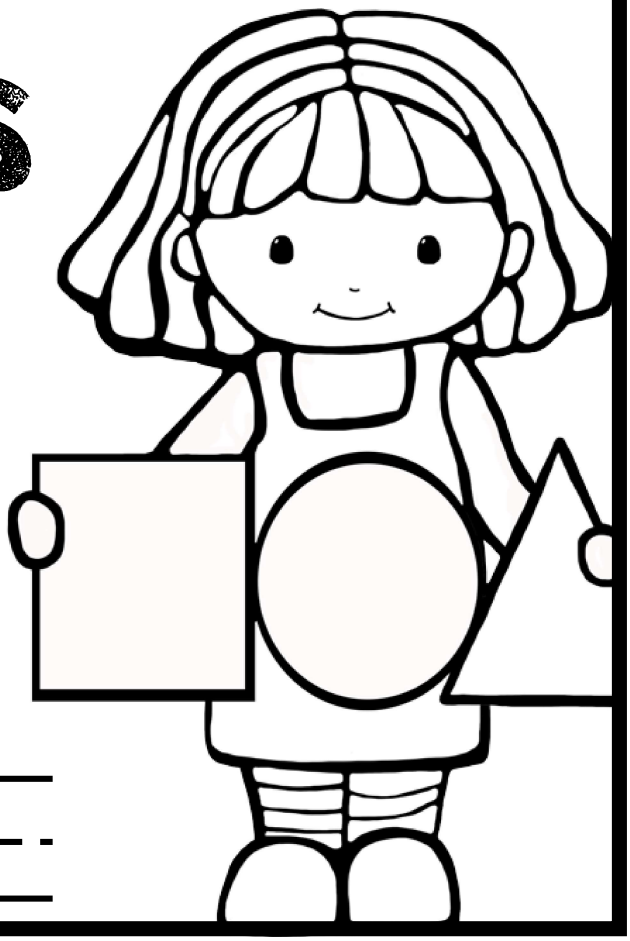

Name: - - - - - - - - - - - - - -

2D Shapes
Mini Book

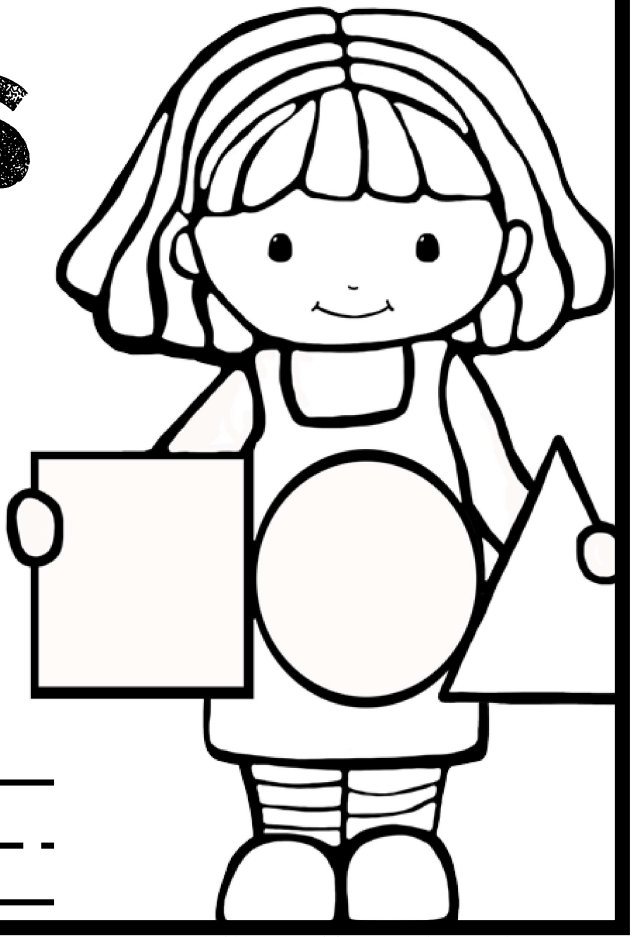

Name: - - - - - - - - - - - - - -

© Proud to be PRIMARY 2016

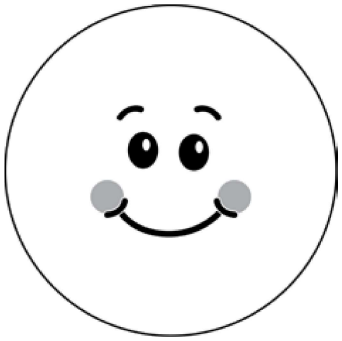

Write: circle

Trace:

Draw:

A _____ is _____.

A _____ has _____ corners.

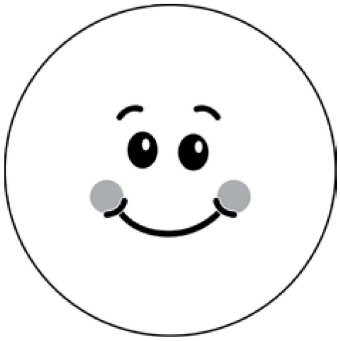

Write: circle

Trace:

Draw:

A _____ is _____.

A _____ has _____ corners.

© Proud to be PRIMARY 2016

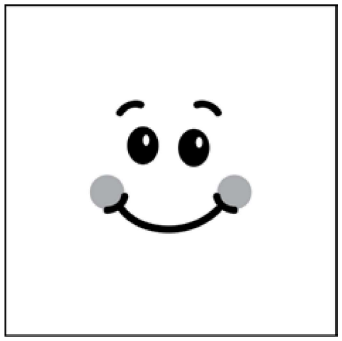

Write: square

Trace:

Draw:

A _____ has _____ corners.

A _____ has _____ equal sides.

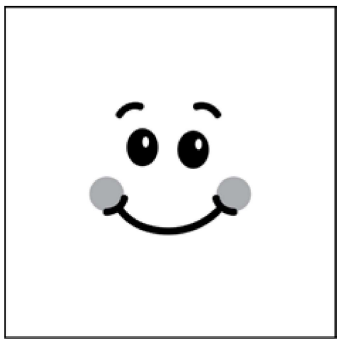

Write: square

Trace:

Draw:

A _____ has _____ corners.

A _____ has _____ equal sides.

© Proud to be PRIMARY 2016

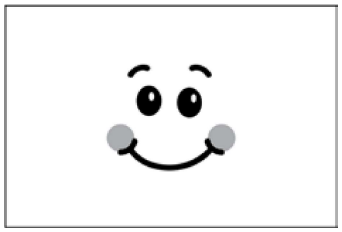

Write: rectangle

Trace:

Draw:

A _____ has _____ corners.

A _____ has _____ sides.

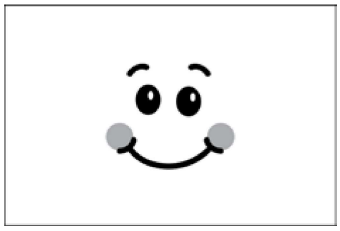

Write: rectangle

Trace:

Draw:

A _____ has _____ corners.

A _____ has _____ sides.

© Proud to be PRIMARY 2016

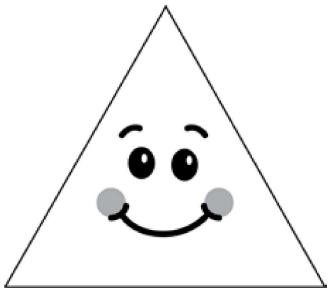

Write: triangle

Trace:

Draw:

A _____ has _____ corners.

A _____ has _____ sides.

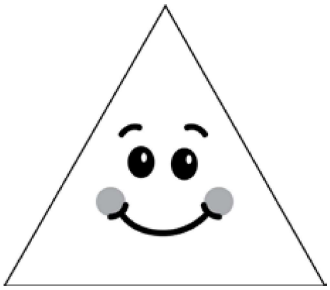

Write: triangle

Trace:

Draw:

A _____ has _____ corners.

A _____ has _____ sides.

© Proud to be PRIMARY 2016

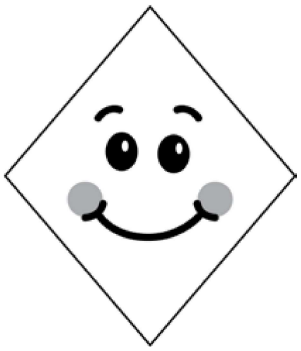

Write: rhombus

Trace:

Draw:

A _____ has _____ equal sides.

A _____ has _____ corners.

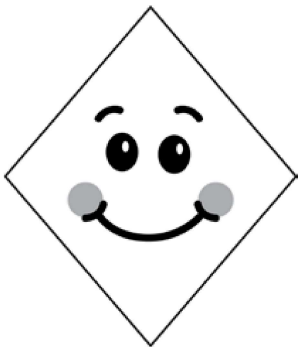

Write: rhombus

Trace:

Draw:

A _____ has _____ equal sides.

A _____ has _____ corners.

© Proud to be PRIMARY 2016

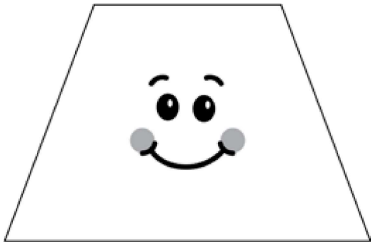

Write: trapezoid

Trace:

Draw:

A _____ has _____ sides that are the same length.

A _____ has _____ corners.

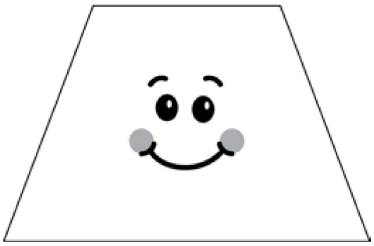

Write: trapezoid

Trace:

Draw:

A _____ has _____ sides that are the same length.

A _____ has _____ corners.

© Proud to be PRIMARY 2016

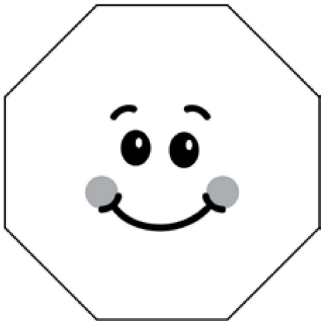

Write: octagon

Trace:

Draw:

A _____ has _____ corners.

A _____ has _____ sides.

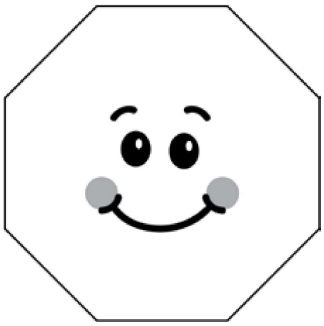

Write: octagon

Trace:

Draw:

A _____ has _____ corners.

A _____ has _____ sides.

© Proud to be PRIMARY 2016

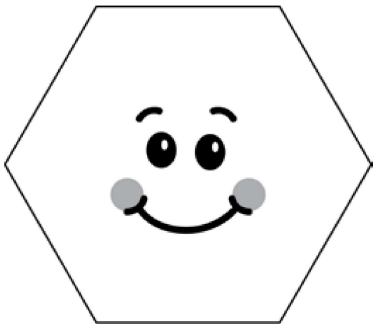

Write: hexagon

Trace:

Draw:

A _____ has _____ corners.

A _____ has _____ sides.

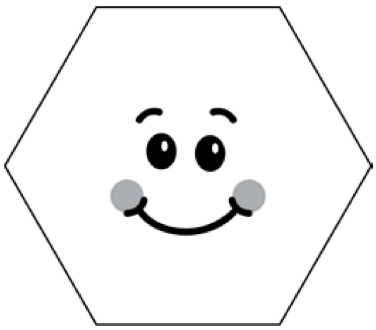

Write: hexagon

Trace:

Draw:

A _____ has _____ corners.

A _____ has _____ sides.

© Proud to be PRIMARY 2016

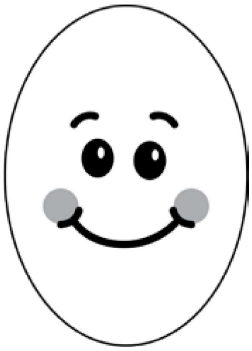

Write: oval

Trace:

Draw:

A _____ is _____.

A _____ has _____ corners.

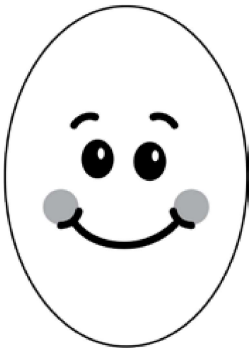

Write: oval

Trace:

Draw:

A _____ is _____.

A _____ has _____ corners.

© Proud to be PRIMARY 2016

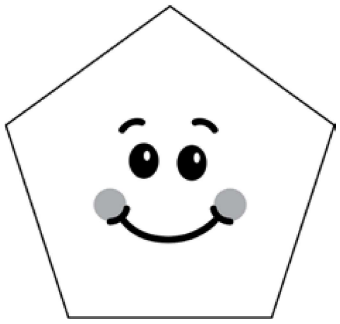

Write: pentagon

Trace:

Draw:

A _____ has _____ corners.

A _____ has _____ sides.

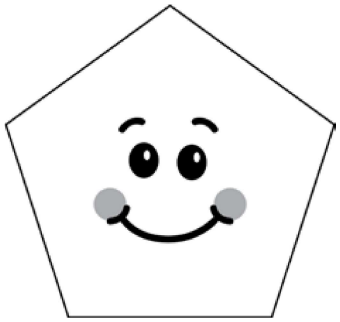

Write: pentagon

Trace:

Draw:

A _____ has _____ corners.

A _____ has _____ sides.

© Proud to be PRIMARY 2016

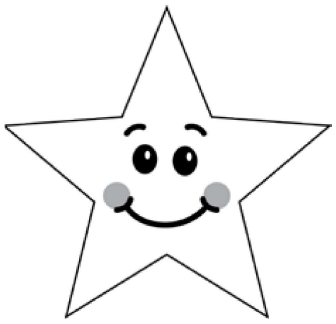

Write: star

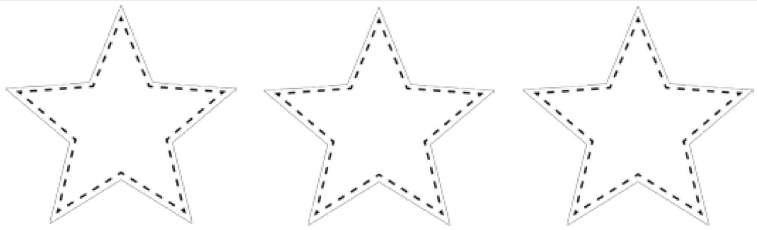

Trace:

Draw:

A _____ has _____ corners.

A _____ has _____ sides.

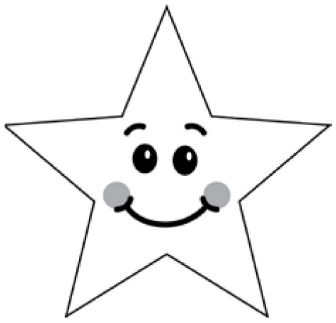

Write: star

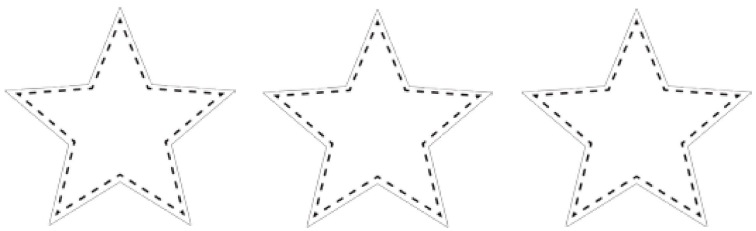

Trace:

Draw:

A _____ has _____ corners.

A _____ has _____ sides.

© Proud to be PRIMARY 2016