3D Shapes

Mini Book

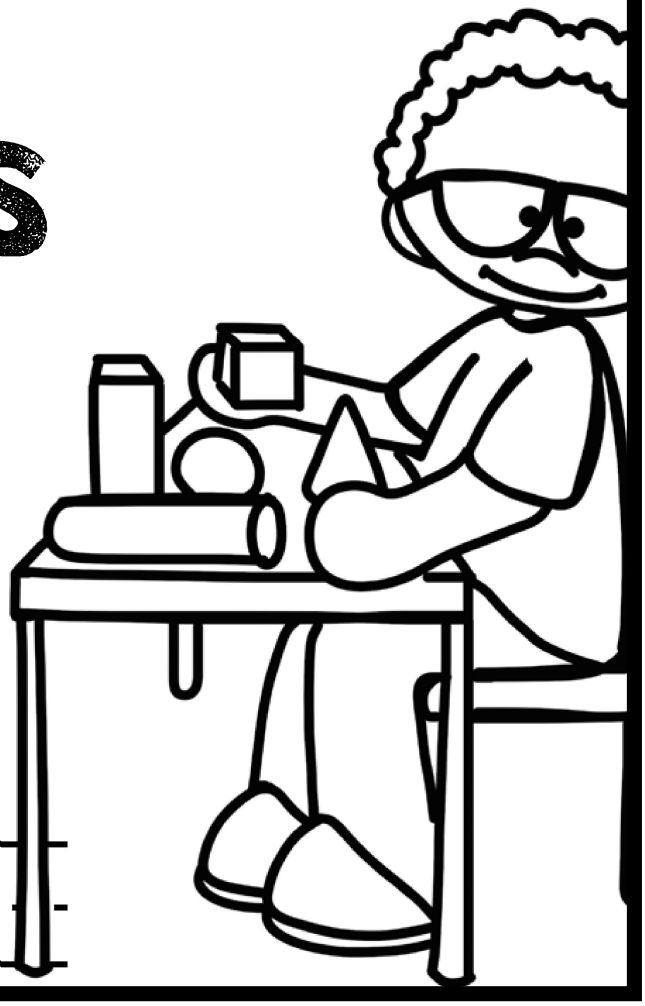

Name: _____

3D Shapes

Mini Book

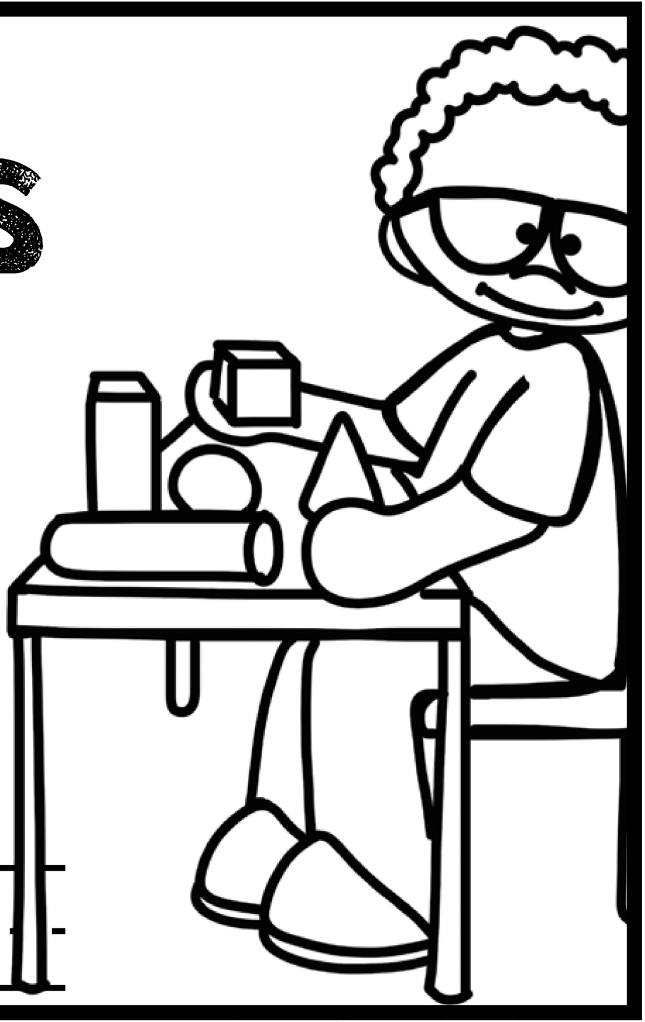

Name: _____

© Proud to be PRIMARY 2016

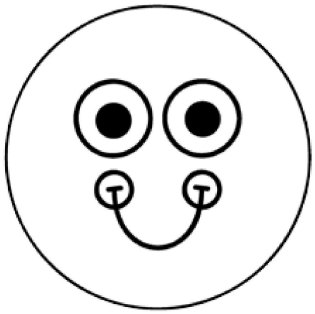

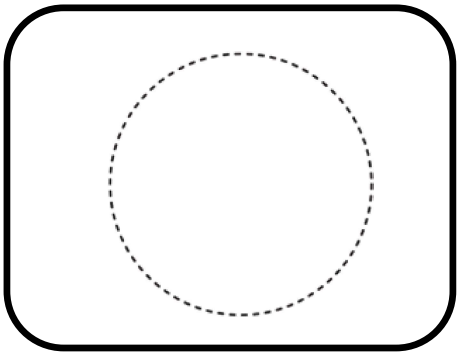

Write: sphere

V: ____ E: ____ F: ____

Trace:

Draw:

A _____ looks like _____

_____.

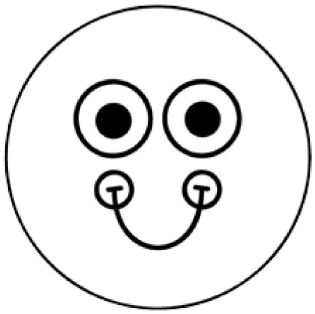

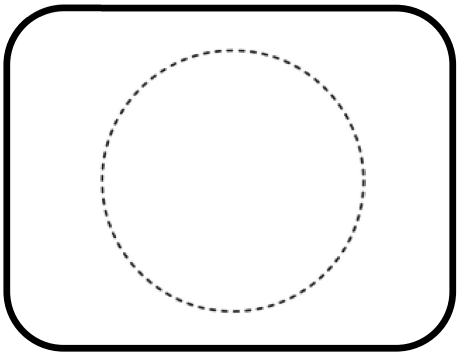

Write: sphere

V: ____ E: ____ F: ____

Trace:

Draw:

A _____ looks like _____

_____.

© Proud to be PRIMARY 2016

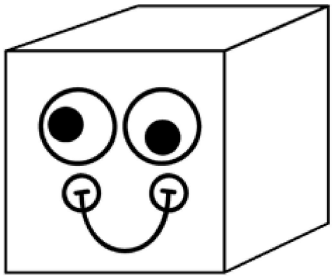

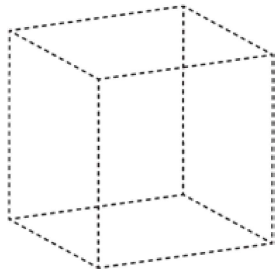

Write: cube

V: ____ E: ____ F: ____

Trace:

Draw:

A _____ looks like _____

_____.

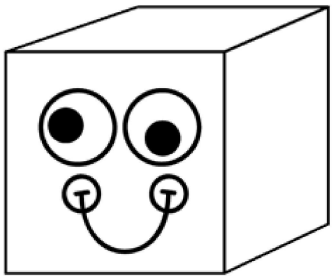

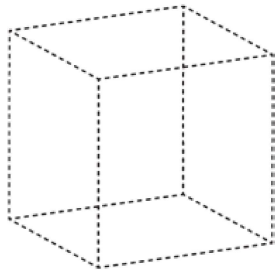

Write: cube

V: ____ E: ____ F: ____

Trace:

Draw:

A _____ looks like _____

_____.

© Proud to be PRIMARY 2016

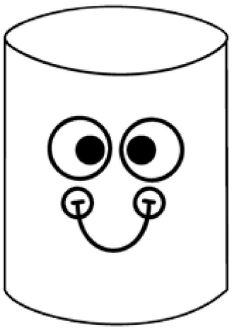

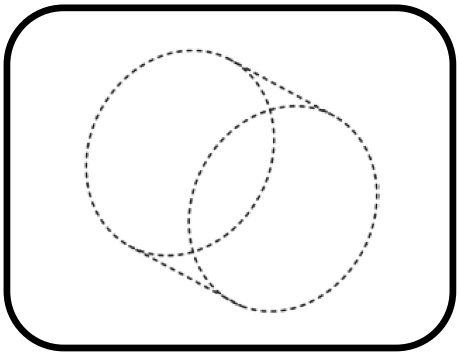

Write: cylinder

V: ____ E: ____ F: ____

Trace:

Draw:

A _____ looks like _____

_____.

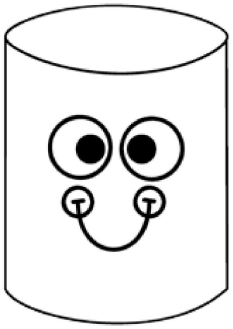

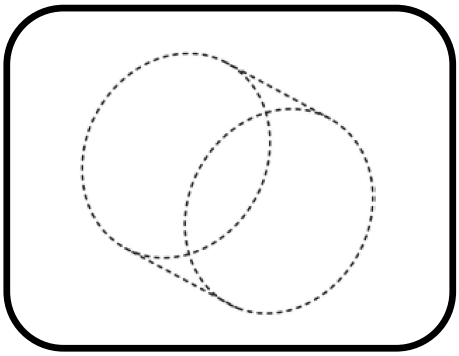

Write: cylinder

V: ____ E: ____ F: ____

Trace:

Draw:

A _____ looks like _____

_____.

© Proud to be PRIMARY 2016

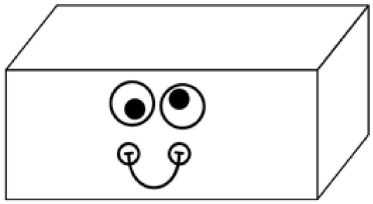

Write: _____

rectangular prism

V: ____ E: ____ F: ____

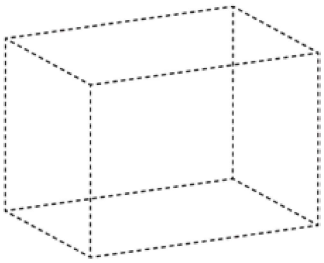

Trace:

Draw:

A _____ looks like _____

_____.

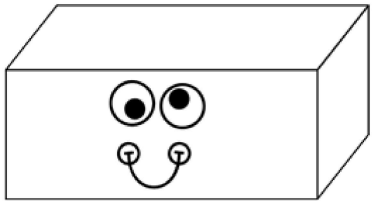

Write: _____

rectangular prism

V: ____ E: ____ F: ____

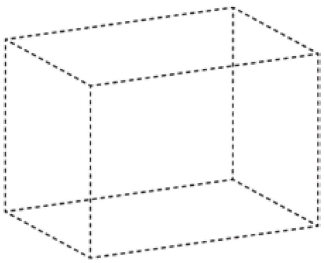

Trace:

Draw:

A _____ looks like _____

_____.

© Proud to be PRIMARY 2016

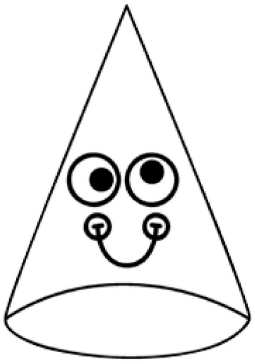

Write: cone

V: ____ E: ____ F: ____

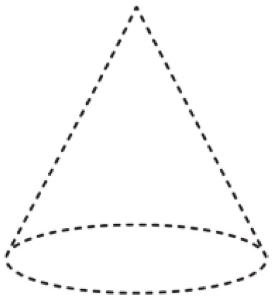

Trace:

Draw:

A _____ looks like _____

_____.

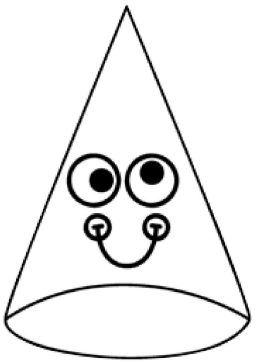

Write: cone

V: ____ E: ____ F: ____

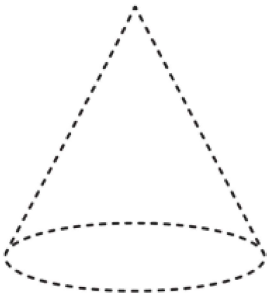

Trace:

Draw:

A _____ looks like _____

_____.

© Doodle Ink PRIMARY 2016

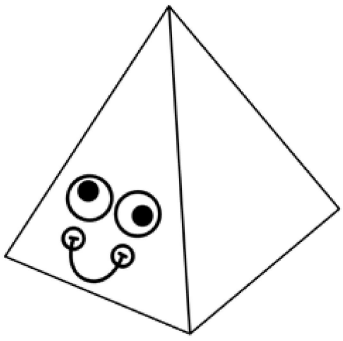

Write: pyramid

V: ____ E: ____ F: ____

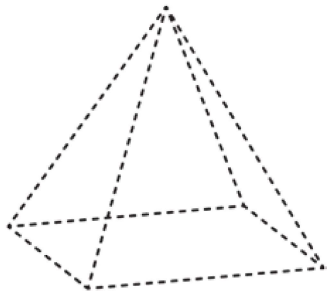

Trace:

Draw:

A _____ looks like _____

_____.

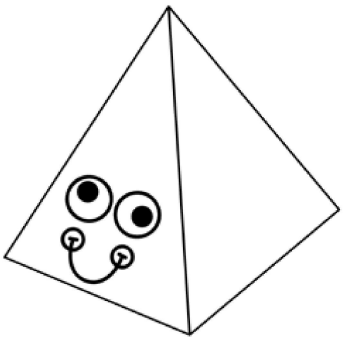

Write: pyramid

V: ____ E: ____ F: ____

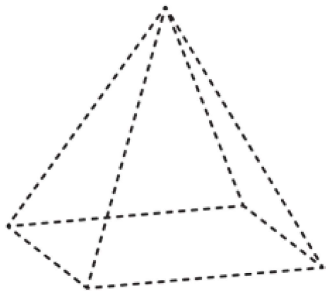

Trace:

Draw:

A _____ looks like _____

_____.

© Doodle Ink PRIMARY 2016