1

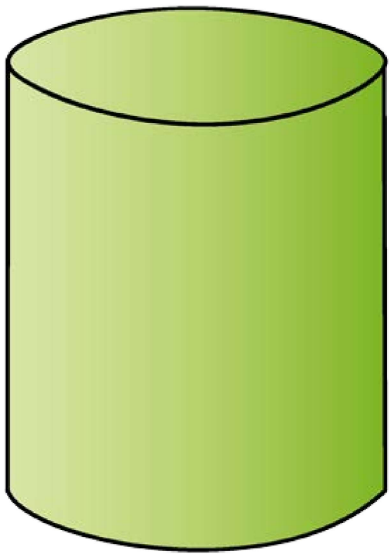

What is the name of this 3D shape?

2

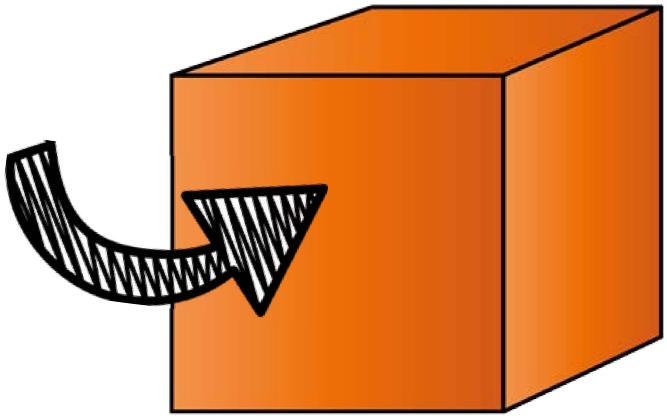

What is this part of a cube called?

© Proud to be PRIMARY 2016

What shape am I?

3

- ❑ I have 1 circle face
- ❑ I can roll
- ❑ I have 1 vertex

4

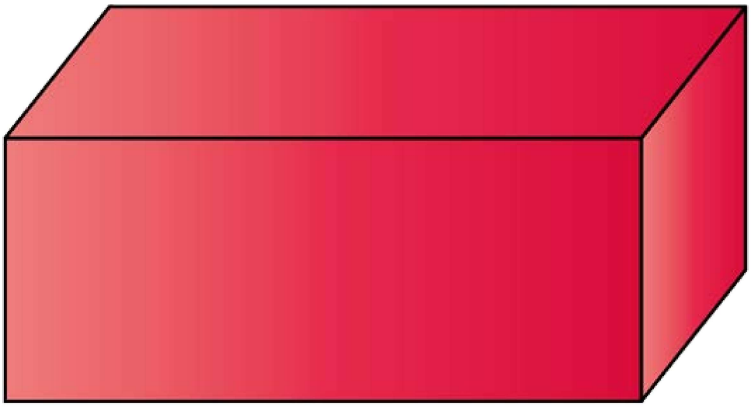

How many edges do I have?

© Proud to be PRIMARY 2016

5

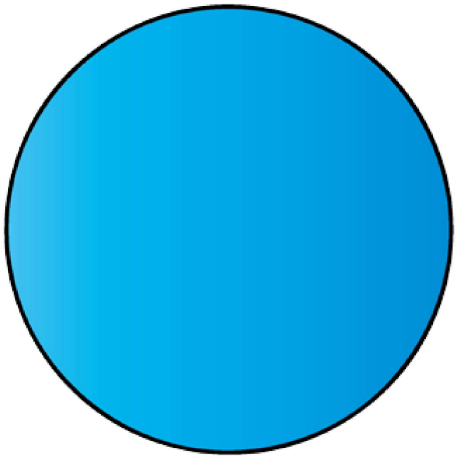

What is the name of this 3D shape?

6

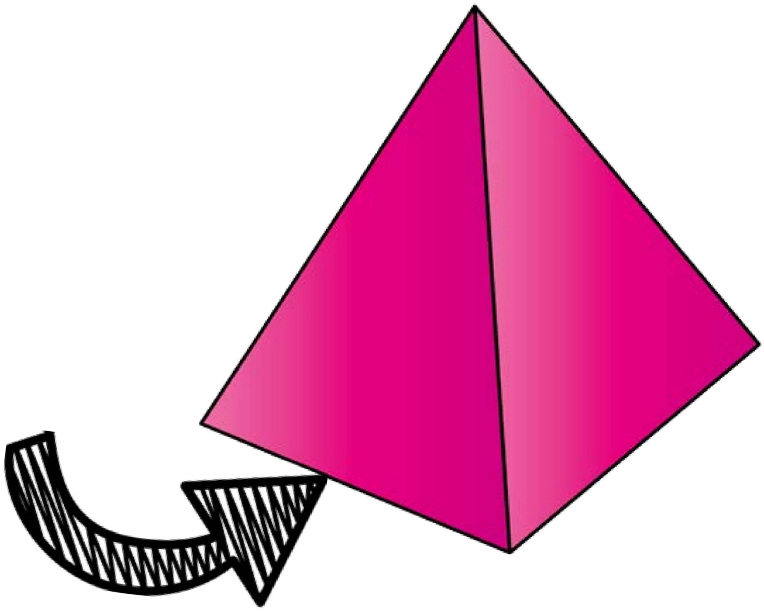

What is this part of a pyramid called?

© Proud to be PRIMARY 2016

7

What shape am I?

- ❑ I have 2 circle faces
- ❑ I can roll
- ❑ I have 1 curved surface

8

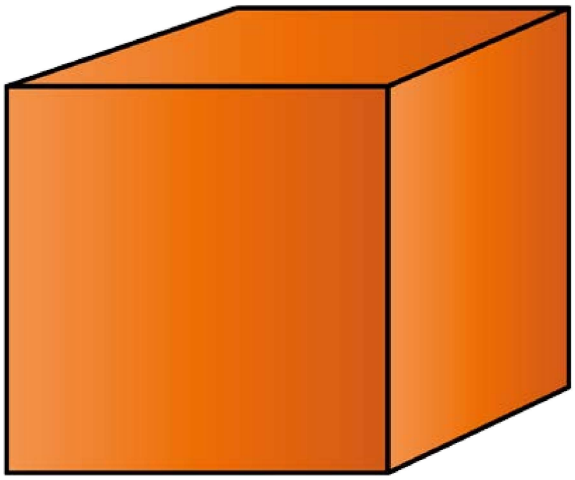

How many vertices do I have?

© Proud to be PRIMARY 2016

9

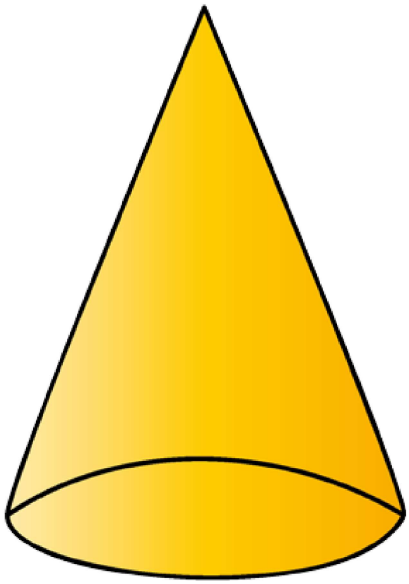

What is the name of this 3D shape?

10

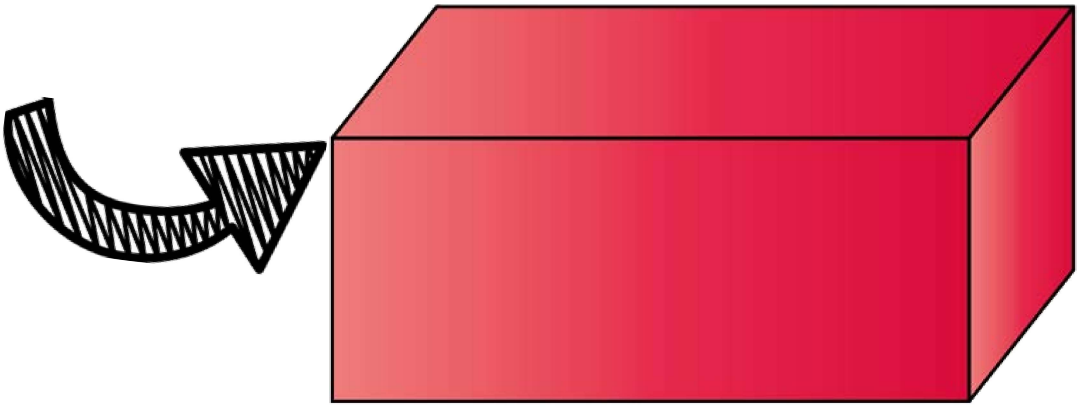

What is this part of a rectangular prism called?

© Proud to be PRIMARY 2016

11

What shape am I?

- ❑ I have no edges or faces
- ❑ I can roll
- ❑ I am round

12

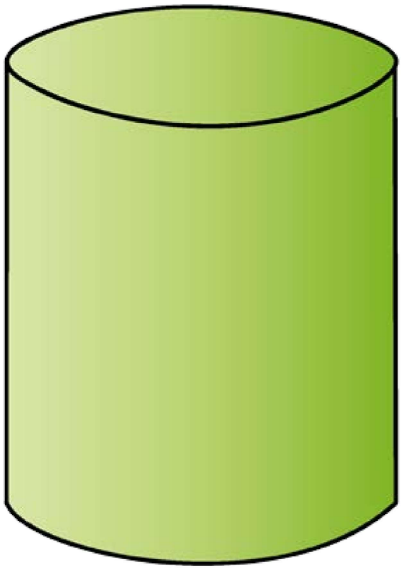

How many faces do I have?

© Proud to be PRIMARY 2016

Name: _____

Mindful MATH

Geometry & Fractions - Lesson 4

SHAPE SCOOT RECORDING SHEET: Answer the questions on each 3D Shape Scoot card and record answers below.

1	2	3
4	5	6
7	8	9
10	11	12

© Proud to be PRIMARY 2016