MATH JOURNAL
LESSON 2

# TIME TO THE MINUTE

**WATCH ME FIRST!**

## Analog clocks have two hands.

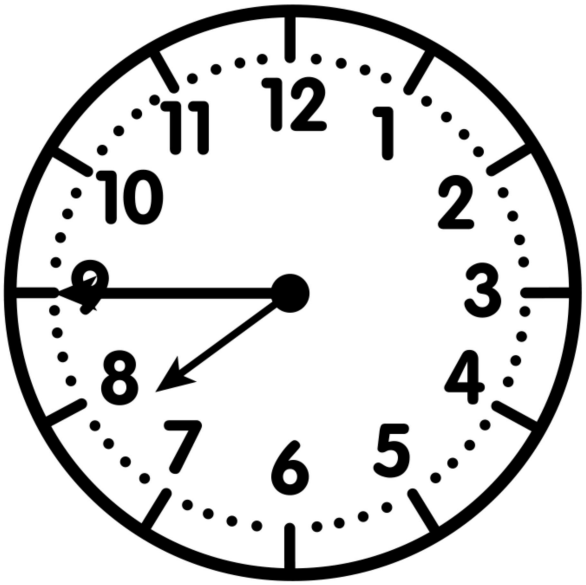

The short hand is the **hour hand**.
(24 hours = 1 day)

The long hand is the **minute hand**.
(60 mins. = 1 hour)

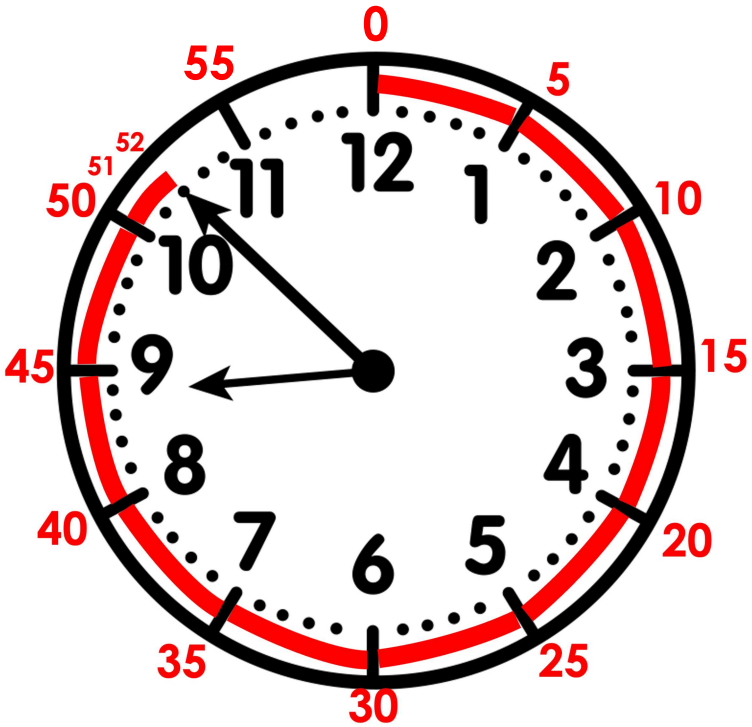

**Pat has a dentist appointment in the morning.**
**Using the clock, what time is her appointment?**

Pat's appointment is in the morning at 8:52 a.m.

**1** Determine the hour.

**2** Determine the minute(s).

**3** Tell the time.

MATH JOURNAL
LESSON 2

# TIME TO THE MINUTE

**LET'S WORK TOGETHER!**

1)

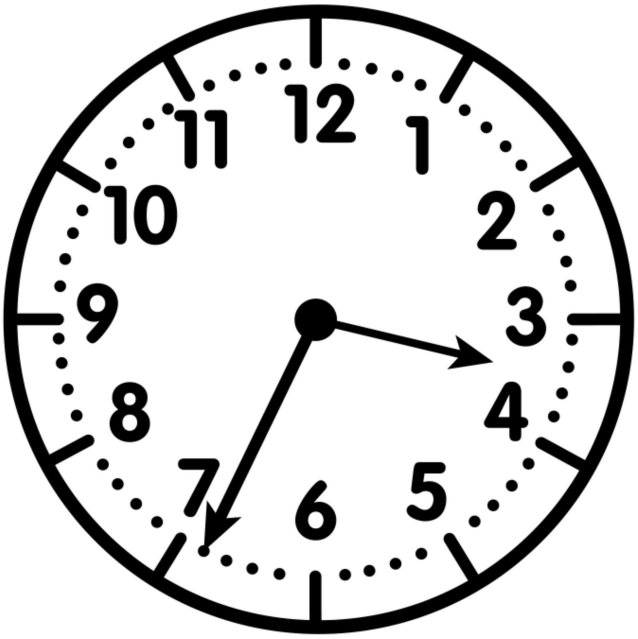

Sunday afternoon Jessie baked cookies. He took them out of the oven at the time on the clock. What time were the cookies done?

| |
|---|
| What is the hour? Explain. |
| How many minutes past the hour is it? |
| What time were the cookies done? |

2)

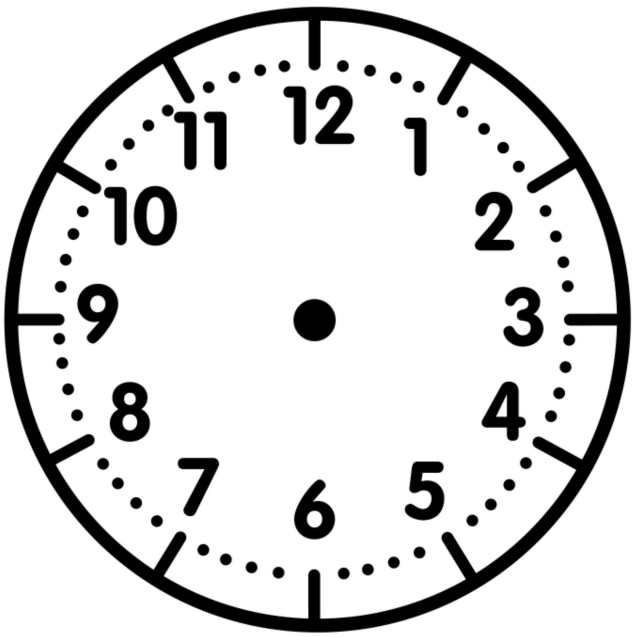

If the hour hand is pointing towards 8 and the minute hand is pointing directly at 9, what time is it. Draw the hour hand and minute hand on the clock.

| What time is it? |
|---|
| _____ |
| _____ |
| _____ |
| _____ |
| _____ |

MATH JOURNAL
LESSON 2

# TIME TO THE MINUTE

**YOUR TURN!**

1)

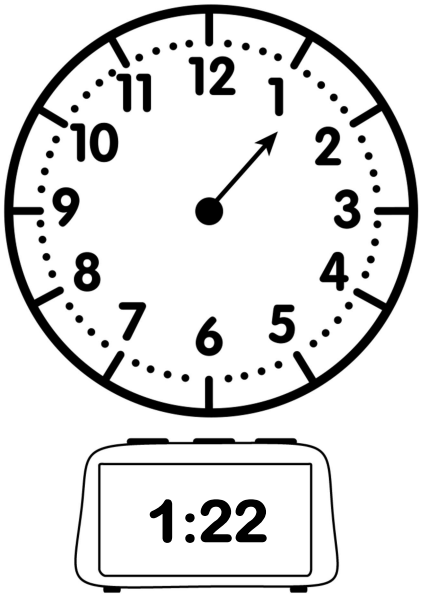

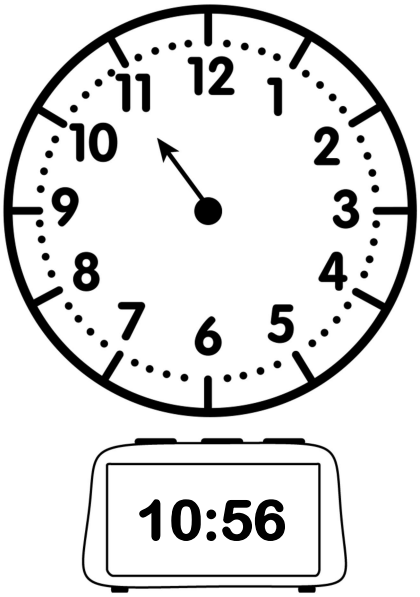

Draw minute hand on the clocks to show the correct times.

2)

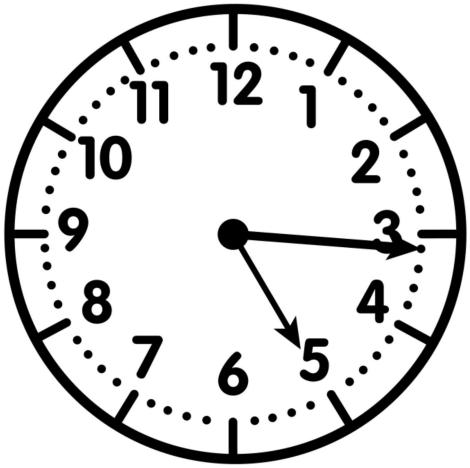

After school, Cameron started his homework at the time on the clock. What time did he start?

3)

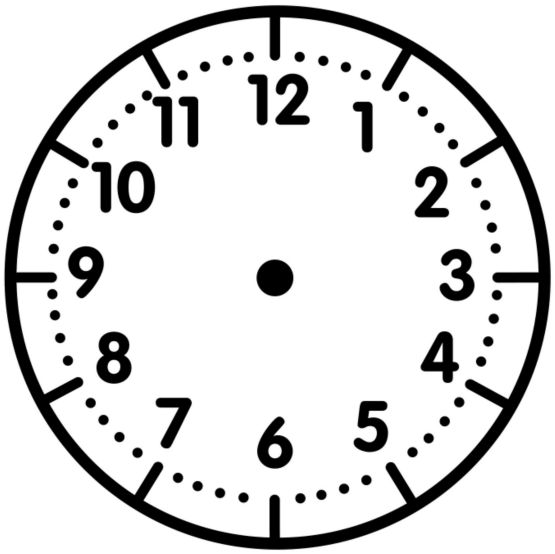

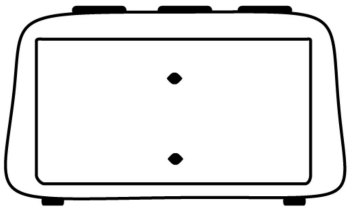

The hour hand is between 1 and 2. The minute hand is pointing at 6. Draw the hands and write the time in the digital clock.

# TIME TO THE MINUTE

**YOUR TURN!**

4)

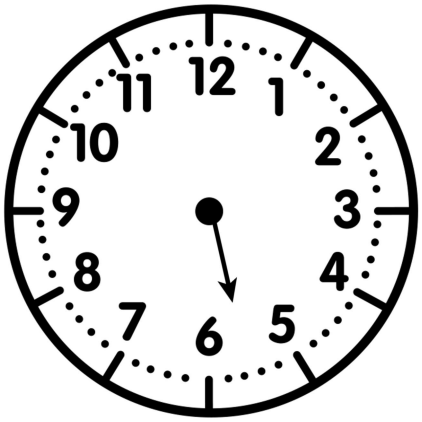

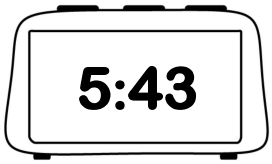

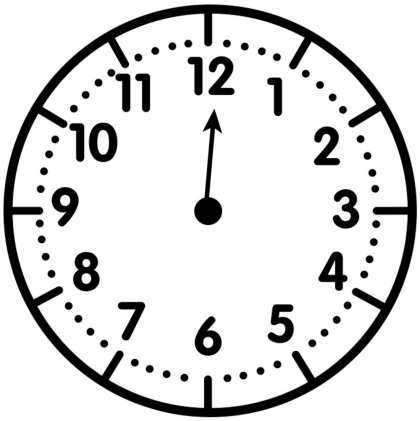

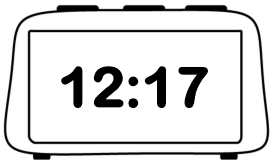

Draw minute hand on the clocks to show the correct times.

5)

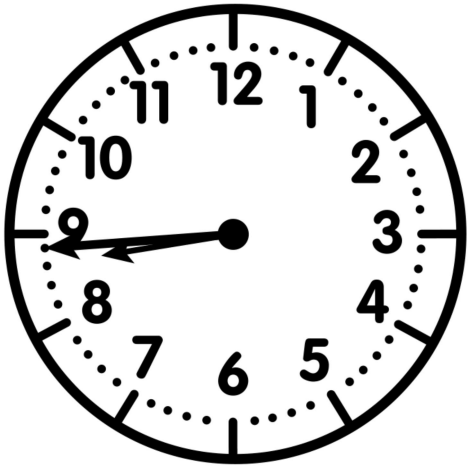

Saturday morning, Kim went to the park at the time shown on the clock. What time did she go?

6)

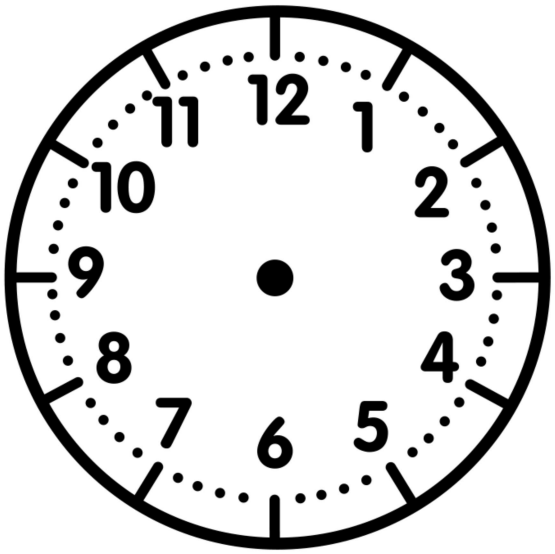

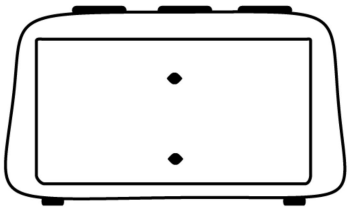

The hour hand is pointing towards 8. The minute hand is pointing to 10. Draw the clock hands. Write the time in the digital clock.

EXTRA PRACTICE
LESSON 2

# TRUE OR FALSE?

Name: _____ Date: _____

**Directions:** Determine whether each statement is true or false. Cut out and glue the correct answer. If false, write the correct time.

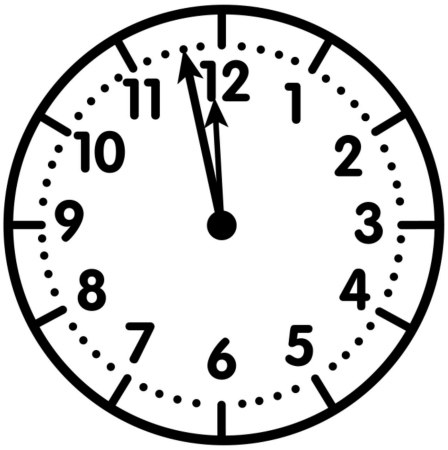

A) The time is 10:58.

Glue Here

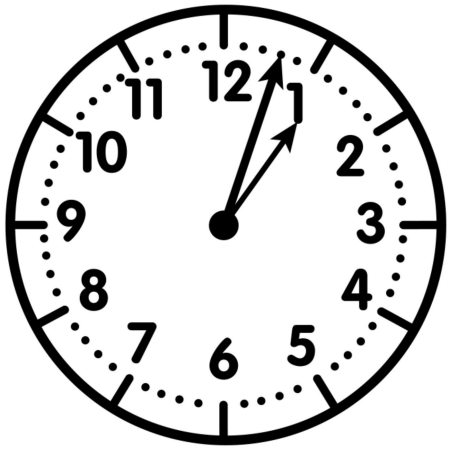

B) The time is 1:03.

Glue Here

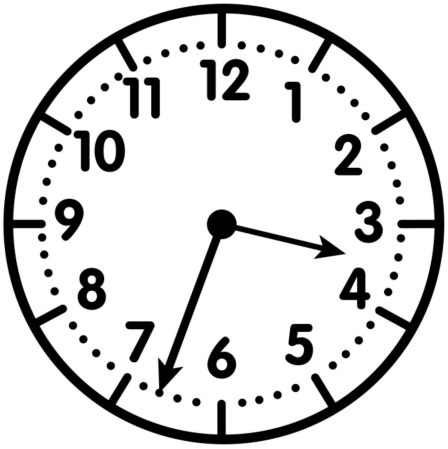

C) The time is 4:32.

Glue Here

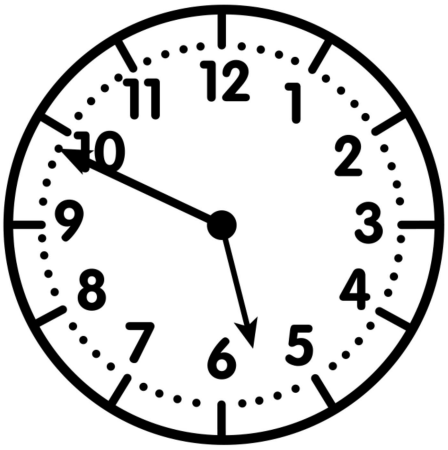

D) The time is 5:49.

Glue Here

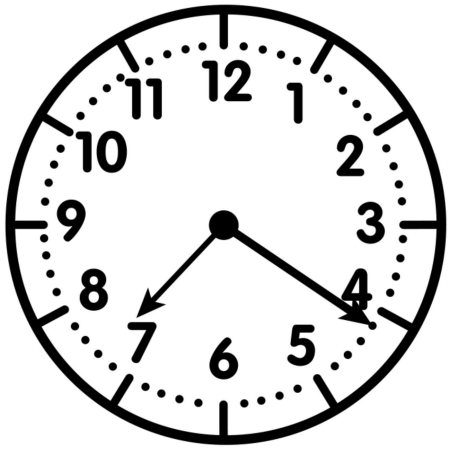

E) The time is 7:21.

Glue Here

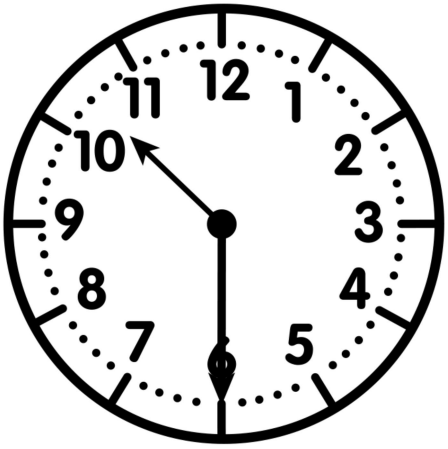

F) The time is 6:50.

Glue Here

| | | |
|---|---|---|
| True | False | True |
| False | True | False |